**Cuenta cuantos grupos de 100 hay. Y luego cuantos hay en total escribe la respuesta en el cuadro -Cada cubo representa 100**

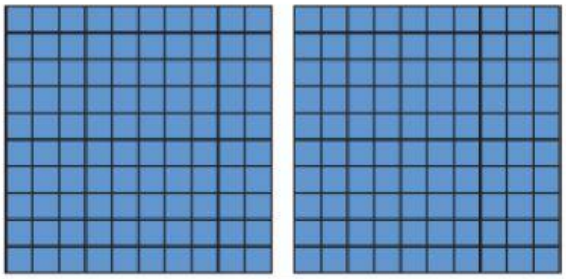

Hundreds

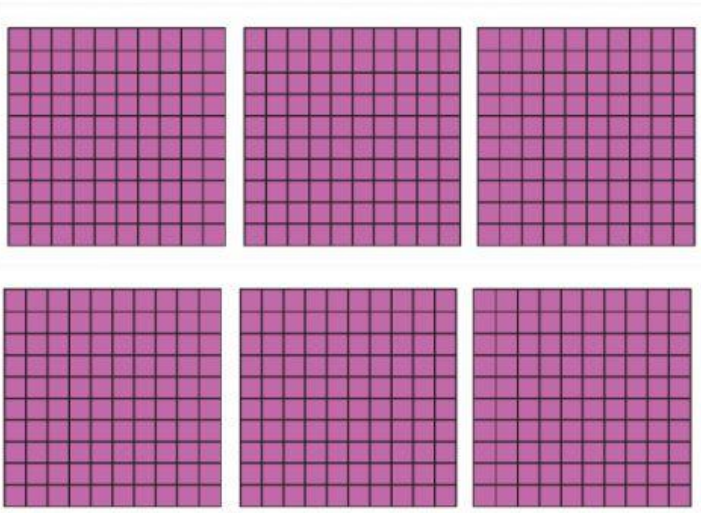

Hundreds

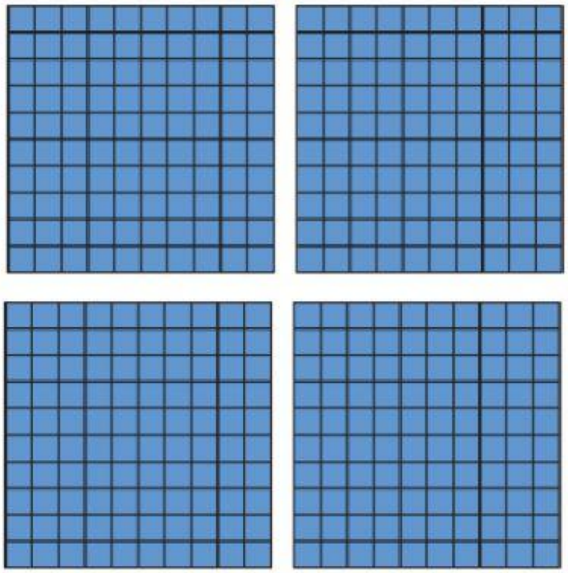

Hundreds

LIVEWORKSHEETS

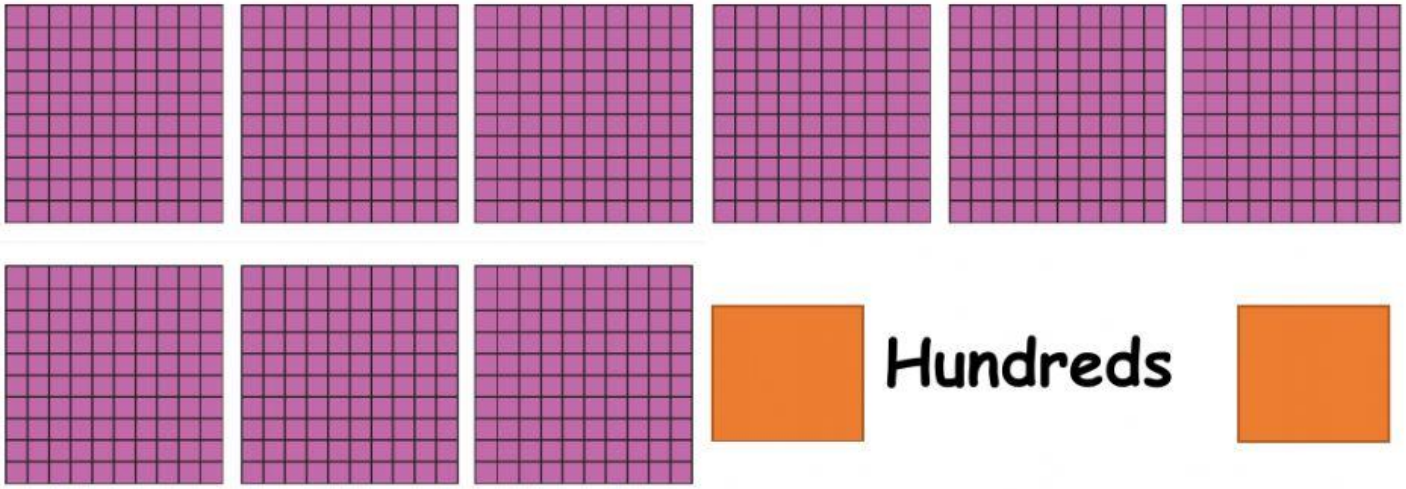


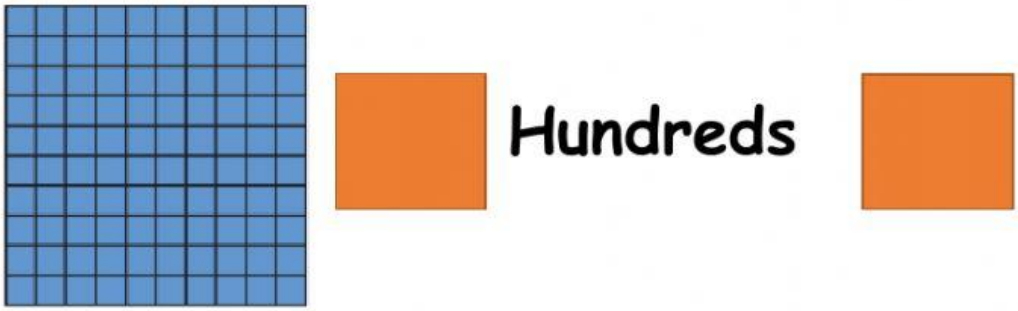


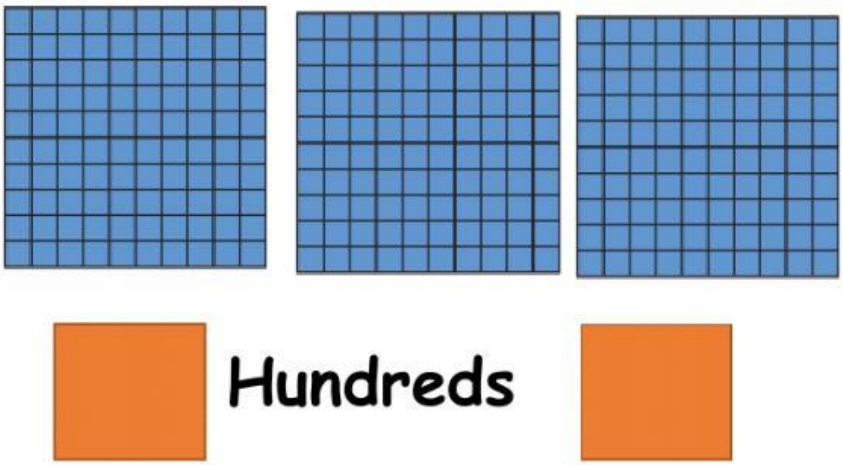


LIVEWORKSHEETS

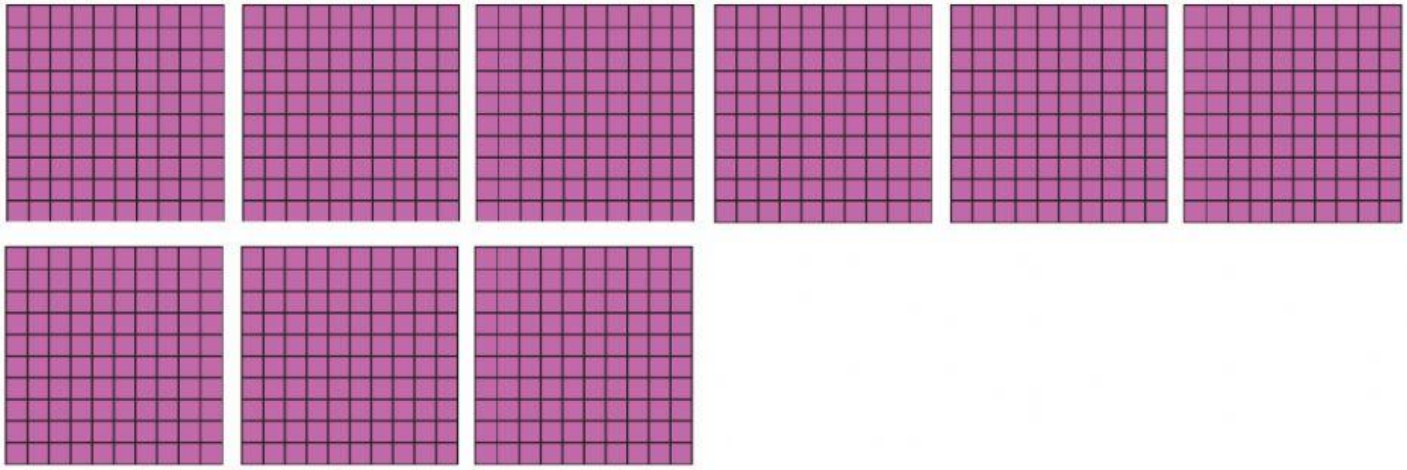

Hundreds

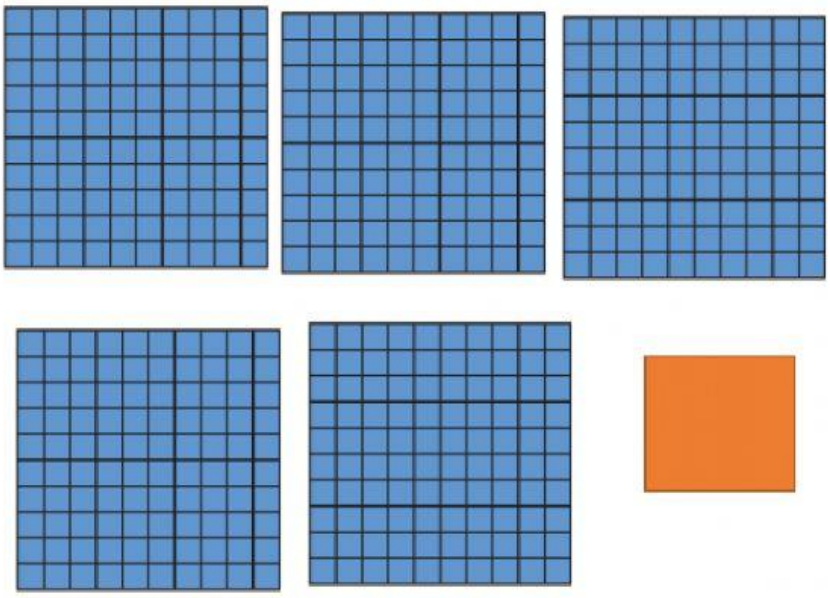

Hundreds

LIVEWORKSHEETS