Chapter 32

The Fight Club

The caterpillars are fighting, find out which one will win. The caterpillar where the sum of the numbers is higher will win. Use >, < and = sign to show the result.

1

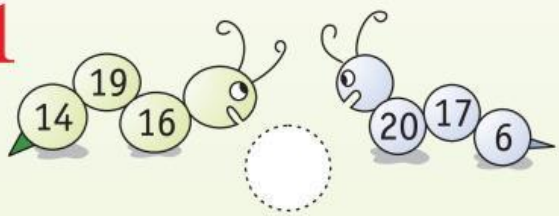

2

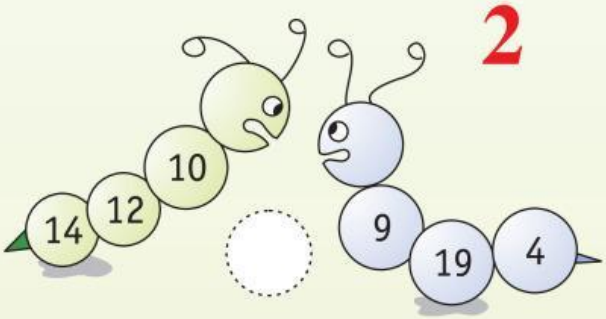

3

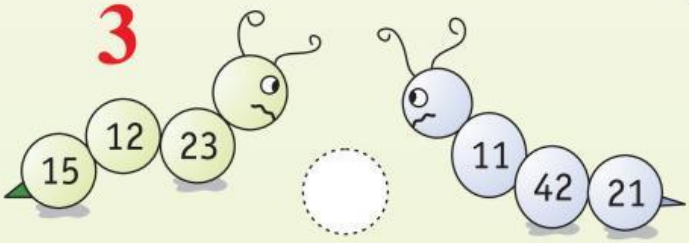

4

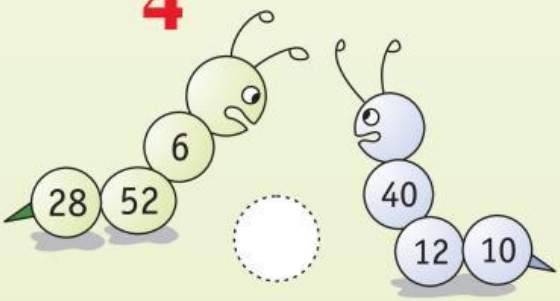

5

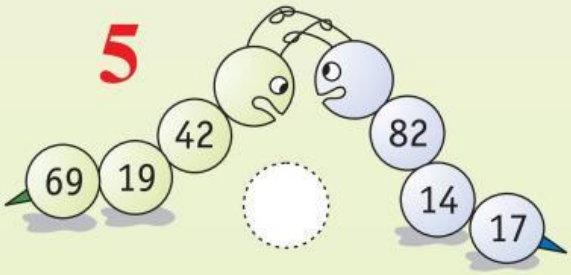

6

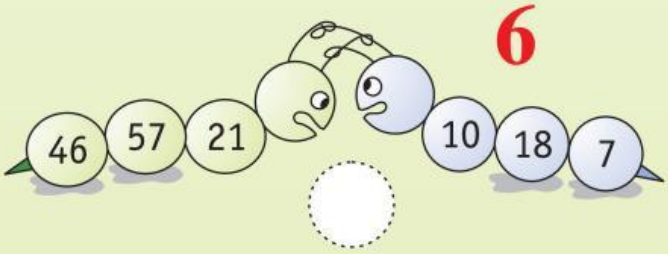

LIVEWORKSHEETS