VIDEO

MATERI

LIVEWORKSHEETS

1. Gambarkan jangka sorong
2.

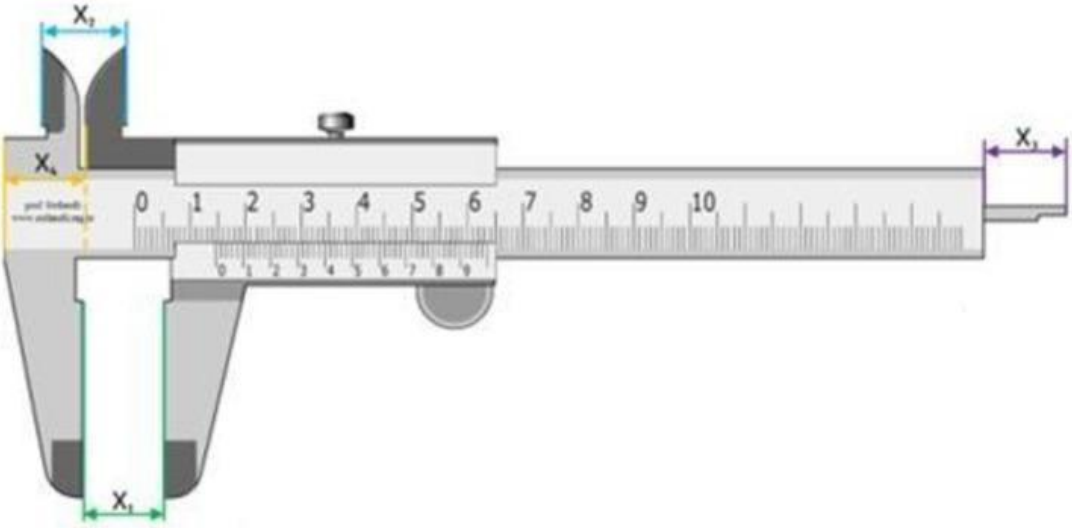

Fungsi jangka sorong

3.

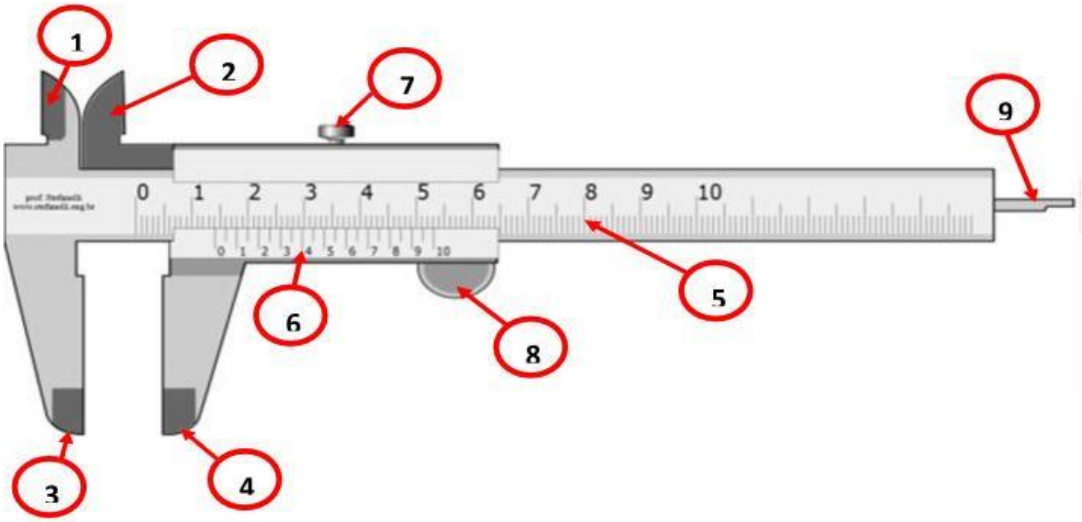

Sebutkan dan jelaskan fungsi dari janka sorong tersebut

LIVEWORKSHEETS

4. Tuliskan hasil pengukuran dari gambar dibawah ini

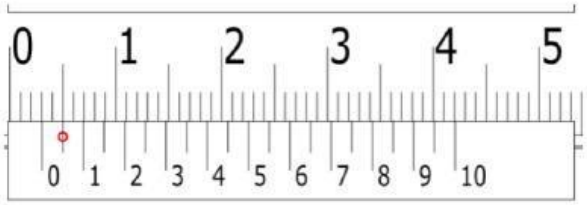	TK = ... SU = ... SN = ... HASIL = ...
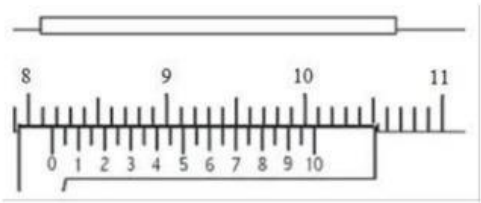	TK = ... SU = ... SN = ... HASIL = ...
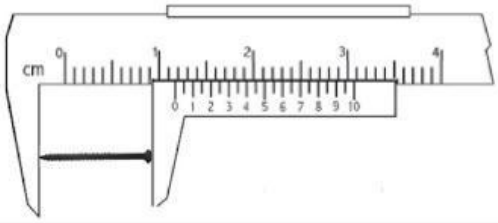	TK = ... SU = ... SN = ... HASIL = ...
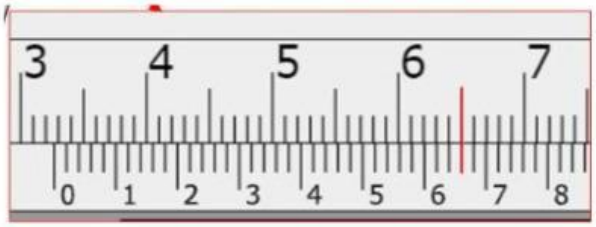	TK = ... SU = ... SN = ... HASIL = ...
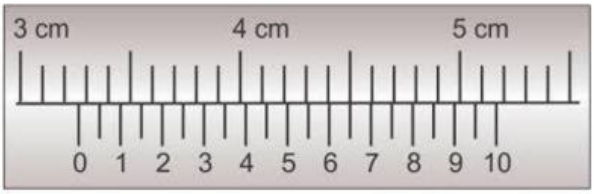	TK = ... SU = ... SN = ... HASIL = ...
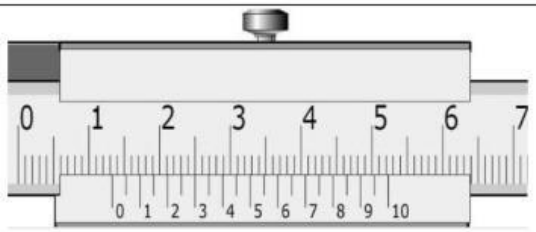	TK = ... SU = ... SN = ... HASIL = ...

LIVEWORKSHEETS