Name: _____

FUNCTIONAL LIFE SKILLS curriculum

COUNT THE PENNIES

Directions: count the pennies and record the correct amount in the box.

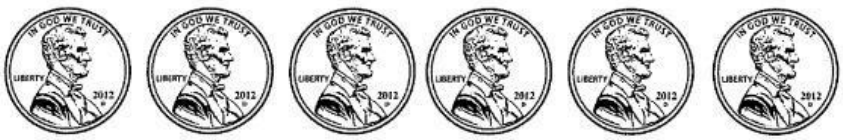	
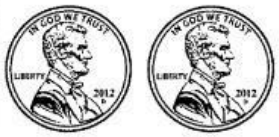	
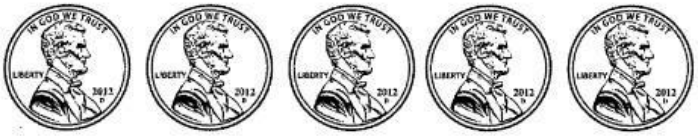	
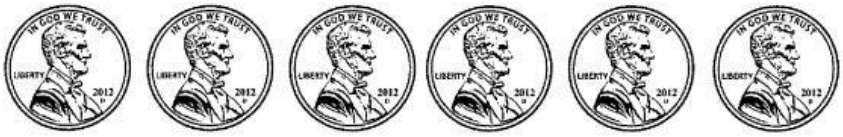	
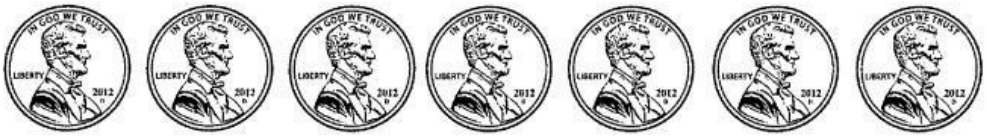	
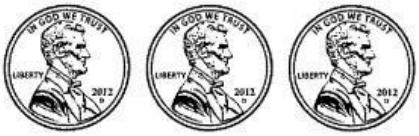	
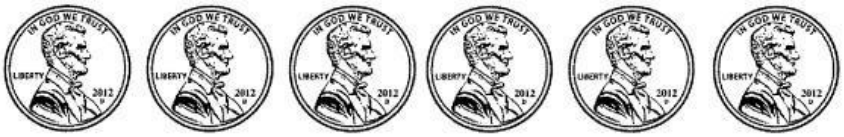	
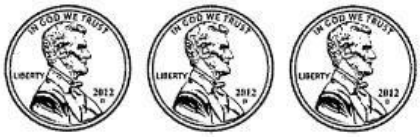	

Lilliana's SuperHero © 2019

LIVEWORKSHEETS

Name: _____

FUNCTIONAL LIFE SKILLS curriculum

COUNT THE NICKELS

Directions: count the nickels and record the correct amount in the box.

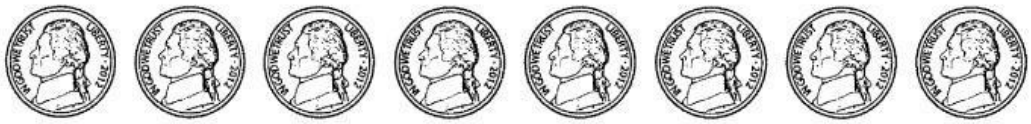	
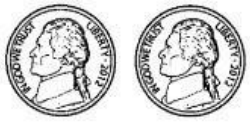	
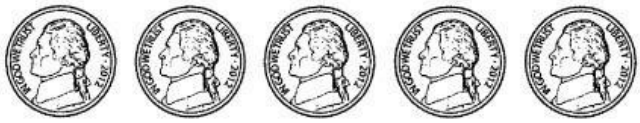	
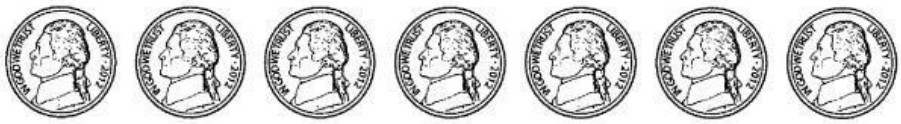	
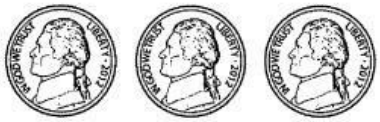	
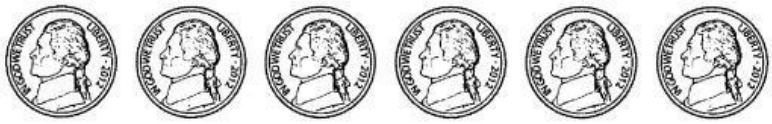	
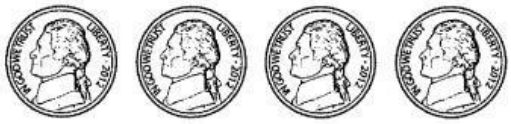	
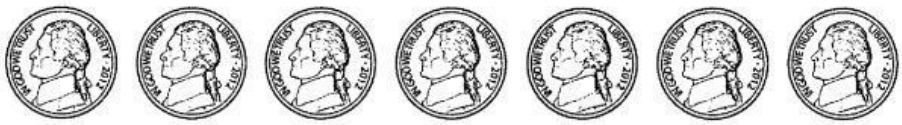	

Shirley/SuperHero © 2019

LIVEWORKSHEETS

Name: _____

FUNCTIONAL LIFE SKILLS curriculum

COUNT THE DIMES

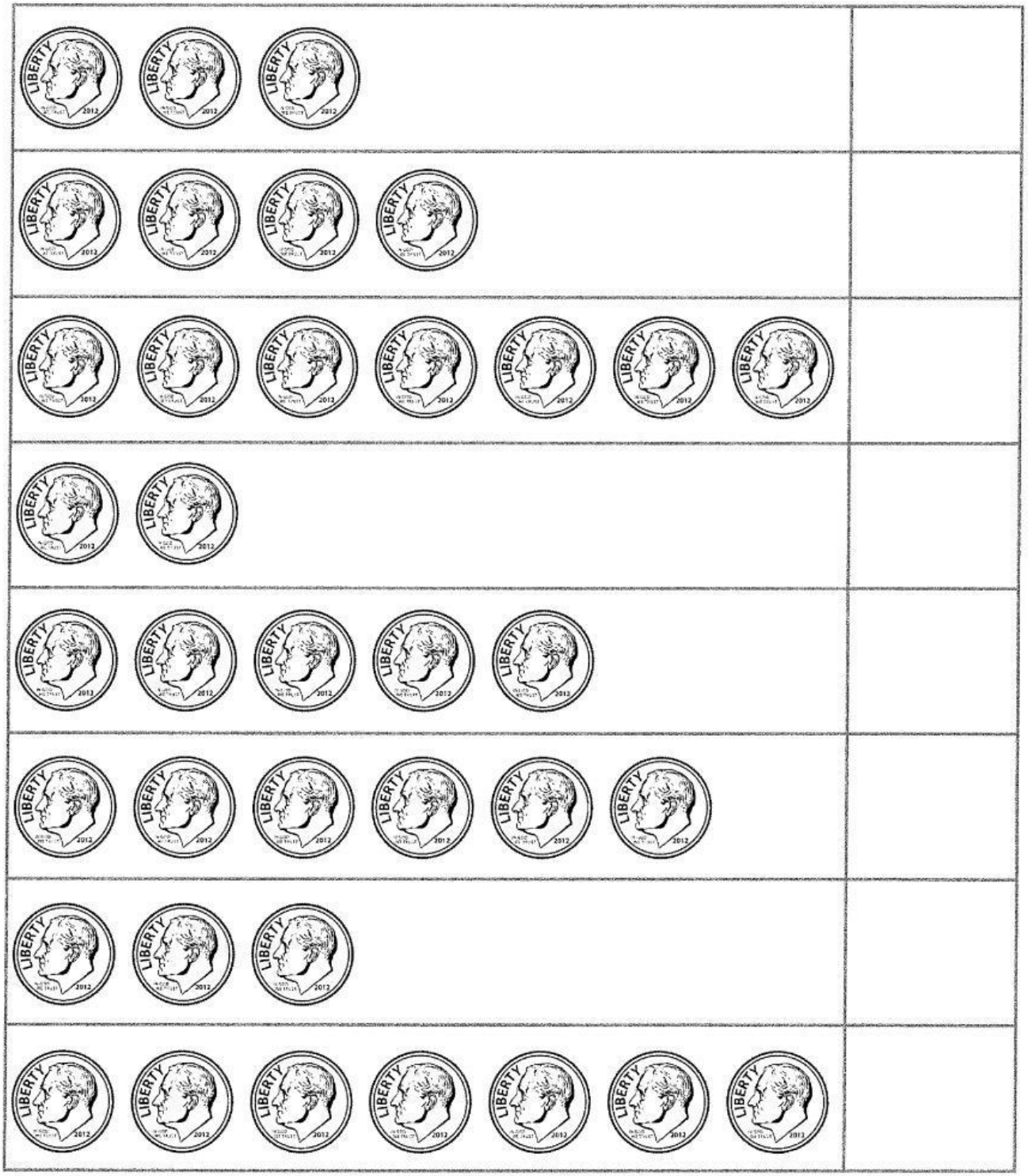

Directions: count the dimes and record the correct amount in the box.

LIVEWORKSHEETS

Name: _____

FUNCTIONAL LIFE SKILLS curriculum

COUNT THE QUARTERS

Directions: count the quarters and record the correct amount in the box.

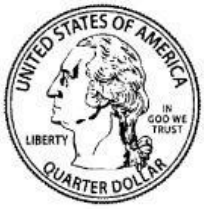	
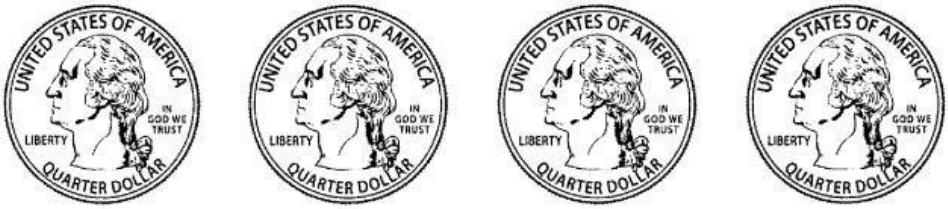	
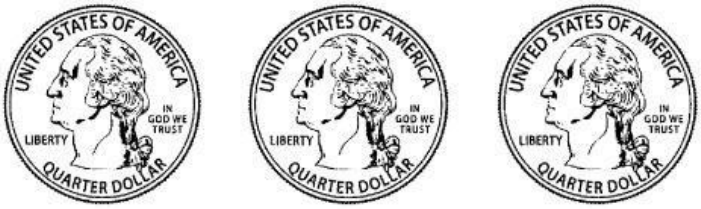	
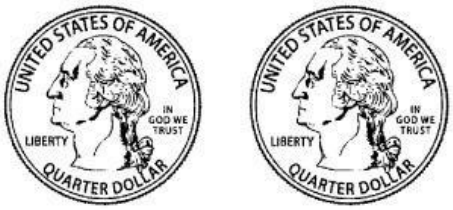	
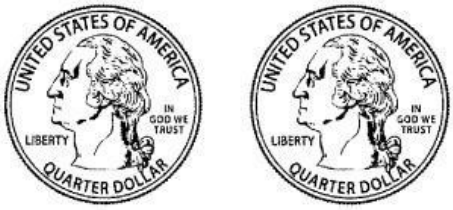	
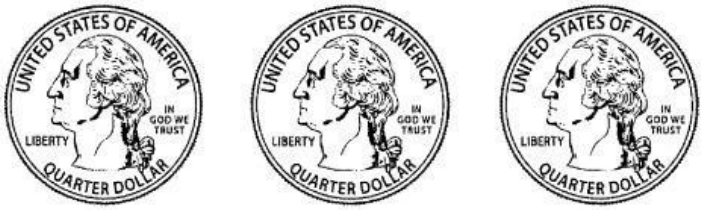	

LIVEWORKSHEETS

Name: _____

FUNCTIONAL LIFE SKILLS curriculum

COUNT THE MIXED COINS

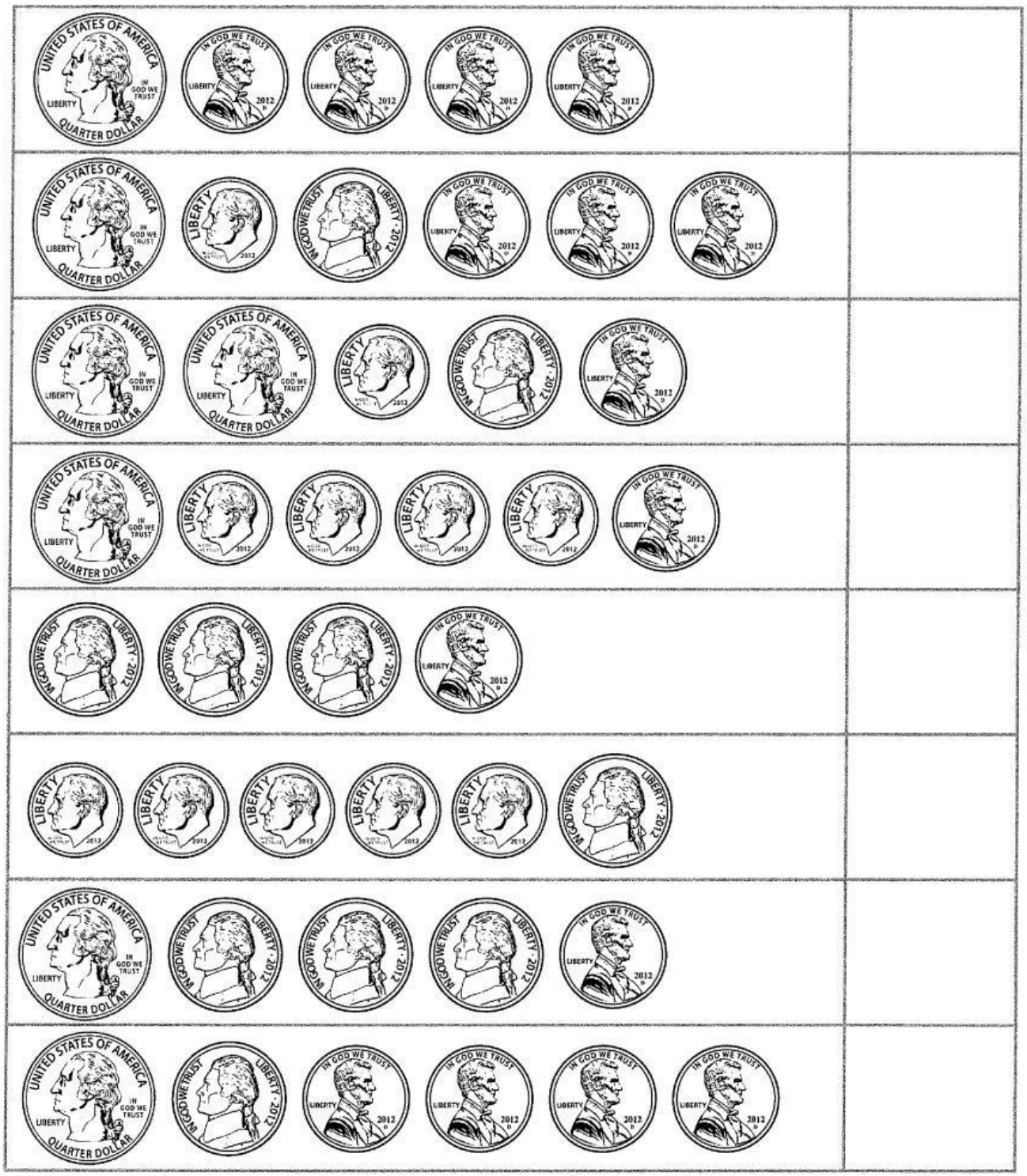

Directions: count the mixed coins and record the correct amount in the box.

LIVEWORKSHEETS

LIVEWORKSHEETS