Name: _____ Date: _____

Science Lab Equiment Worksheet

Look at the pictures and write the name of each piece of equipment.

Erlenmeyer flask	test tube	beaker
goggles	alcohol lamp	mortar and pestle
microscope	triple beam balance	graduated cylinder

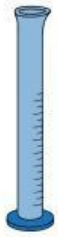	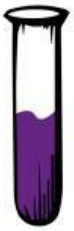	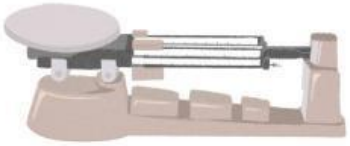
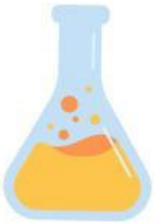	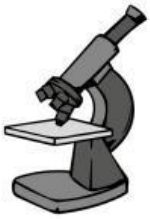	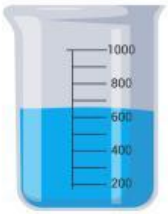
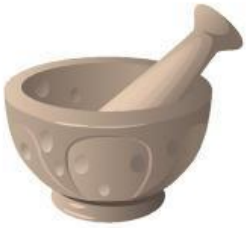	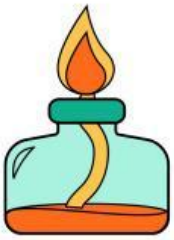	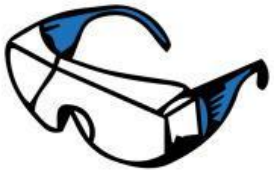

LIVEWORKSHEETS