Roll No. : _____ Name: _____ Section:_____

Worksheet # 4 | **Grade 2** | **Topic: Pattern of Shapes, 3D Shapes, Multiplication Tables**

Q.1 Look at the given pattern and select the shape that comes next.

(i)

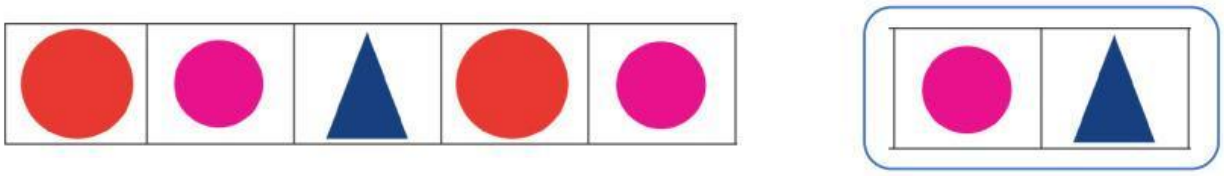

(ii)

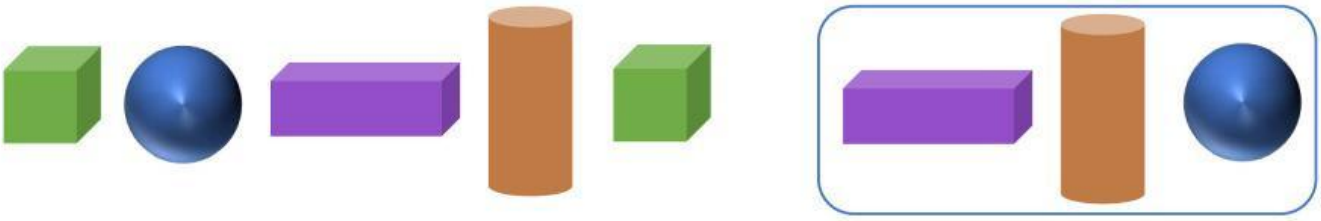

Q.2

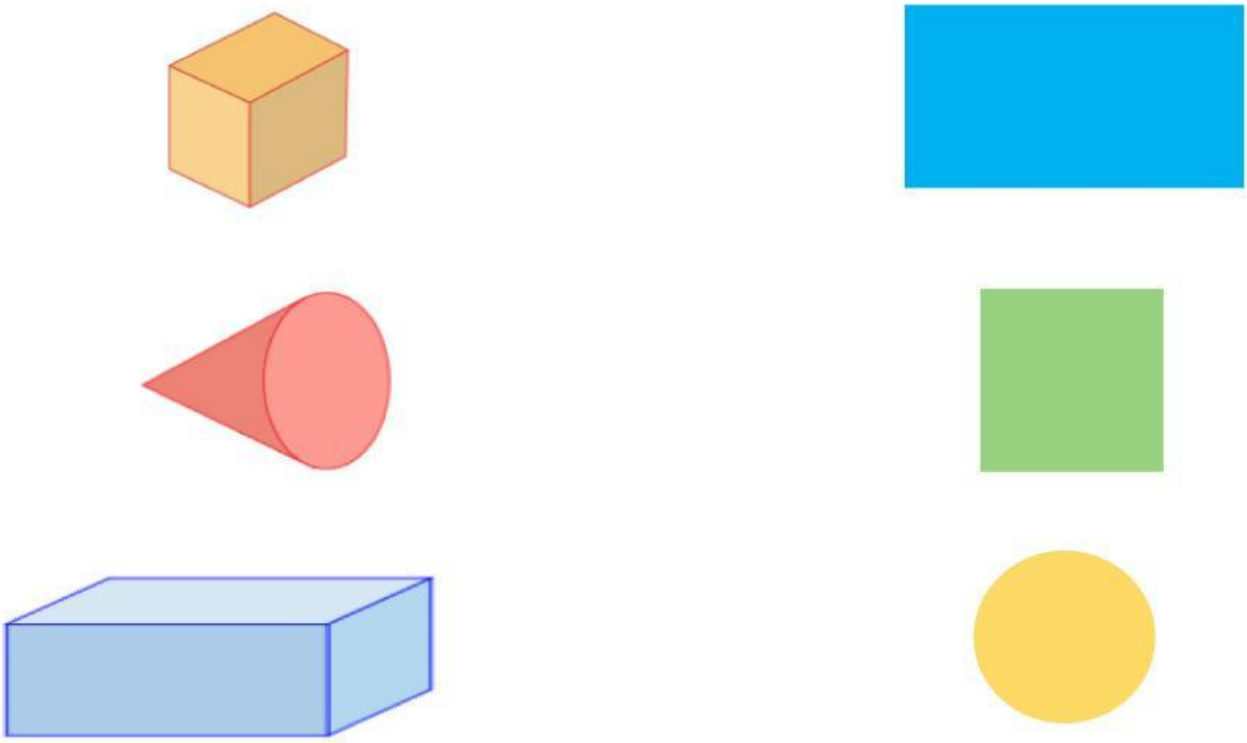

Match the given 3D shape with its correct flat face.

LIVEWORKSHEETS

Roll No. : _____ Name: _____ Section:_____

Q.3

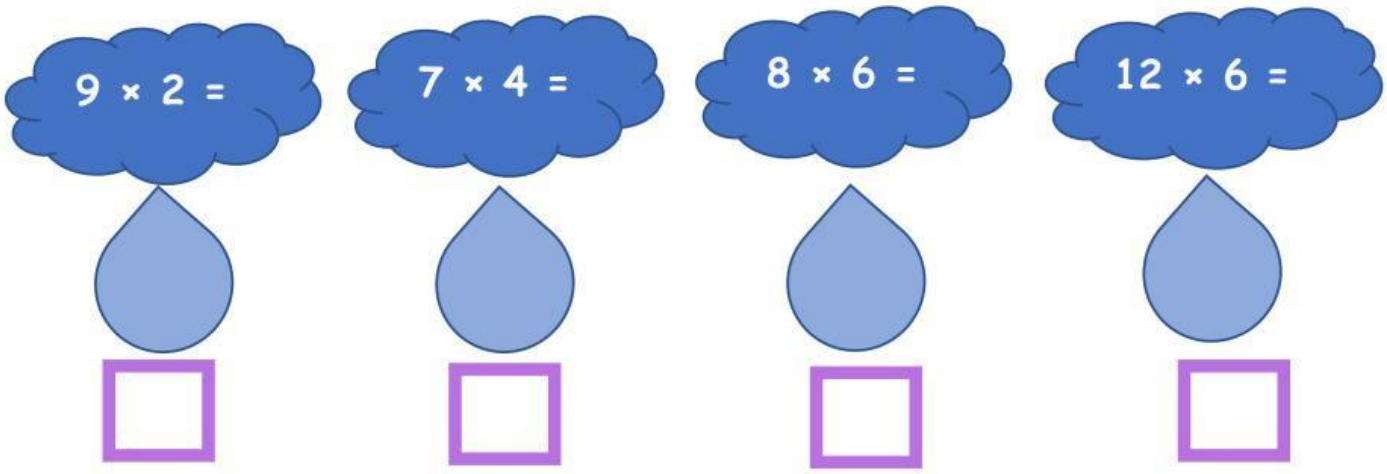

Read the multiplication table in the cloud, write the answer in the raindrop. Also write the letters of the riddle in the respective boxes.

48	50	24	27
T	K	R	Y
28	72	56	18
A	H	W	M

Q.4

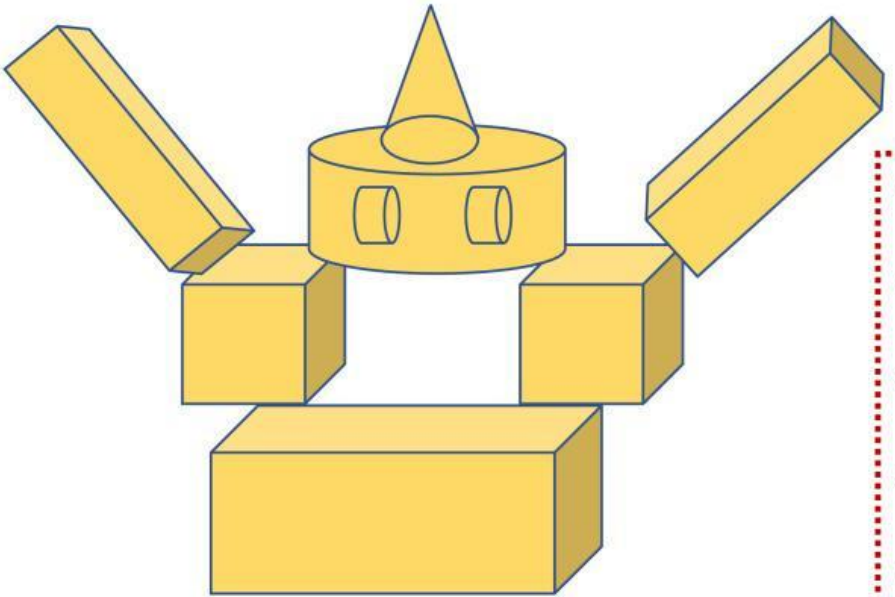

Count and write the number of cubes, cuboids, cones, cylinders and spheres.

CUBES = _____

CUBOIDS = _____

SPHERES = _____

CONES = _____

CYLINDERS = _____

LIVEWORKSHEETS