1. Suma las piñas y escribe el resultado

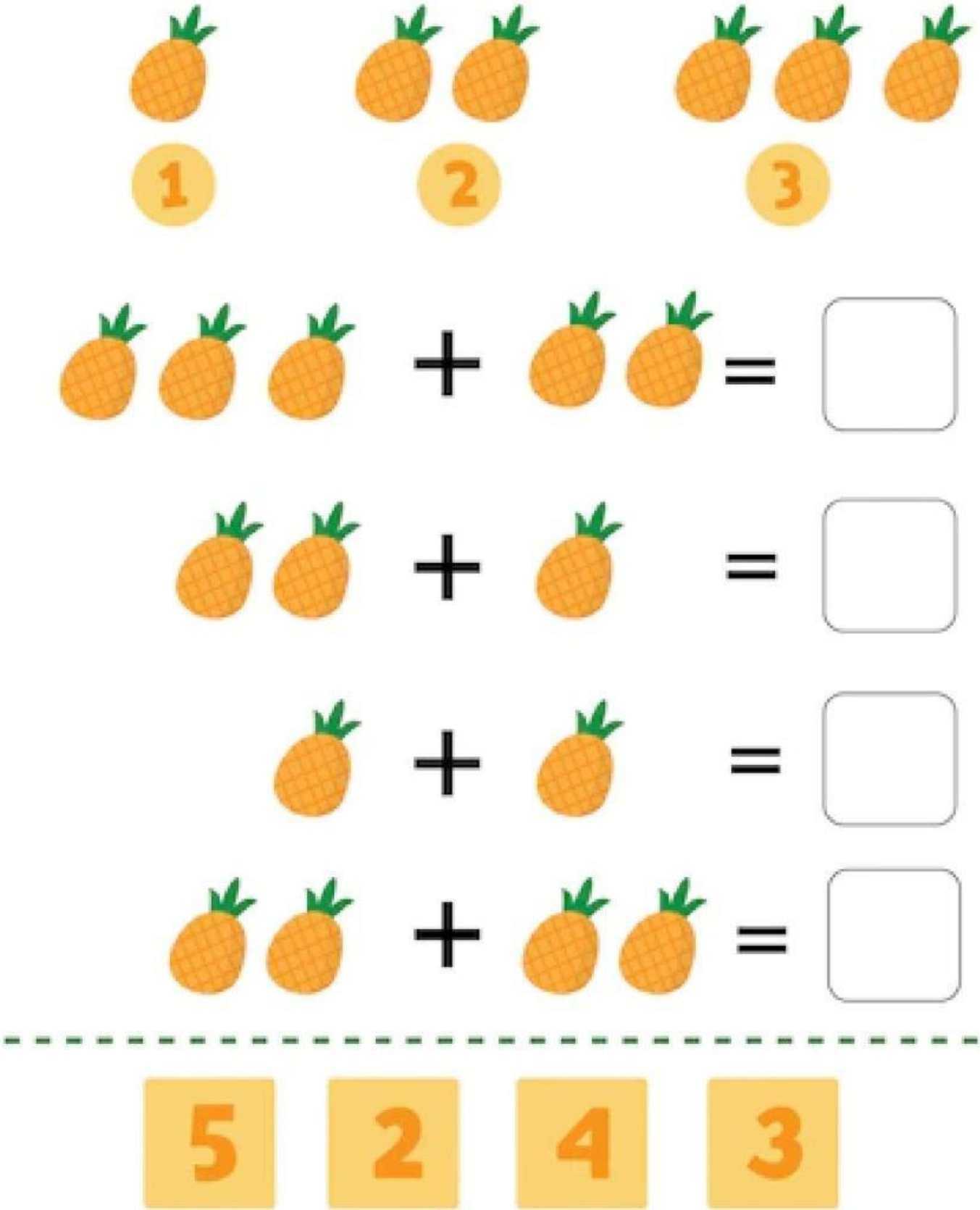

LIVEWORKSHEETS