Spring Counting

Draw a line to connect the number to the exact amount of elements.

1

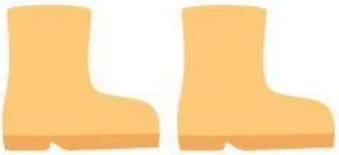

2

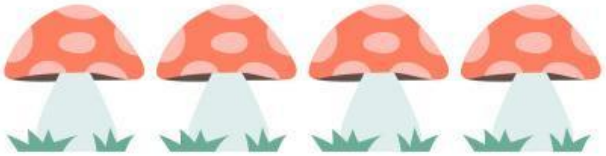

3

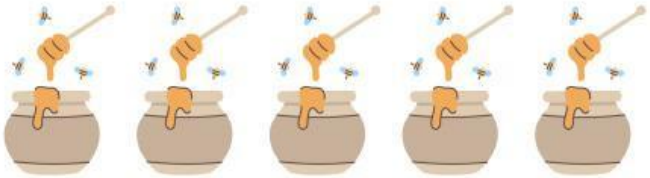

4

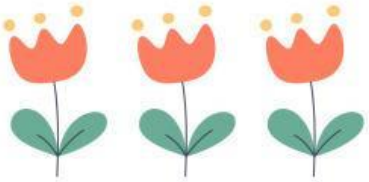

5

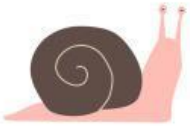

LIVEWORKSHEETS

Spring Counting

Count to 10.

3 + 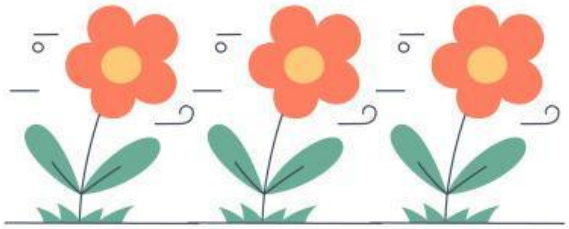

1 + 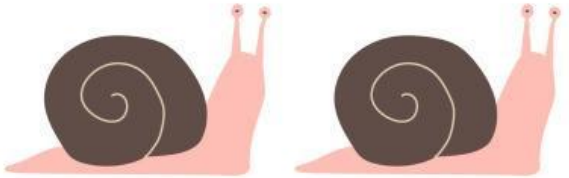

8 + 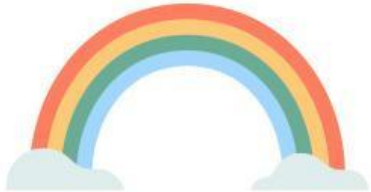

6 + 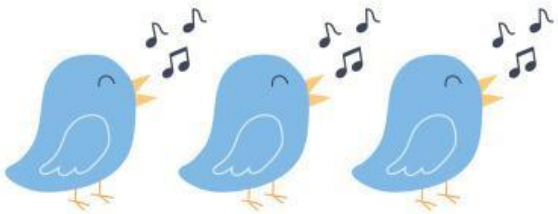

2 + 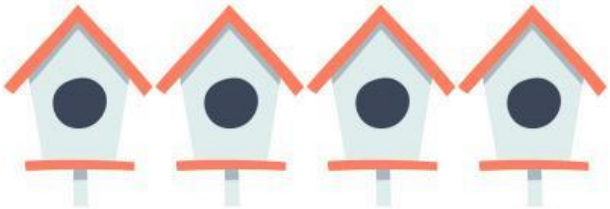

LIVEWORKSHEETS

SPRING FLOWERS

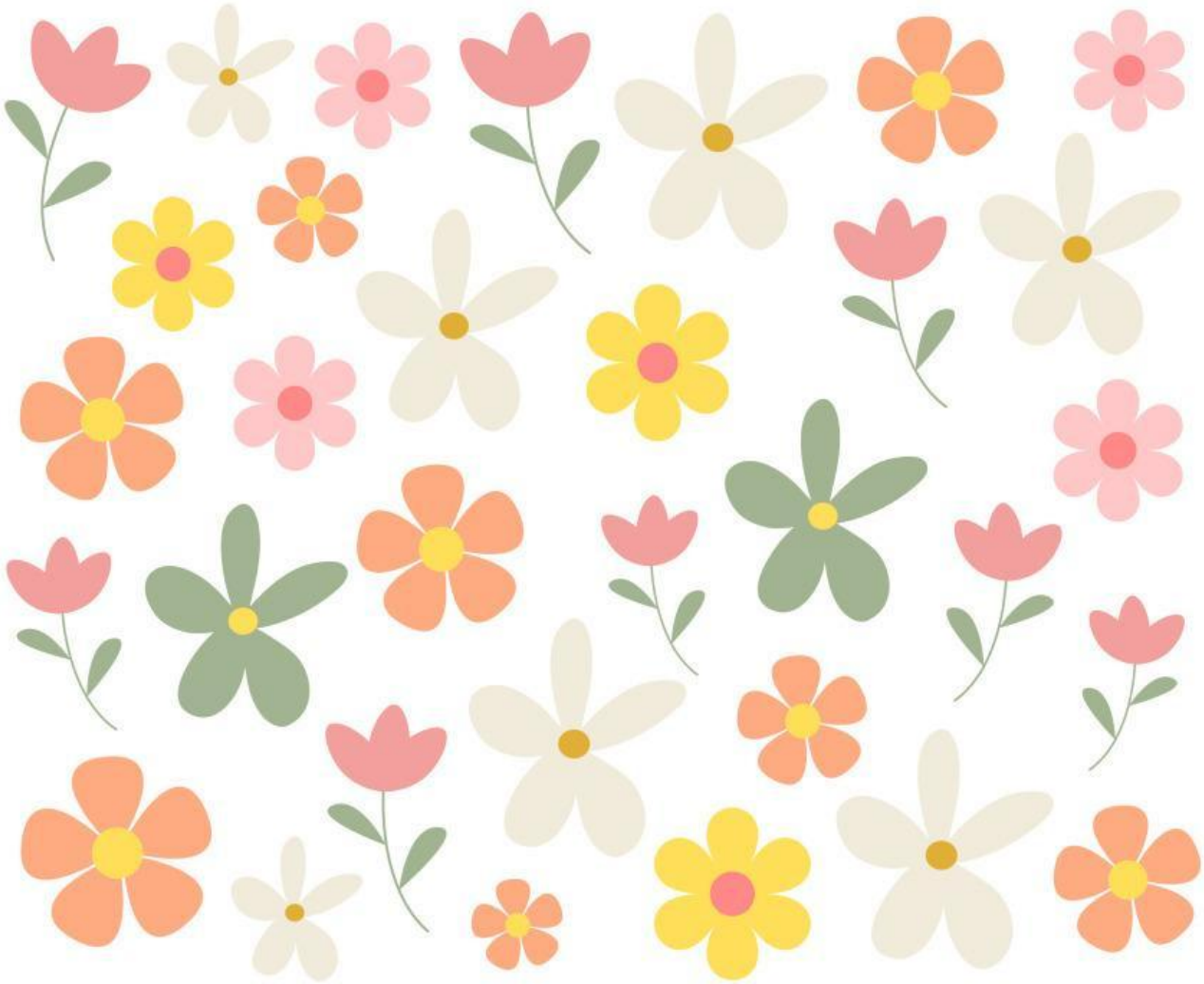

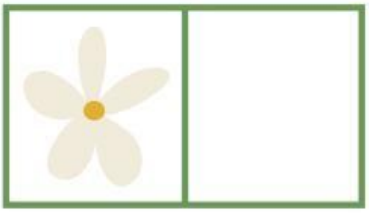

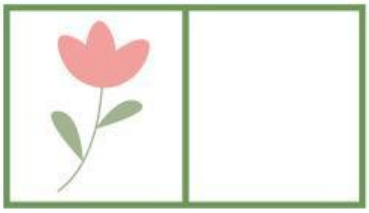

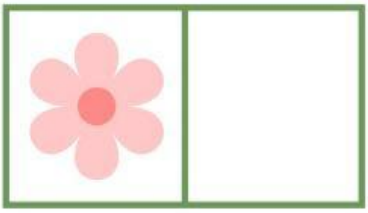

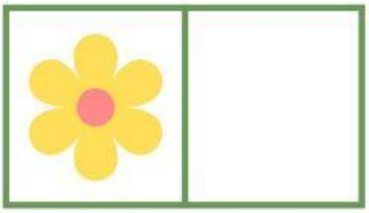

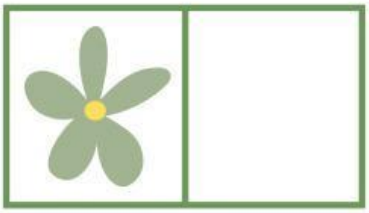

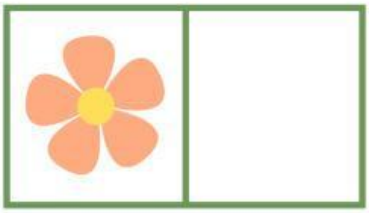

Count the flowers and write the correct numbers.

LIVEWORKSHEETS

Spring Puzzle

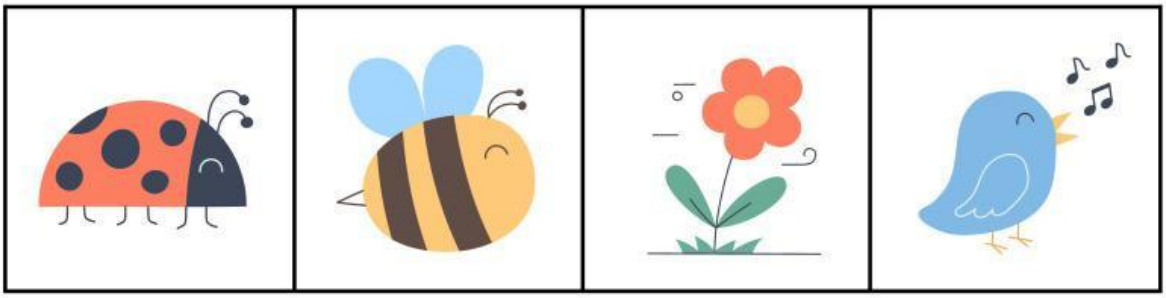

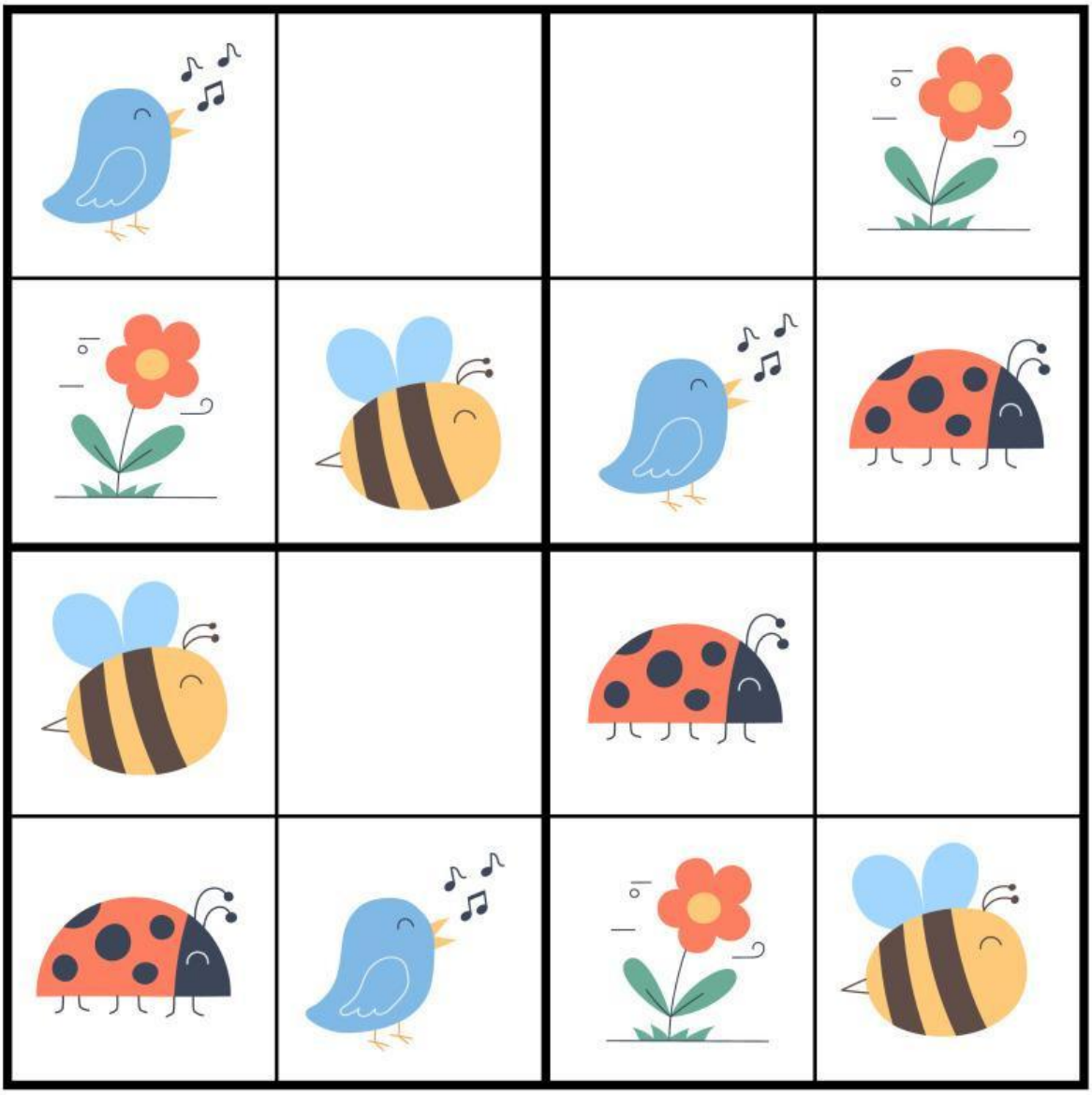

Each element may only appear once in each main square, row, and column.

LIVEWORKSHEETS

Name: date:

One more & one less

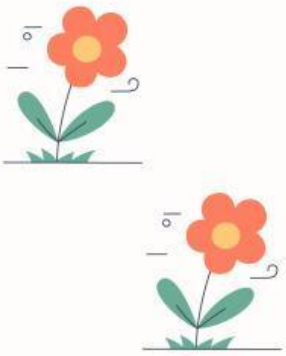

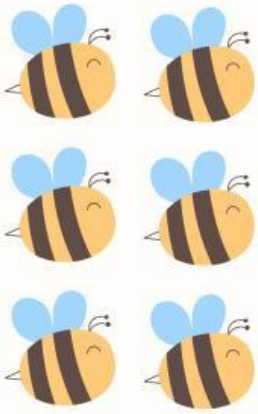

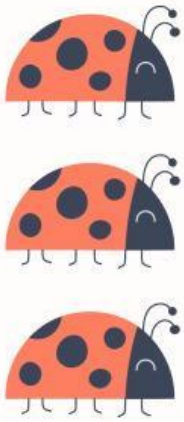

Draw one more and one less.

LIVEWORKSHEETS