I POLIGONI – RIPASSO

CONTA I LATI E GLI ANGOLI DI OGNI POLIGONO

NOME DEL POLIGONO	NUMERO DEI LATI	NUMERO DEGLI ANGOLI
TRIANGOLO	3	3
QUADRATO		
ROMBO		
RETTANGOLO		
PENTAGONO		
ESAGONO		
OTTAGONO		

LIVEWORKSHEETS