Counting to 5

Count the pictures in each set and write the number.

1) 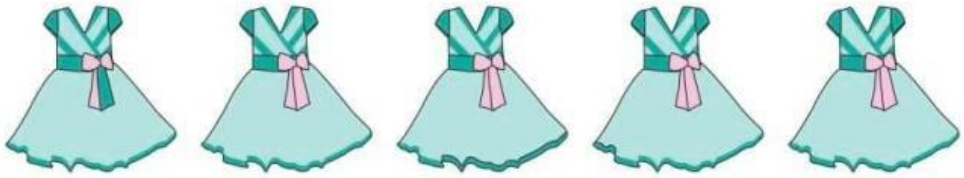	
2) 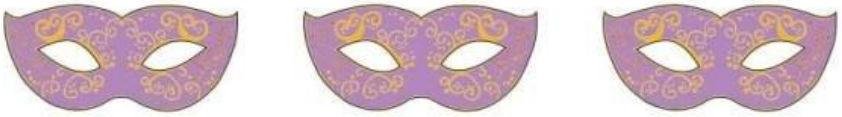	
3) 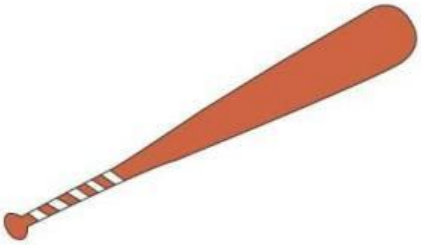	
4) 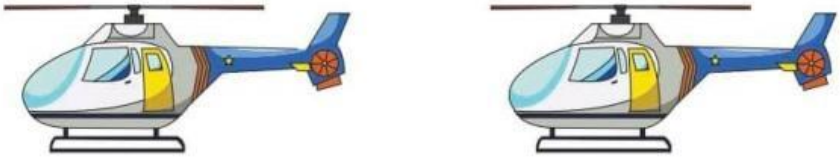	
5) 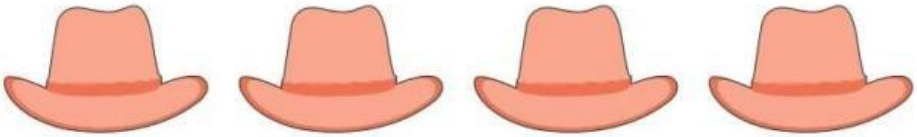	

LIVEWORKSHEETS