CONTROL . LAS FRACCIONES

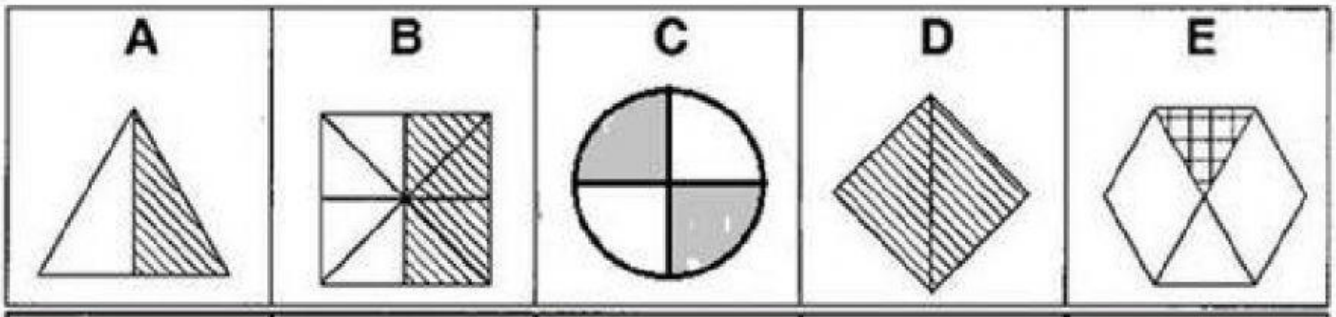

COMPLETA EL CUADRO, PARA ELLO OBSEVA BIEN LAS FIGURAS:

FIGURA	NUMERADOR	DENOMINADOR	FRACCIÓN	CÓMO SE LEE
A				
B				
C				
D				
E				

LIVEWORKSHEETS

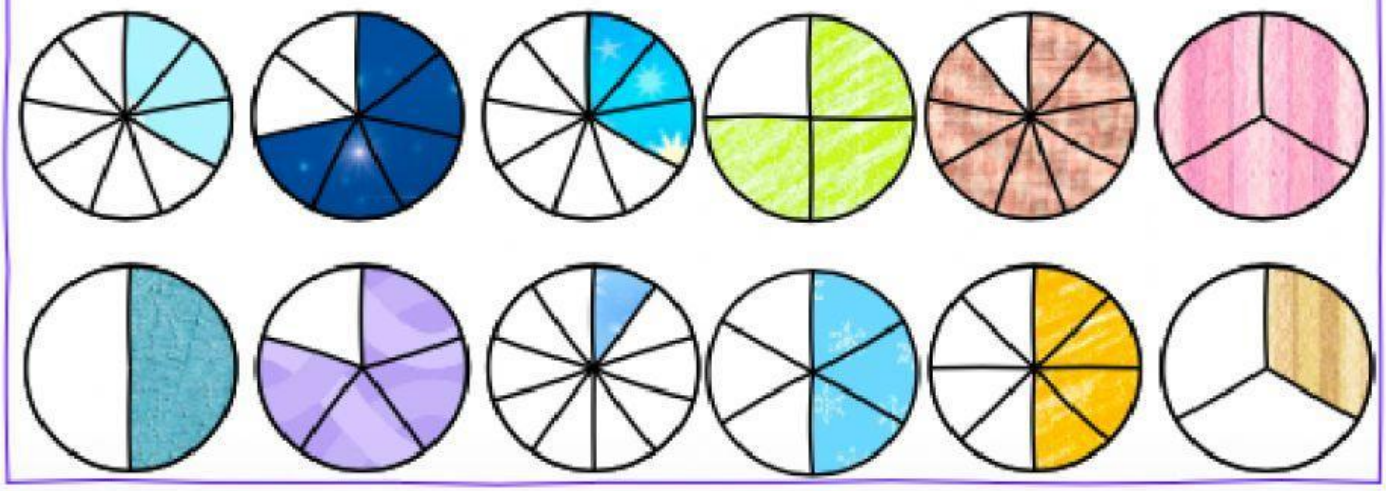

ARRASTRA CADA DIBUJO CON LA FRACCIÓN INDICADA

$\frac{3}{9}$	$\frac{3}{6}$	$\frac{8}{9}$
$\frac{4}{5}$	$\frac{3}{4}$	$\frac{1}{10}$
$\frac{1}{3}$	$\frac{4}{8}$	$\frac{5}{7}$
$\frac{3}{9}$	$\frac{3}{3}$	$\frac{1}{2}$

LIVEWORKSHEETS

ESCRIBE LA FRACCIÓN Y COMPARA UTILIZANDO LOS SIGNOS > < O =

(1)

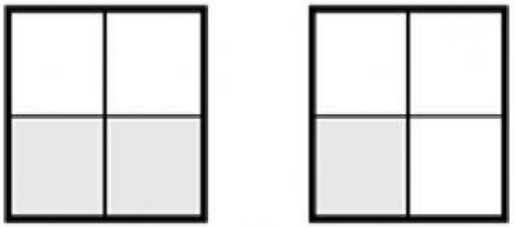

(2)

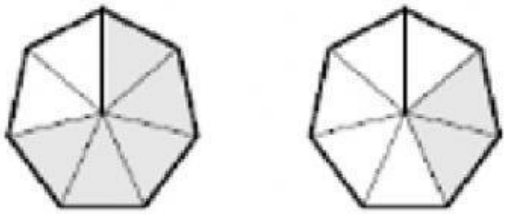

(3)

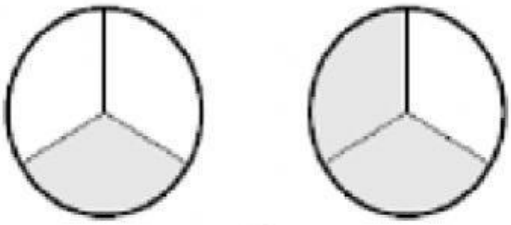

(4)

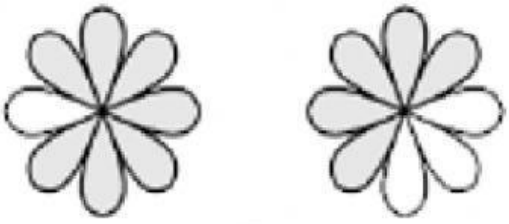

(5)

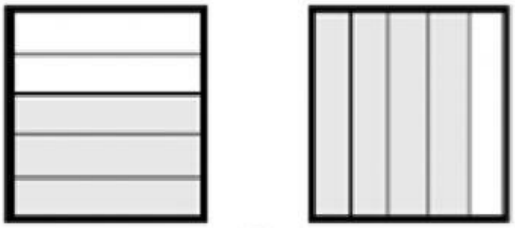

(6)

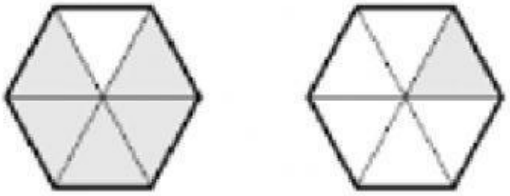

(7)

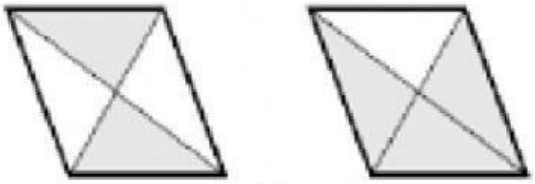

(8)

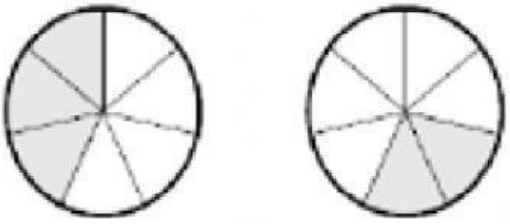

LIVEWORKSHEETS

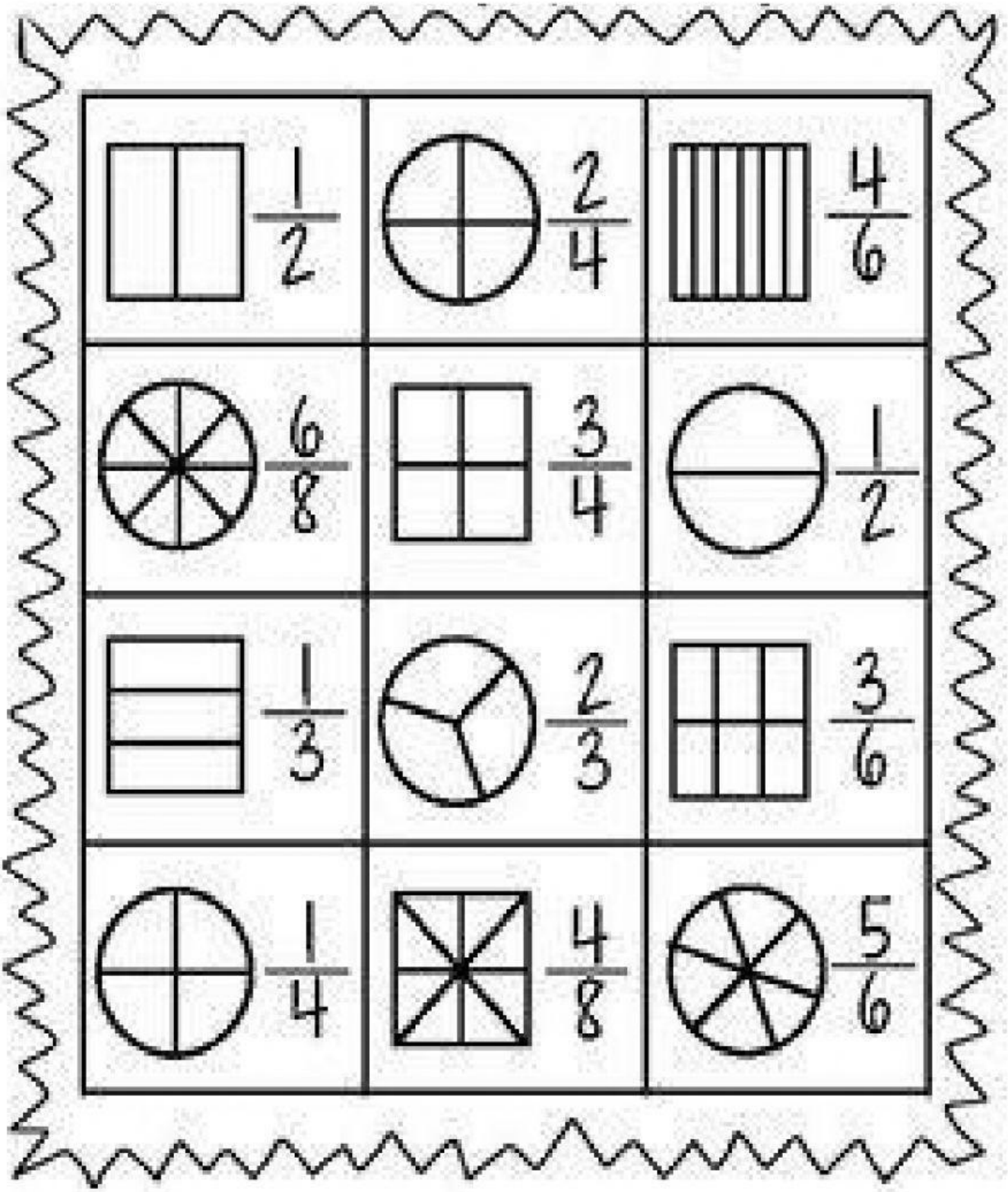

COLOREA LAS FIGURAS SEGÚN LO QUE INDICA LA FRACCIÓN QUE LAS REPRESENTA.

LIVEWORKSHEETS