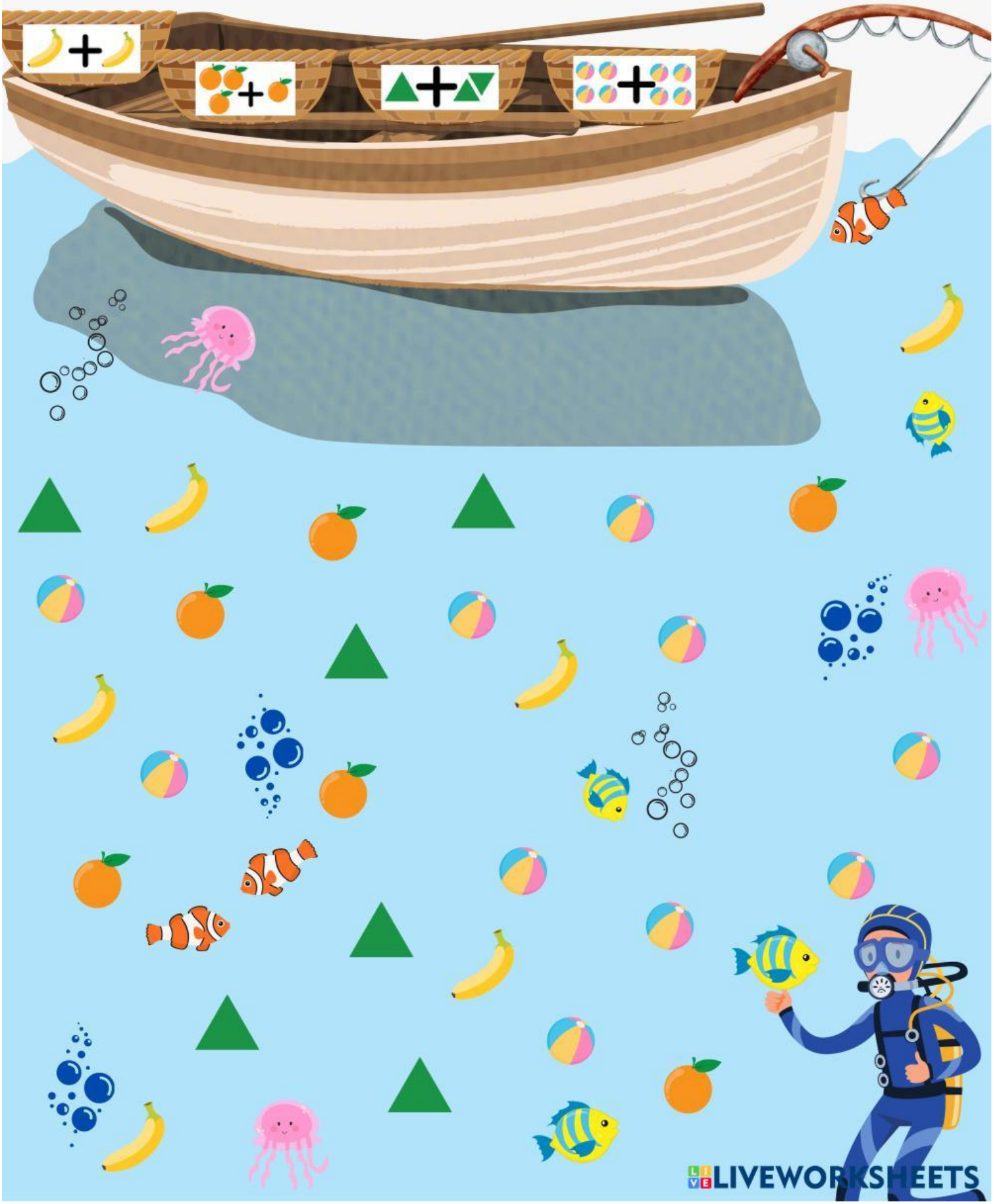

Answer the additions!

LIVEWORKSHEETS

Help them get to their objective!

Count the objects and choose the correct number at the end!

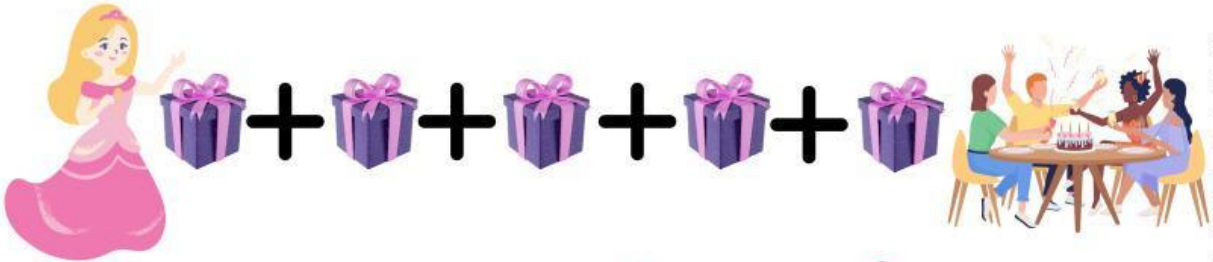

5 6

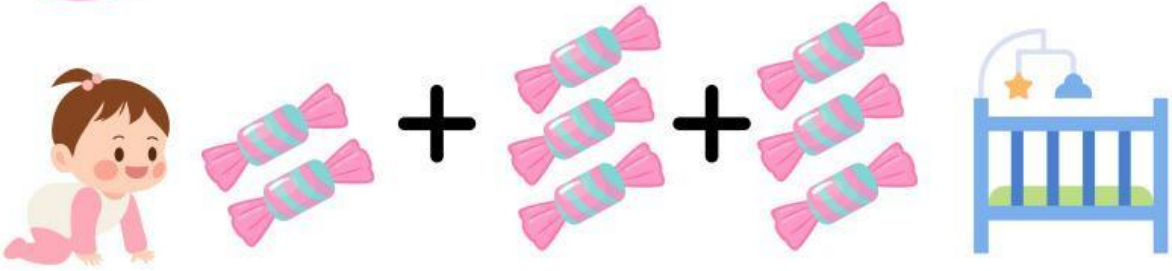

8 9

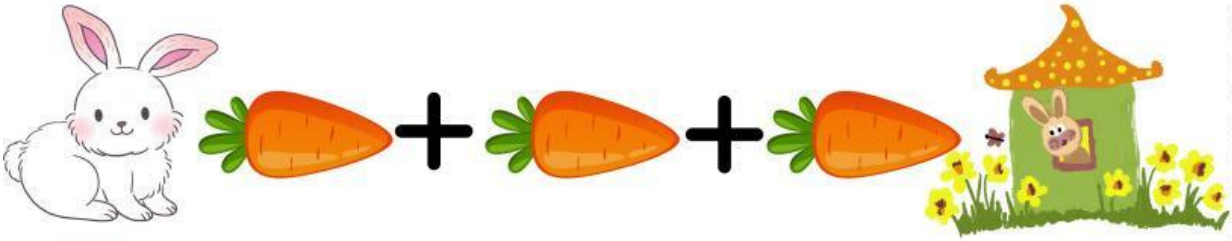

3 2

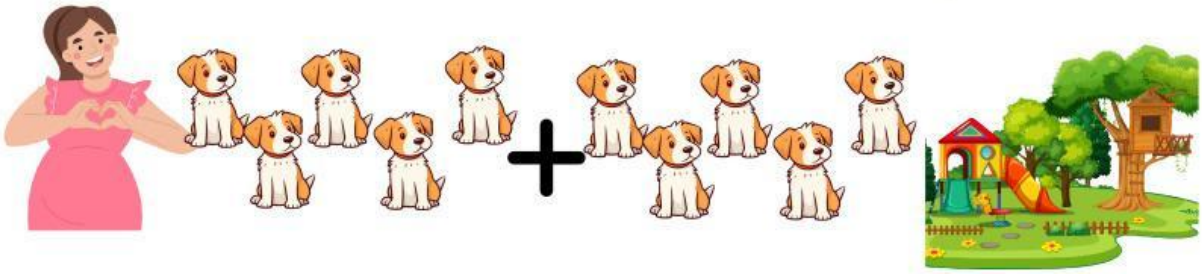

10 5

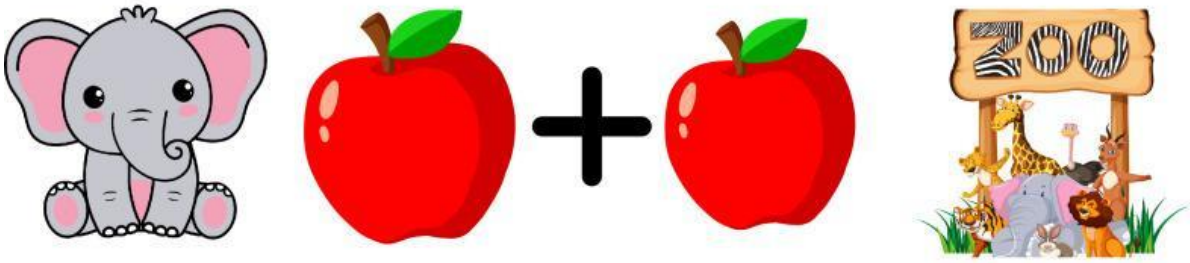

3 2

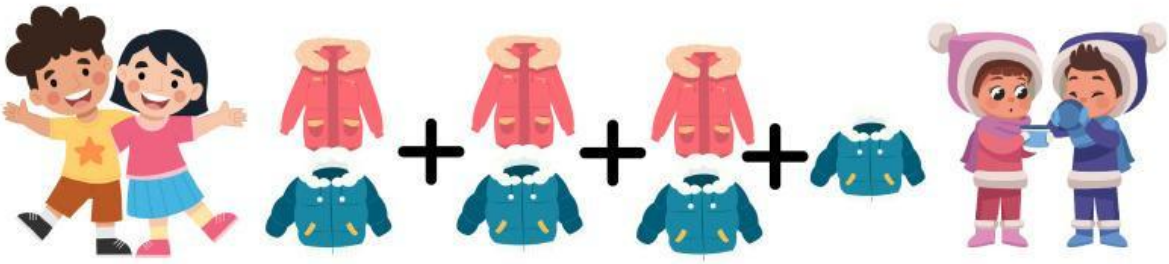

9 7

LIVEWORKSHEETS