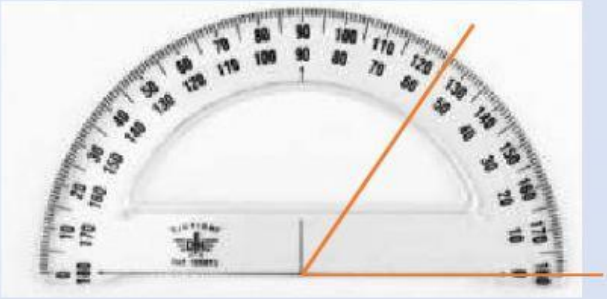

Escribe cuánto miden los siguientes ángulos y luego elige de qué tipo son:

_____ 0 _____

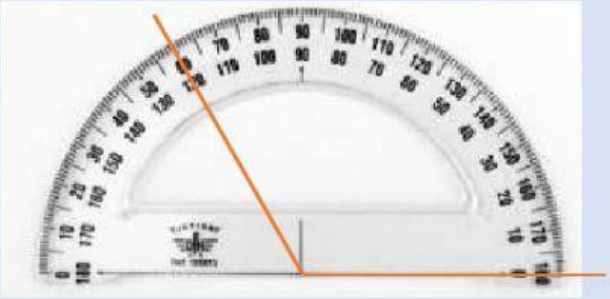

_____ 0 _____

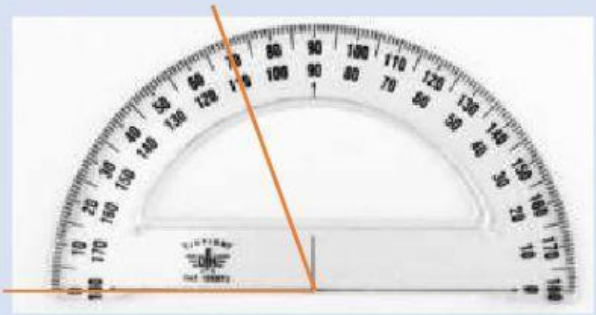

_____ 0 _____

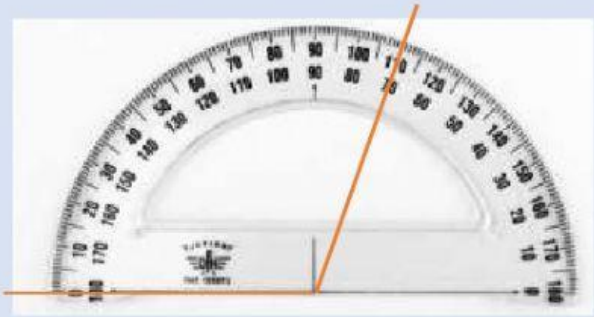

_____ 0 _____

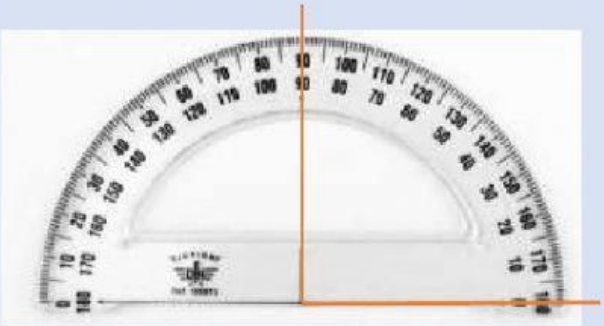

_____ 0 _____

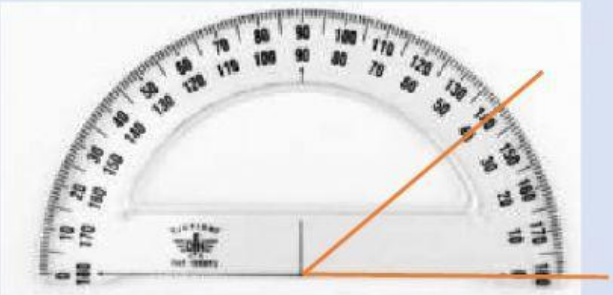

_____ 0 _____

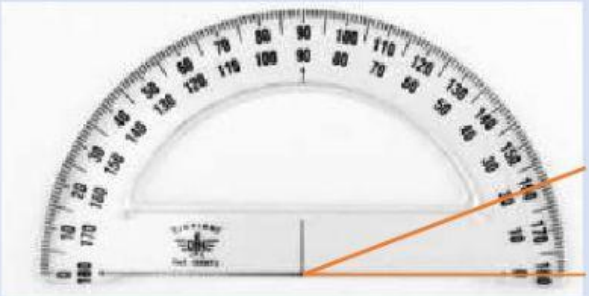

_____ 0 _____

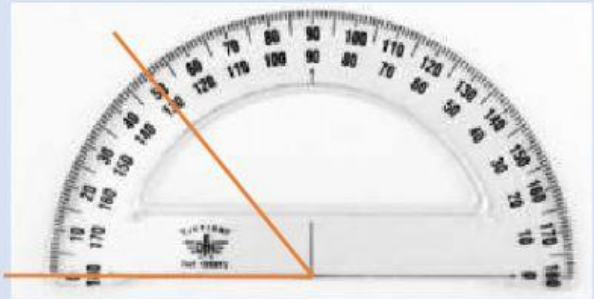

_____ 0 _____

LIVEWORKSHEETS