Name:

4 + 2 =

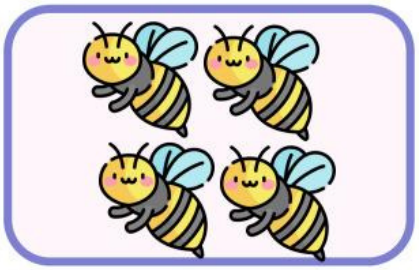

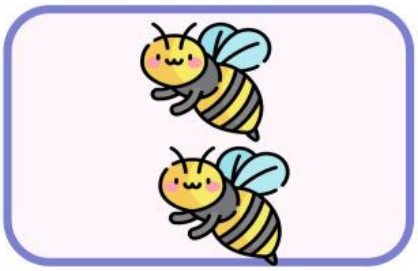

---

1 + 3 =

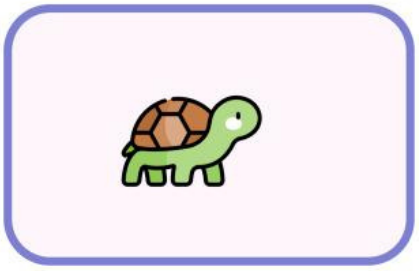

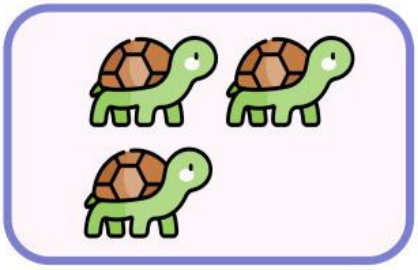

LIVEWORKSHEETS

2 + 1 =

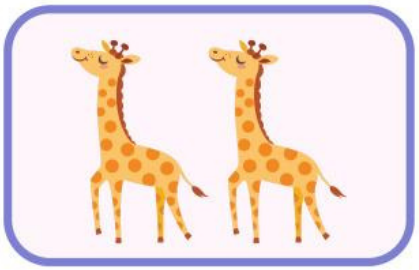

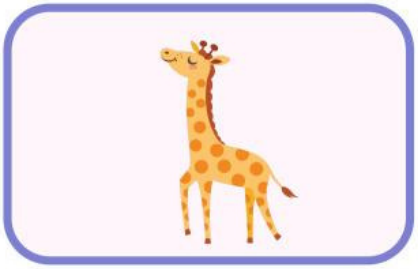

5 + 4 =

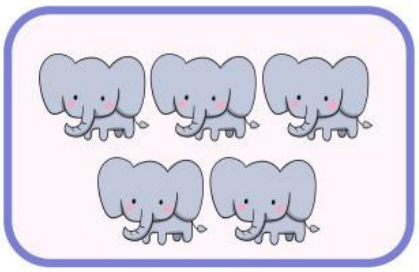

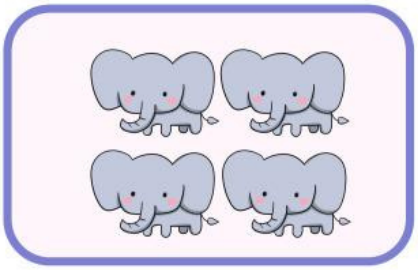

LIVEWORKSHEETS

3 + 5 =

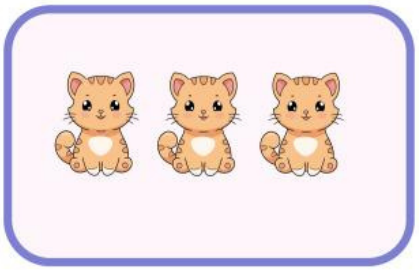

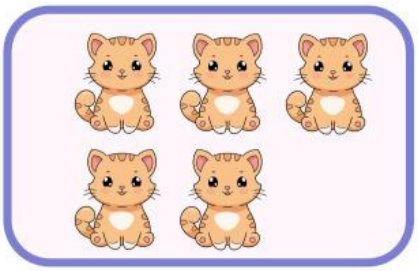

4 + 1 =

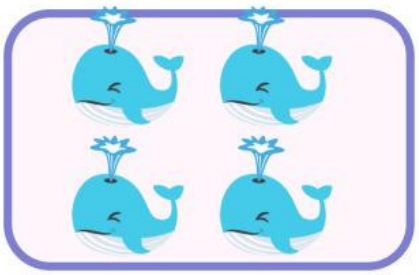

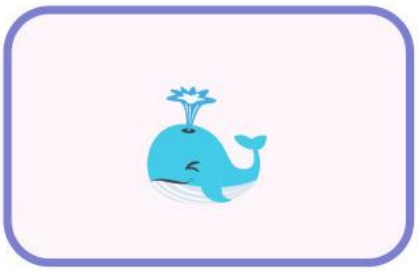

LIVEWORKSHEETS