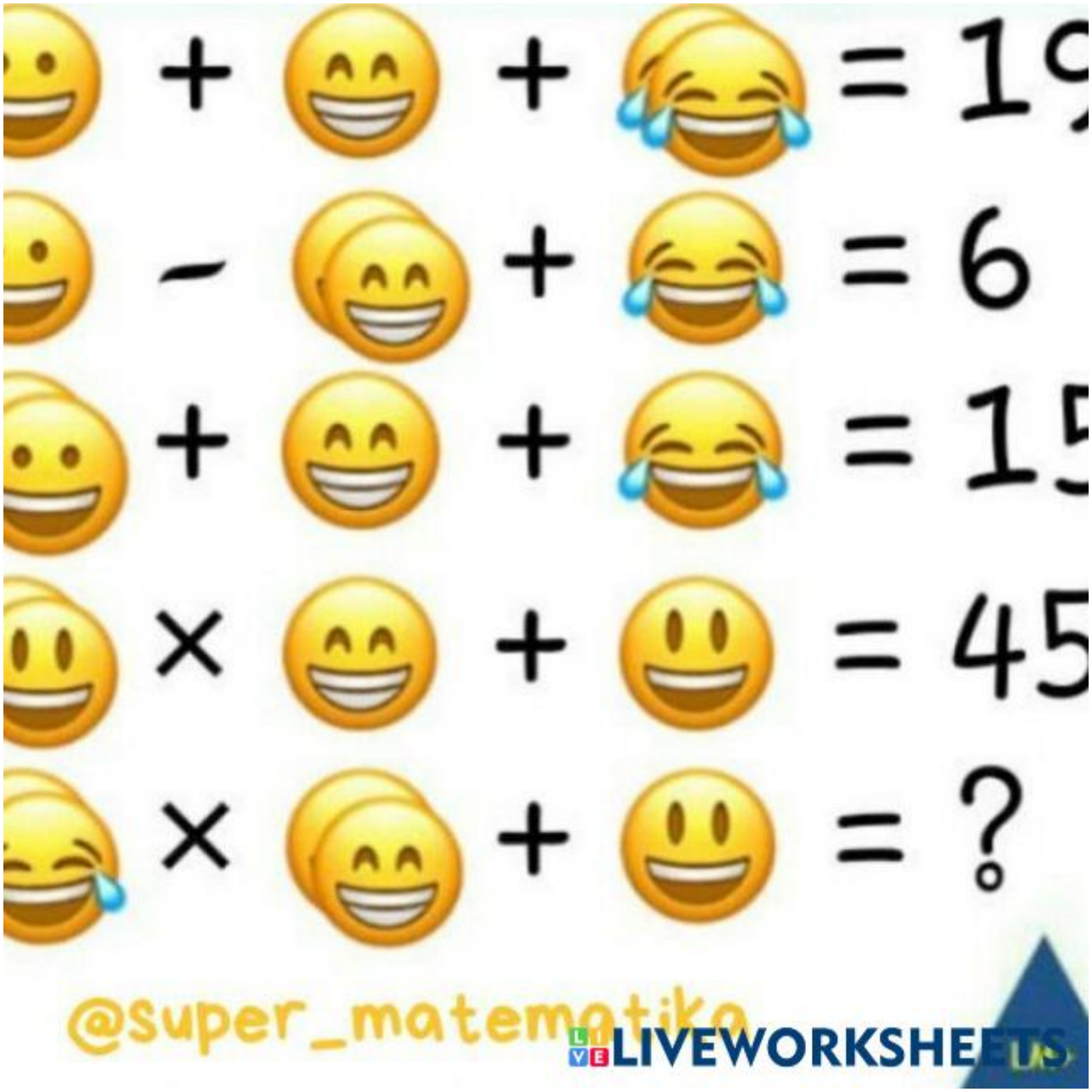
+ + = 19
− + = 6
+ + = 15
× + = 45
× + = ?
@super_matematika
LIVEWORKSHEETS