Our World

1.

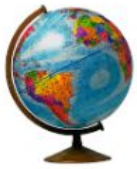

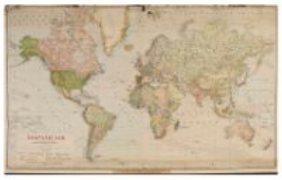

Label the Earth representations.

A _____ is the same shape as the Earth. It's a **sphere.**

On a _____ you can see all the continents and oceans at the same time. It is **flat.**

globe world map

2.

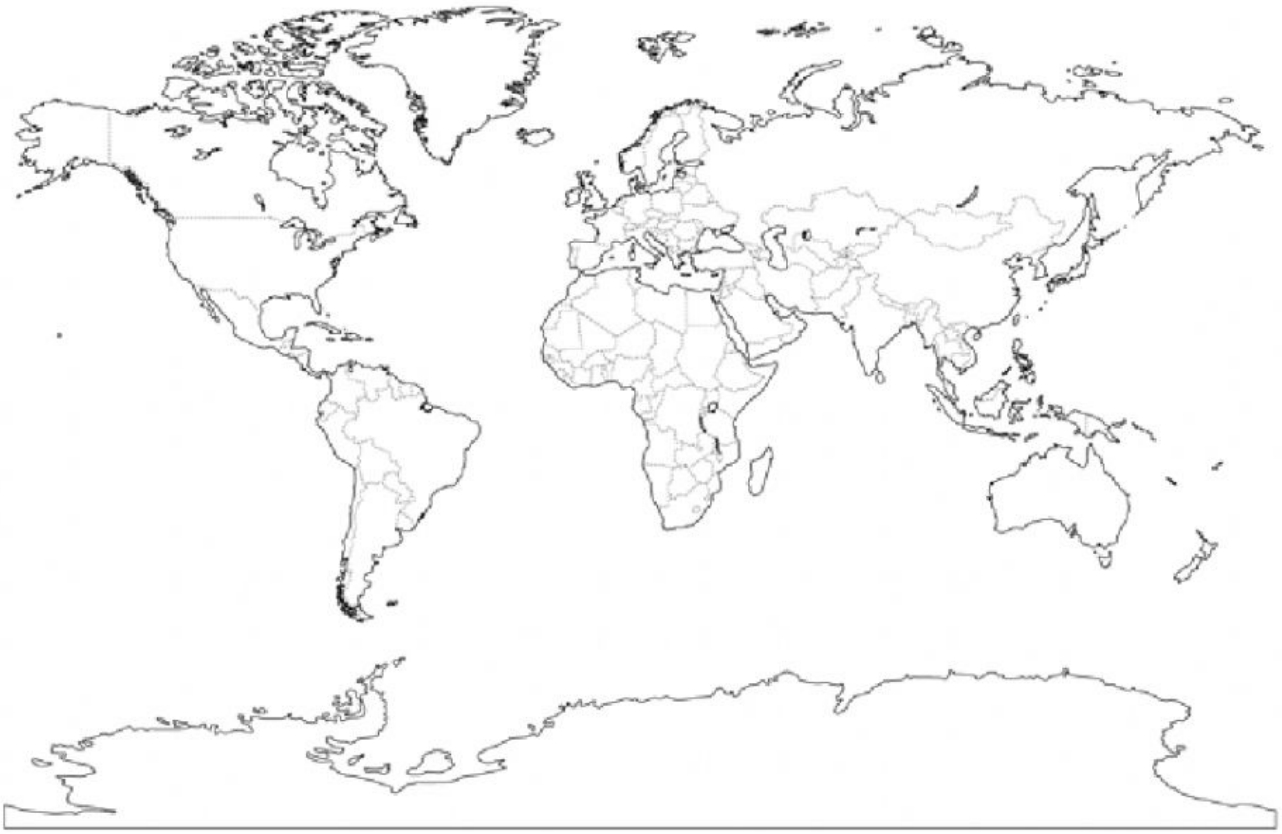

Where is Spain on the map?

- Put this red dot in Spain.

What continent is Spain in? _____

LIVEWORKSHEETS

3.

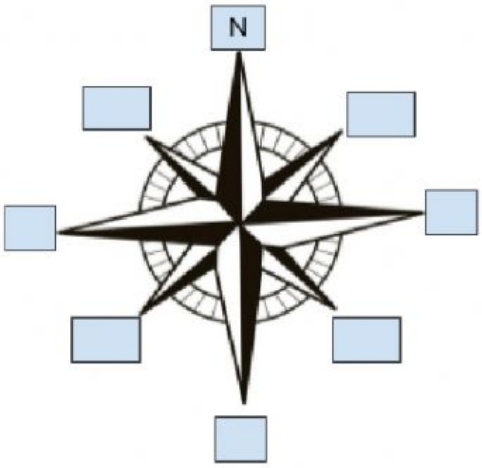

Write the four cardinal points and the four intermediate points.

4.

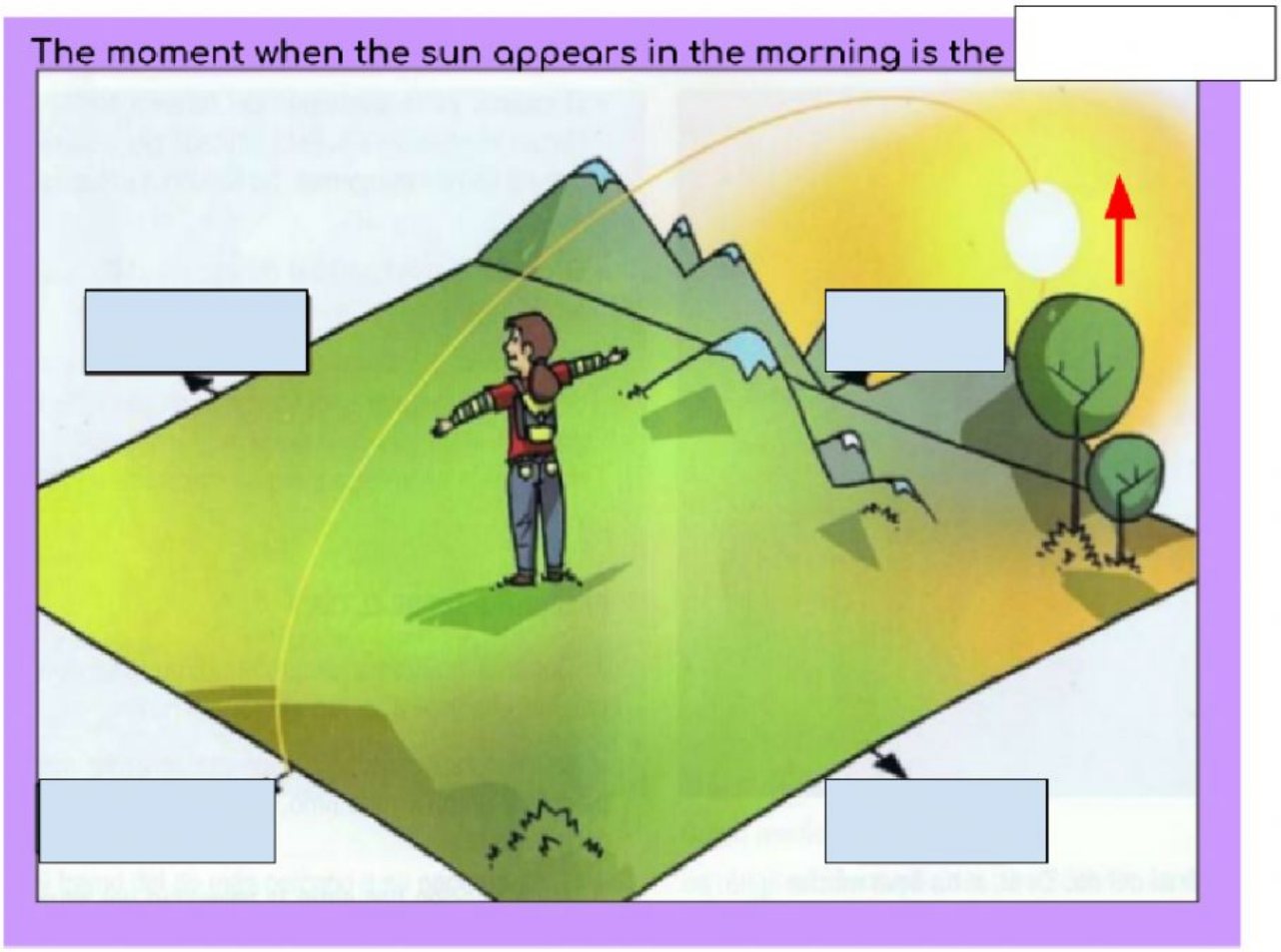

Label.

sunrise - sunset - north - west - south - east

LIVEWORKSHEETS

5.

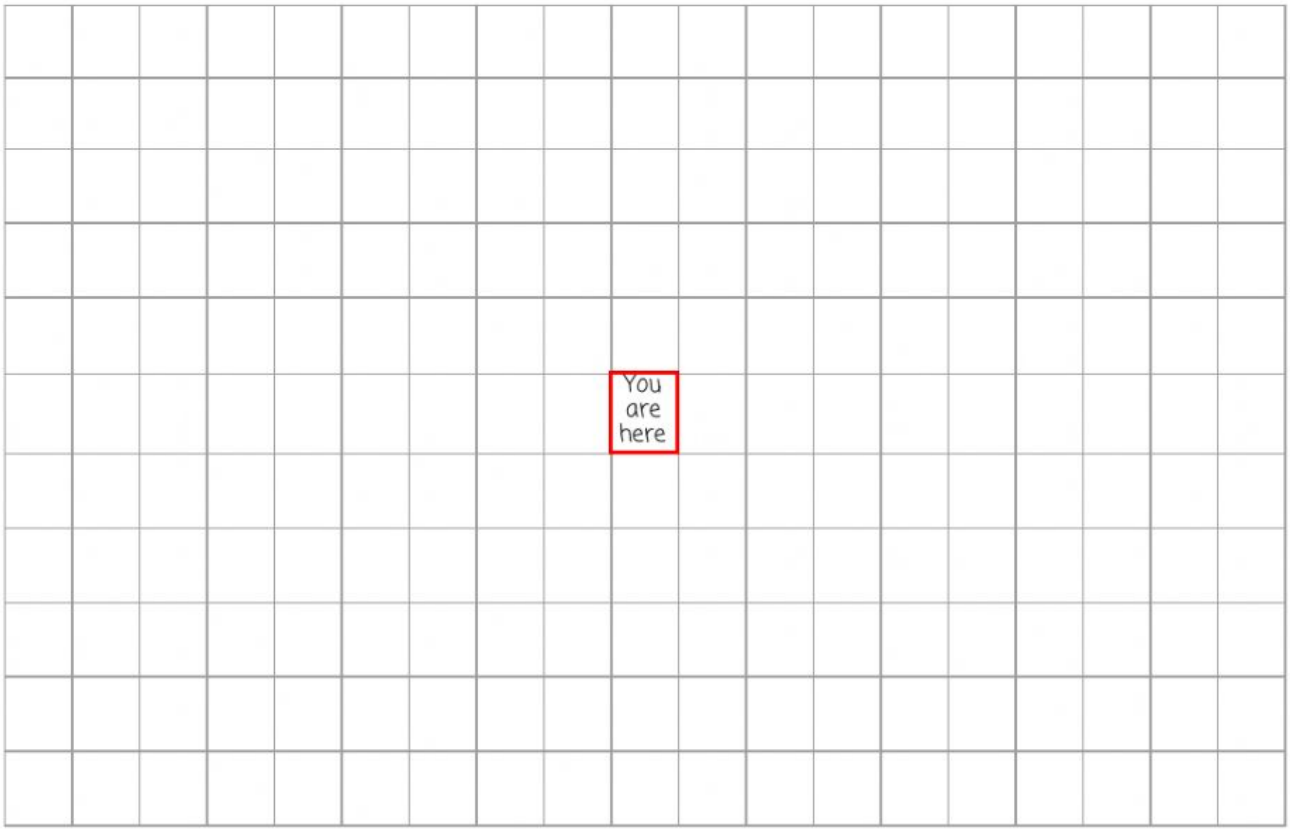

Drag and drop. Follow the North, South, East and West directions and put each shape in the correct place.

- 5 steps South, 1 step East
- 3 steps South, 2 steps West, 4 steps North
- 5 steps East, 3 steps North, 6 steps West
- 2 steps South-East
- 2 steps East, 4 steps North-East
- 3 steps South-West, 5 steps West

LIVEWORKSHEETS