2. What is Long? What is Round?

Worksheet - 3

Subject: Maths **Class: I**

Name: **Date :**

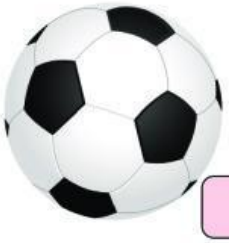

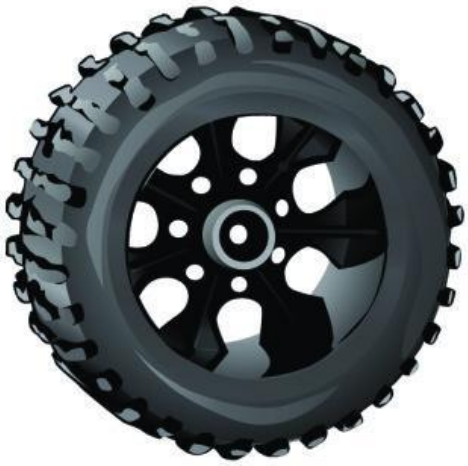

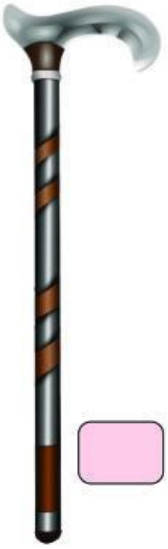

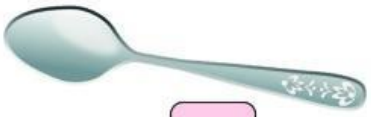

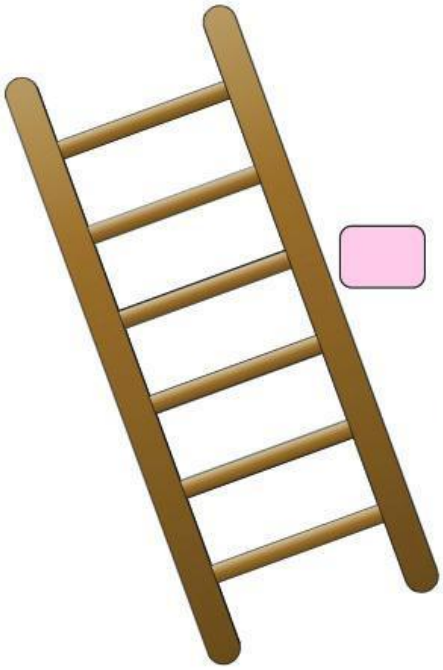

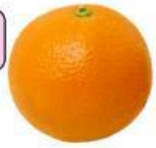

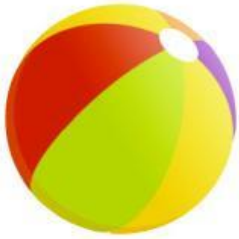

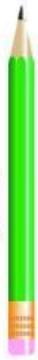

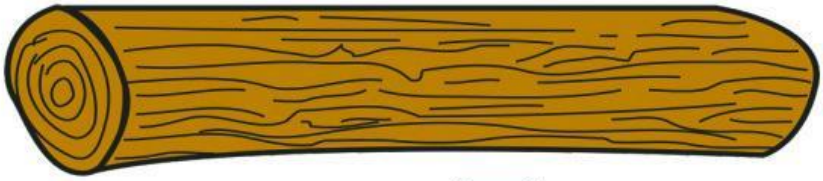

Tick (✔) the objects that are long:

LIVEWORKSHEETS