Fraction

Write the fraction for each shape

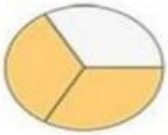 $\frac{2}{3}$	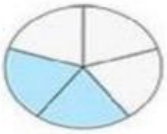 ___	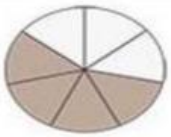 ___
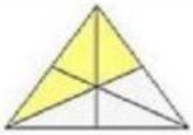 ___	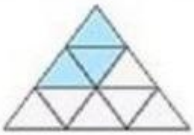 ___	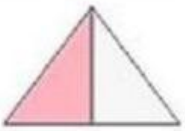 ___
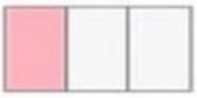 ___	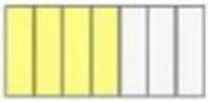 ___	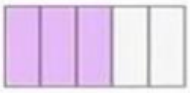 ___
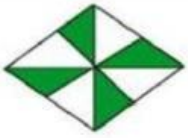 ___	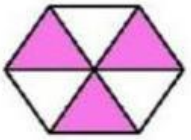 ___	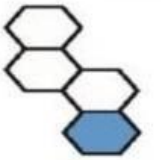 ___

LIVEWORKSHEETS