Class 1 How many

Name Worksheet Roll No.

1) Write the number of sticks.

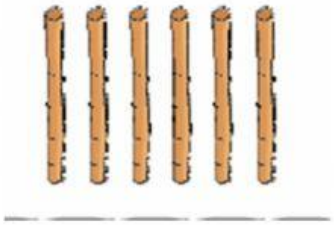	
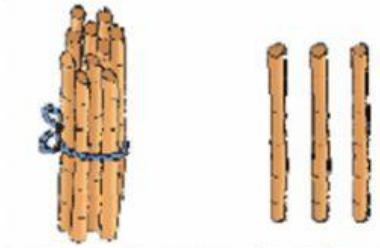	
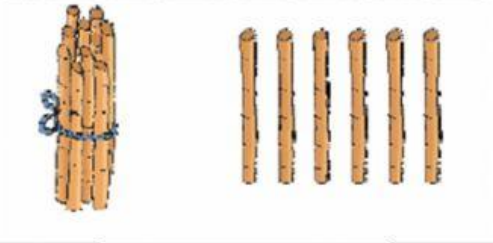	
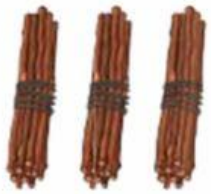	
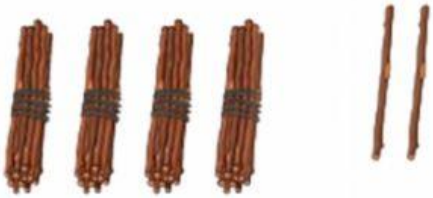	

LIVEWORKSHEETS

2)

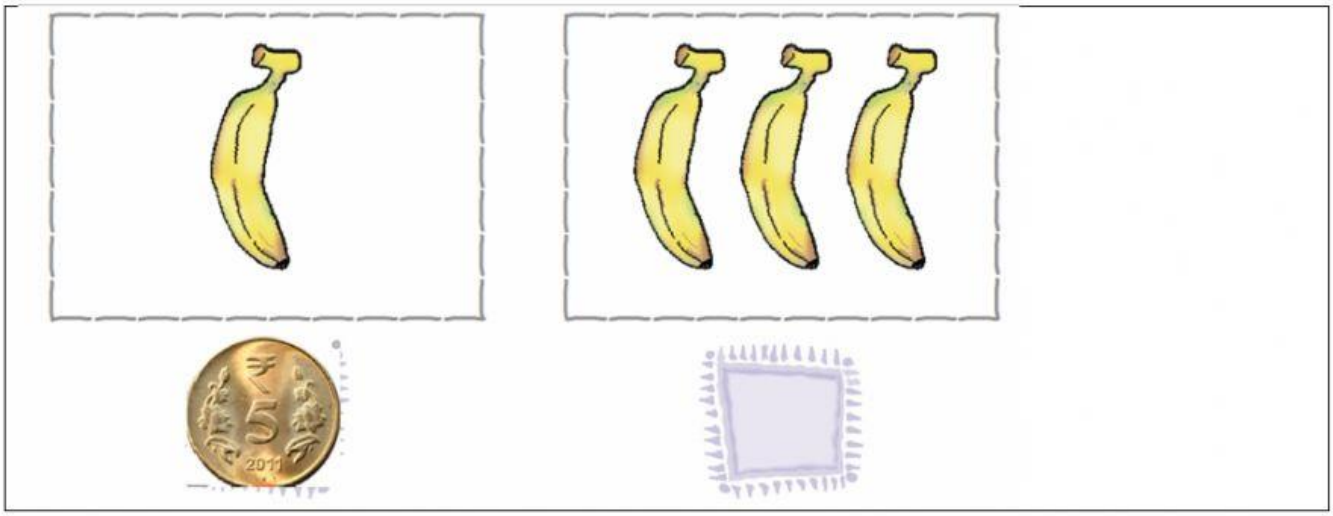

How much will the bananas cost?

3)

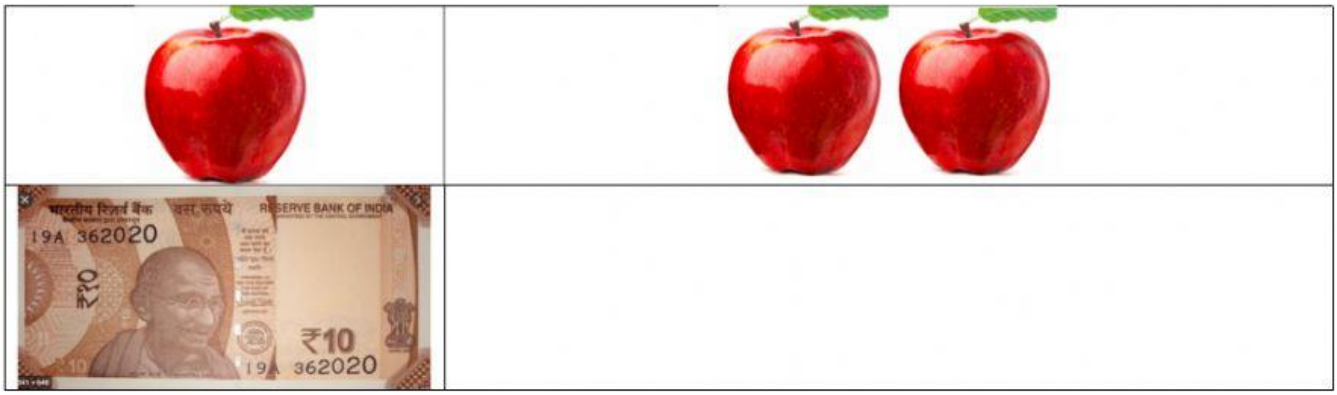

How much will the apple cost?

4)

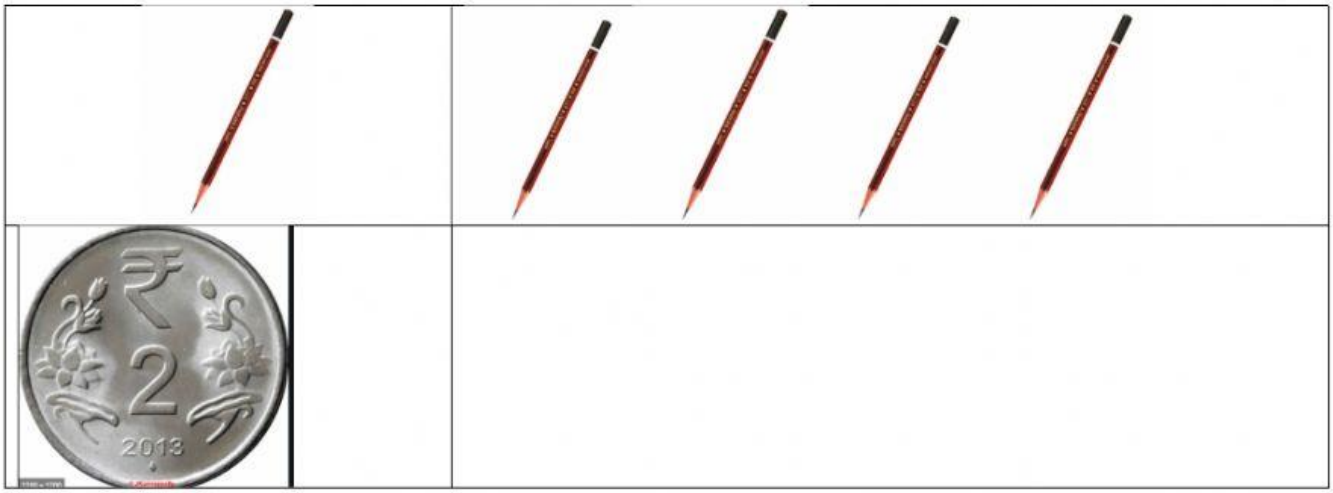

How much will the pencil cost?

LIVEWORKSHEETS

5) How many tens and ones are there?

Number	Tens	Ones
26		
40		
31		
87		

6) Select the biggest number.

37	49	54
17	26	12
85	55	75

Prepared by

Abhishek PRT

KV Mancherial

LIVEWORKSHEETS