Nama:

Kelas:

AKTIVITAS MANDIRI

Lembar kerja bagi siswa-siswi yang menyelesaikan tugasnya lebih cepat

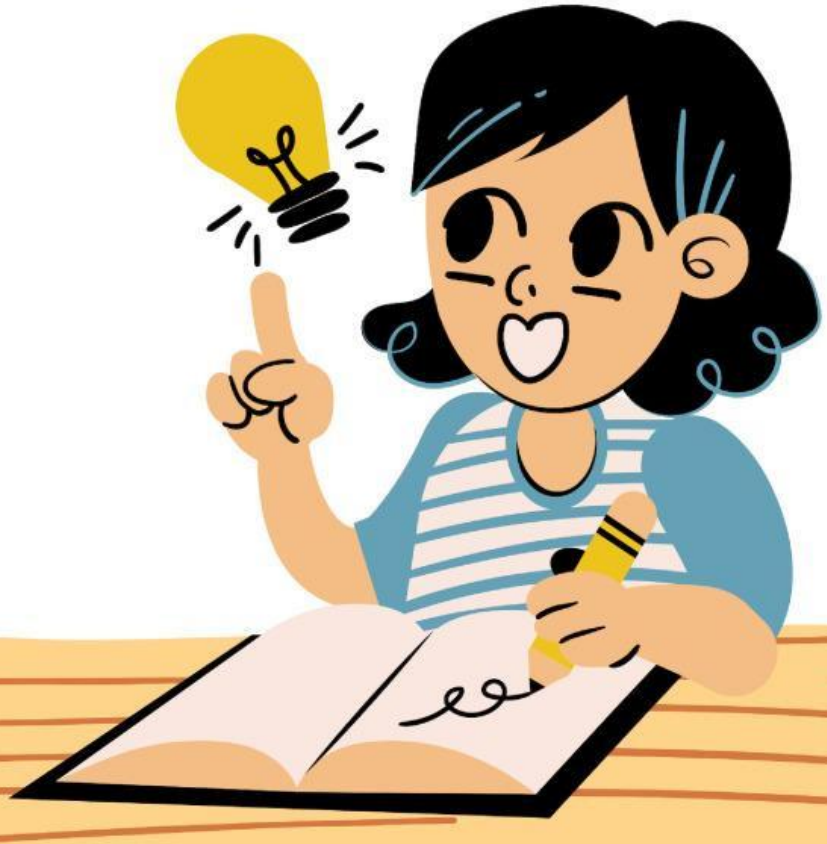

LIVEWORKSHEETS

TABEL 100

Lengkapi kotak-kotak yang kosong dengan angka yang sesuai sehingga lengkap sampai 100.

1									
							18		
	22								30
									50
				55					
									80
			84						
									100

LIVEWORKSHEETS

PENJUMLAHAN

Tuliskan angka yang hilang agar kalimat matematikanya menjadi benar

10	10	10	10
☐ + 7	8 + ☐	5 + ☐	4 + ☐
15	17	16	19
☐ + 10	☐ + 10	☐ + 10	☐ + 10
☐	☐	☐	☐
3 + 10	2 + 10	5 + 10	7 + 10
15	9	12	8
☐ + 5	☐ + 3	☐ + 10	☐ + 6
☐	☐	☐	☐
5 + 3	6 + 7	2 + 6	4 + 8

LIVEWORKSHEETS

PENJUMLAHAN

Lingkari nilai yang sesuai dengan jumlah pada gambar

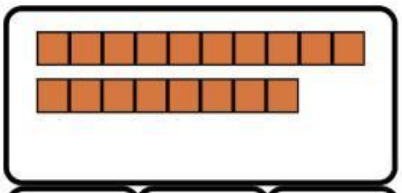

10 18 15

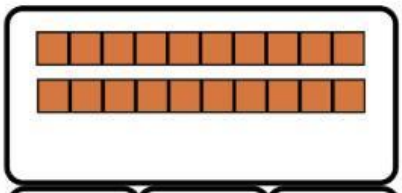

10 20 30

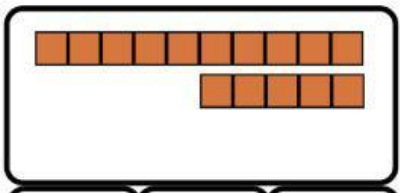

15 16 17

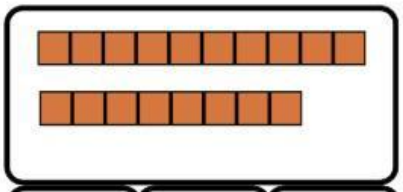

18 19 20

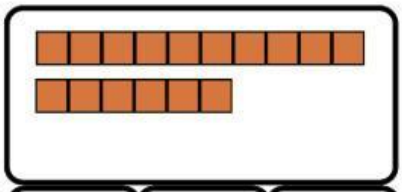

14 18 16

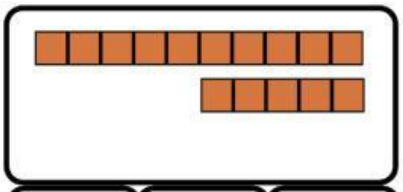

19 17 15

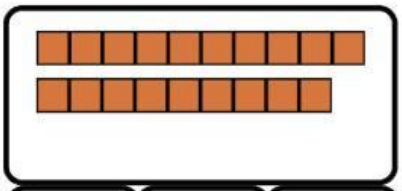

18 19 29

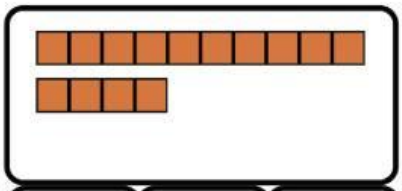

14 16 18

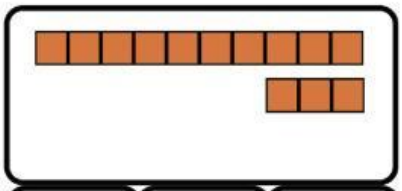

12 13 14

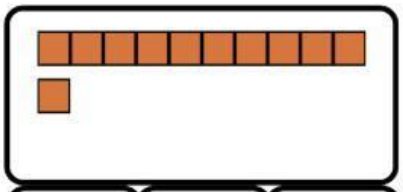

9 10 11

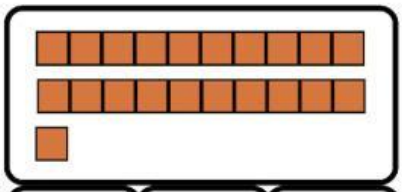

23 22 21

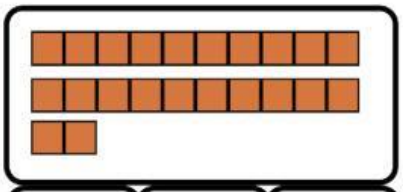

23 22 21

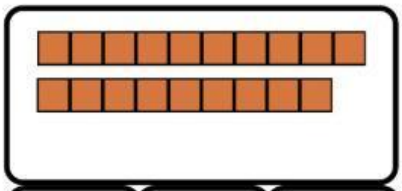

10 14 19

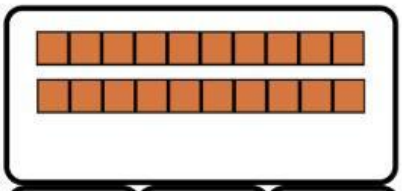

10 20 30

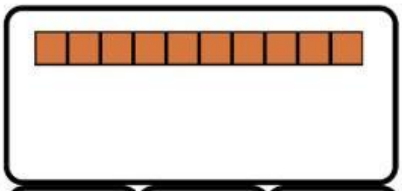

10 9 8

LIVEWORKSHEETS

PENGURANGAN

Beri tanda silang sesuai kalimat matematika kemudian hitung dan tulis hasilnya

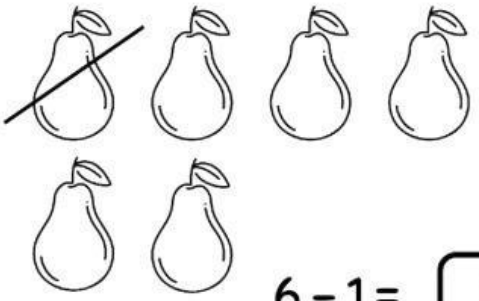

6 – 1 = 5

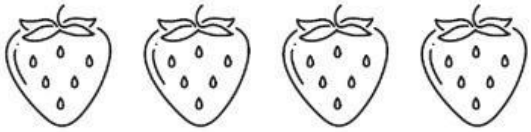

4 – 2 = ☐

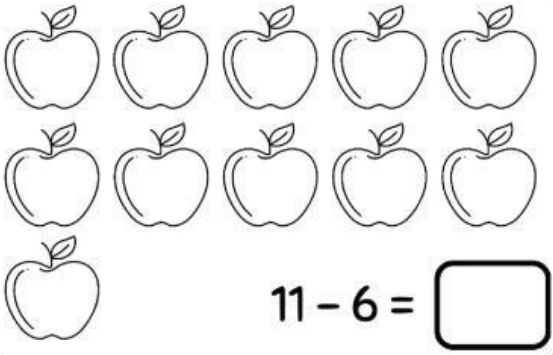

11 – 6 = ☐

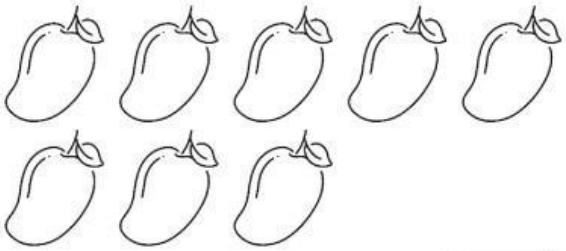

8 – 5 = ☐

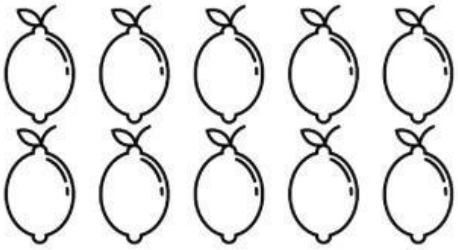

10 – 6 = ☐

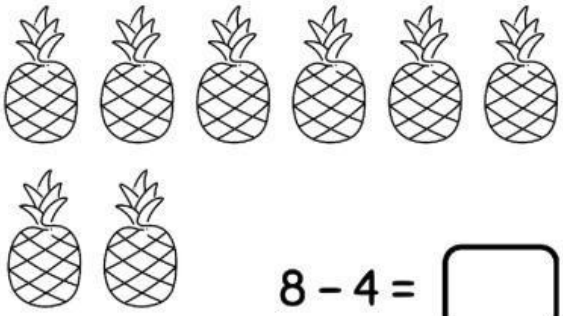

8 – 4 = ☐

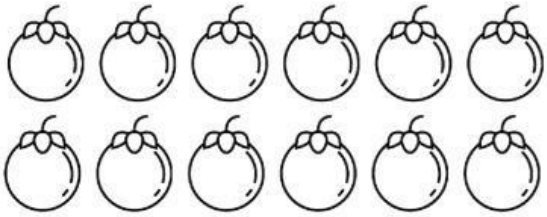

12 – 7 = ☐

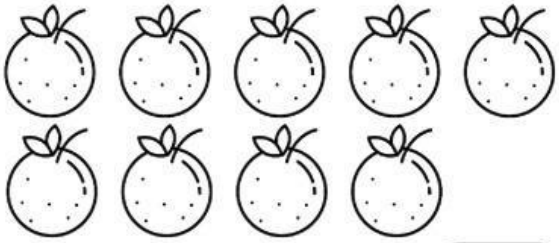

9 – 9 = ☐

LIVEWORKSHEETS

PENGURANGAN

Hitung dan tuliskan jumlah hewan di tiap kotak. Beri tanda silang sesuai kalimat matematika kemudian hitung dan tulis hasilnya

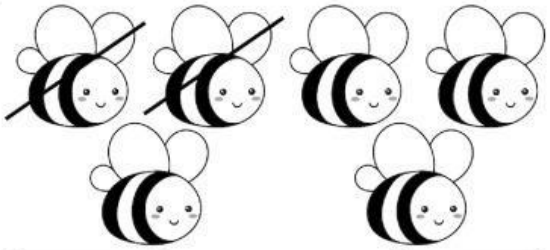

6 - 2 = 4

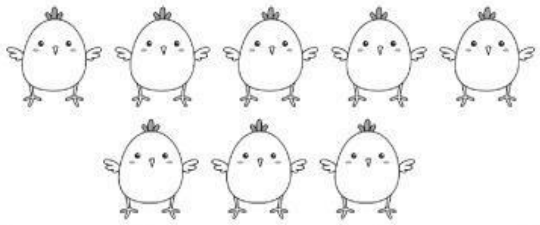

__ - 1 = __

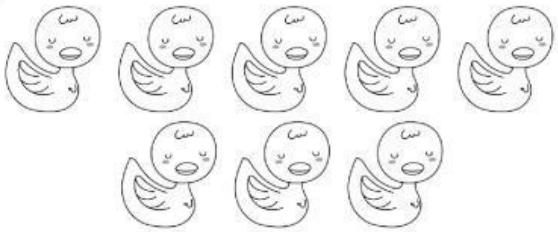

__ - 4 = __

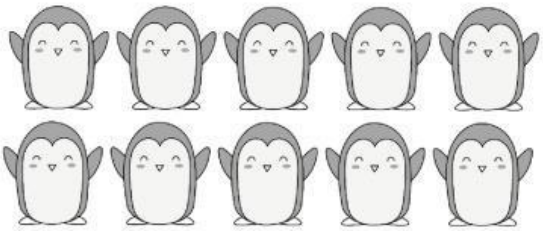

__ - 5 = __

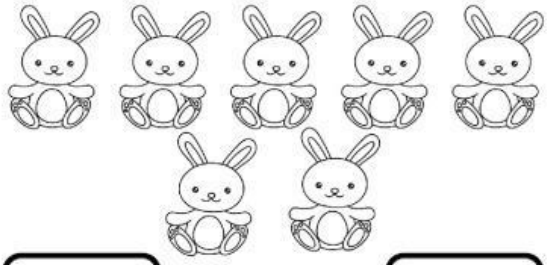

__ - 6 = __

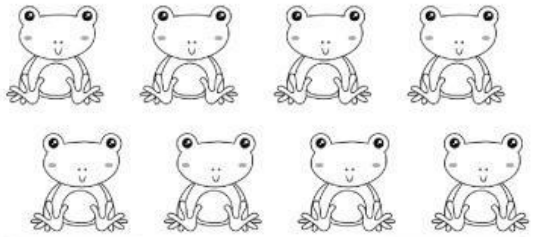

__ - 1 = __

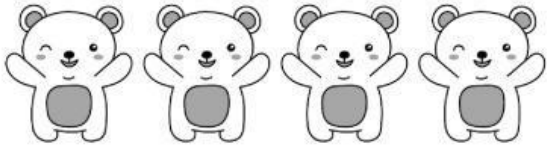

__ - 2 = __

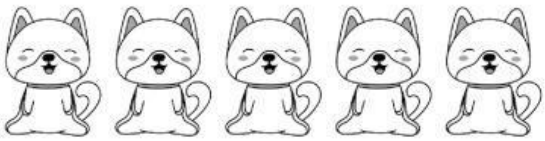

__ - 3 = __

LIVEWORKSHEETS