SOLID FIGURES

I. Identify the following solid figures and count the no. of faces, edges, and vertices.

SOLID FIGURES	No. of FACES	No. of EDGES	No. of VERTICES
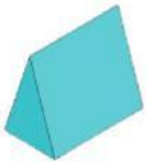			
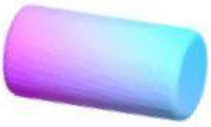			
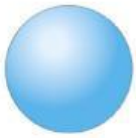			

CYLINDER

RECTANGULAR PRISM

SPHERE

LIVEWORKSHEETS

II.

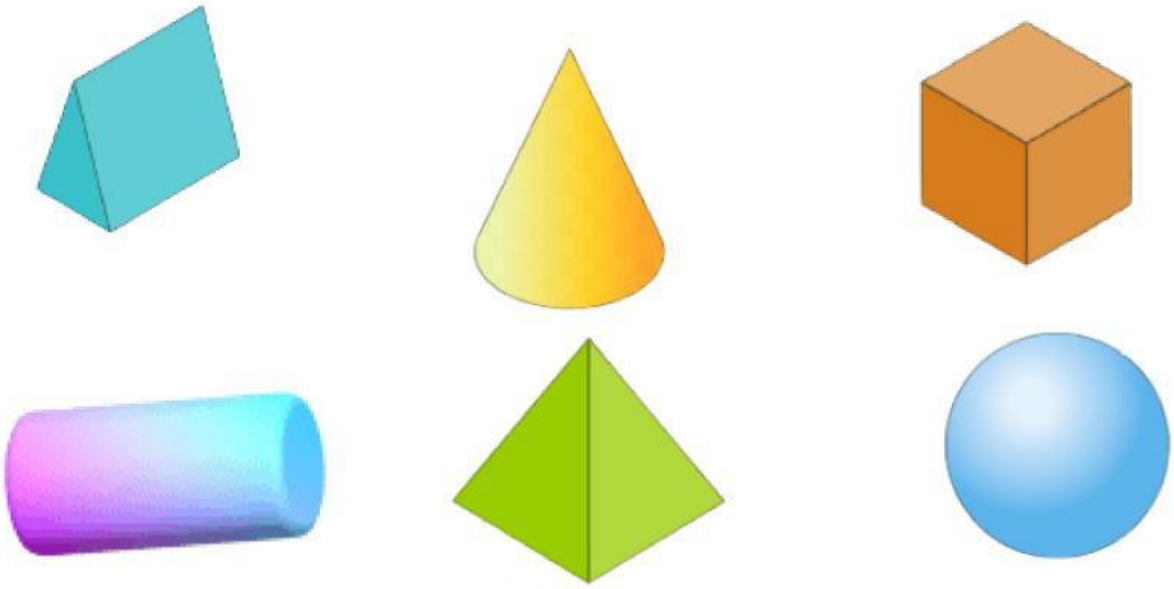

Classify the following figures into polyhedron and non-polyhedron.

Polyhedron	Non-polyhedron

LIVEWORKSHEETS