14A. Read and draw the time on the clocks.

It's quarter to two.

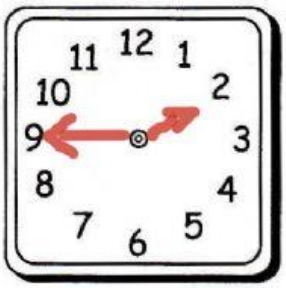

It's half past twelve.

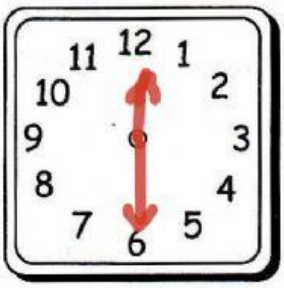

It's quarter past nine.

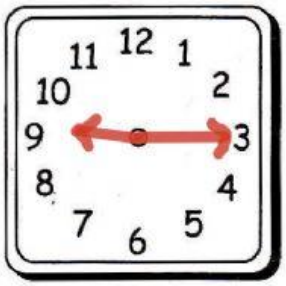

14B. ***What's the time? Look and write.***

1

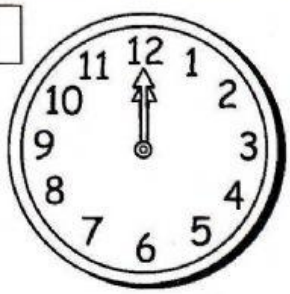

2

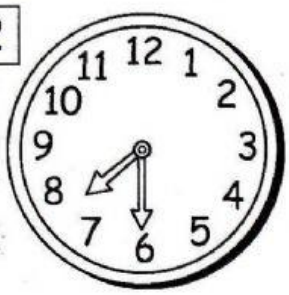

3

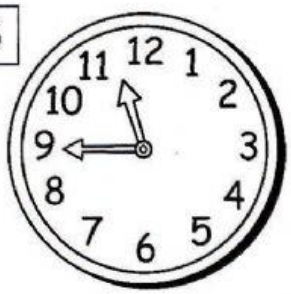

4

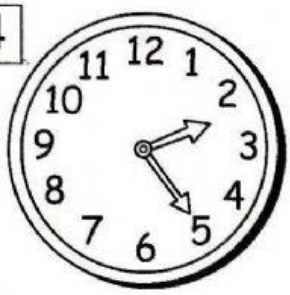

5

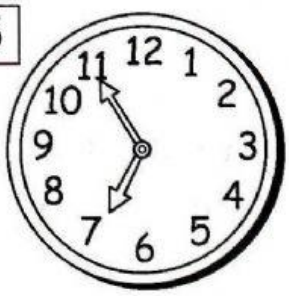

6

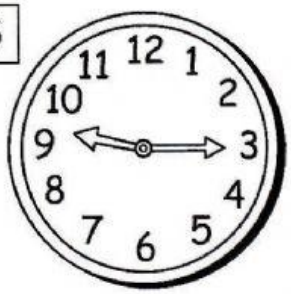

1. It's twelve o'clock.
2. _____
3. _____
4. _____
5. _____
6. _____
7. _____
8. _____

7

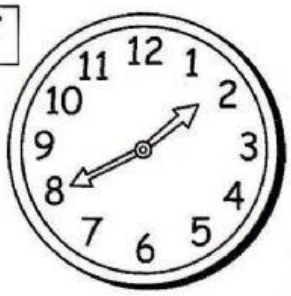

8

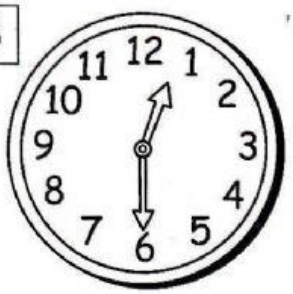

LIVEWORKSHEETS