Name: _____

Maths Concepts

AFTER

1. Look at the images in column A. Then find the same image in the options given in column B. Select the image which comes AFTER it.

Column A	Column B				
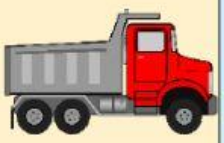	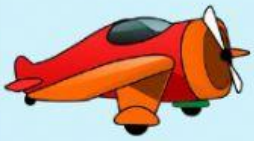	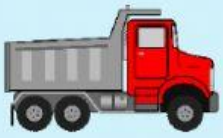	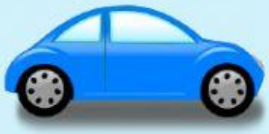	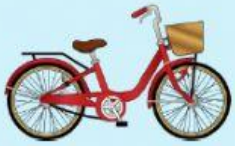
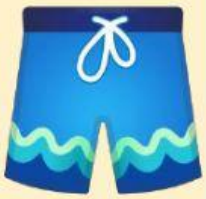	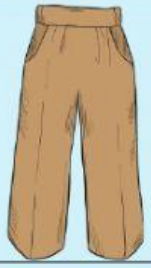	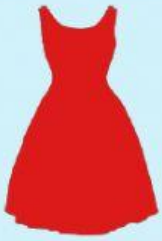	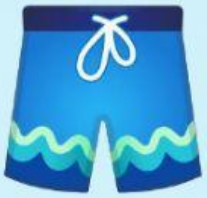	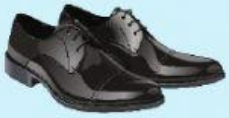
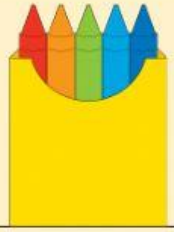	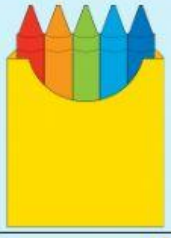	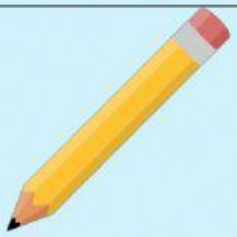	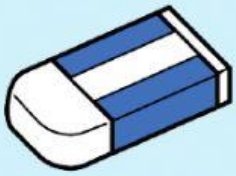	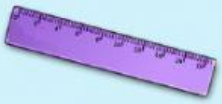
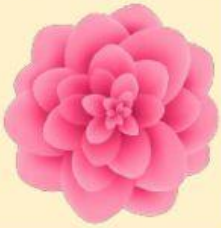	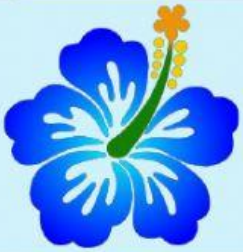	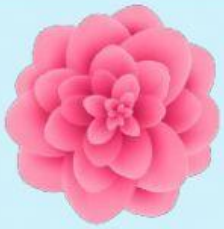	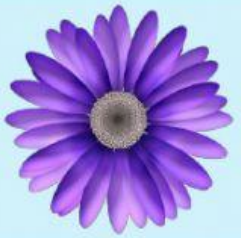	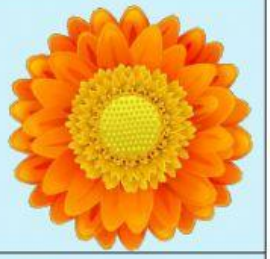
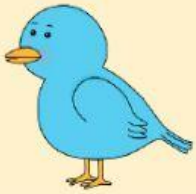	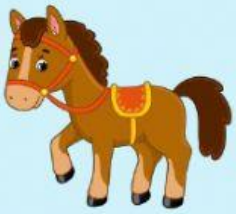	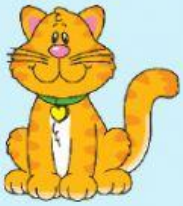	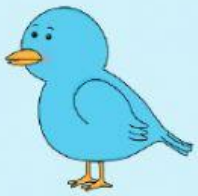	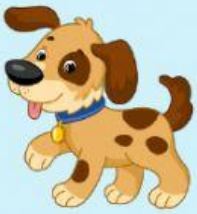

LIVEWORKSHEETS