


LET'S COUNT THEM

Hitunglah.



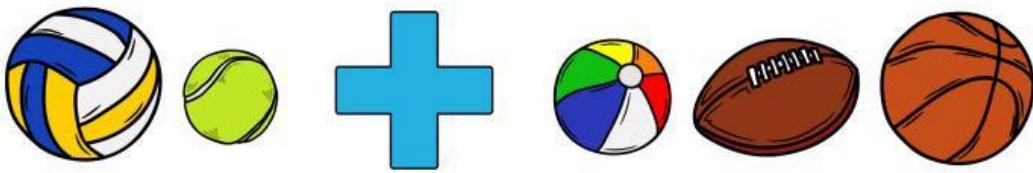
1 gift + 6 gifts = 7 gifts.
(one gift plus six gifts is seven gifts.)



_____ plus _____ is _____.

LET'S COUNT THEM

Hitunglah.



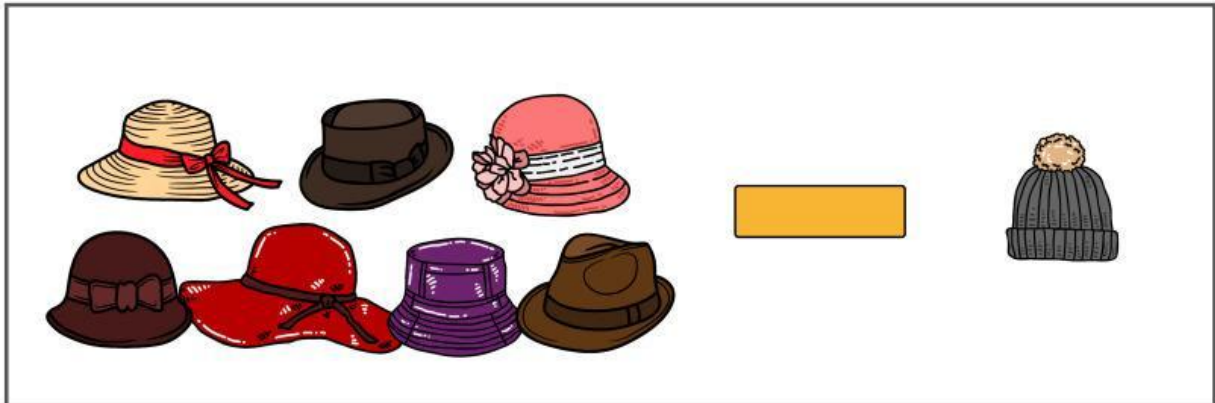
_____ plus _____ is _____.



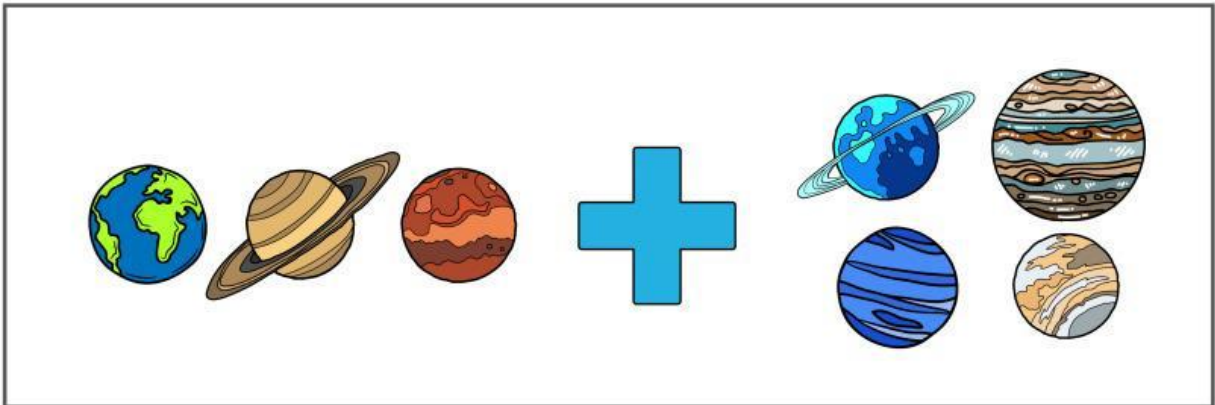
_____ minus _____ is _____.

LET'S COUNT THEM

Hitunglah.




_____ minus _____ is _____.



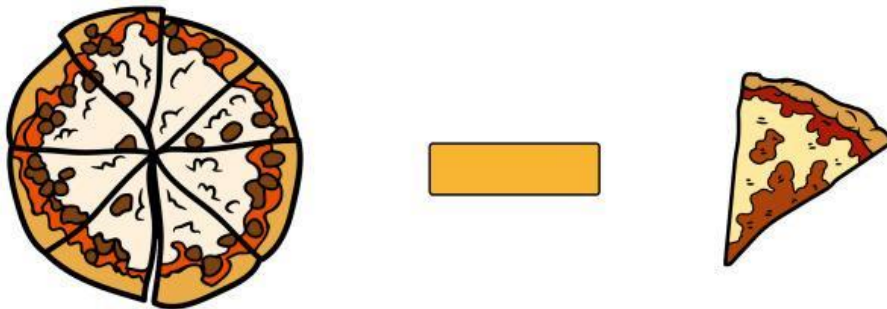
_____ plus _____ is _____.

LET'S COUNT THEM

Hitunglah.




_____ plus _____ is _____.




_____ minus _____ is _____.

LET'S COUNT THEM

Hitunglah.



_____ minus _____ is _____.



_____ plus _____ is _____.