Graphing

Name: _____

1. Count the number of symbols in each row. Place that number in the last column.
2. Answer the questions about the graph.

									total
scientist									
photo									
monarch									
website									
plant									

1. Which word has the most symbols?
2. Which word has the fewest symbols?
3. What is the highest number?
4. What is the lowest number?
5. Do any words have the same number?
6. Are there more plant symbols or website symbols?
7. How many more monarch symbols are there than scientist symbols?

monarch - scientist =

LIVEWORKSHEETS