WRITE THE TIME

Look at the clocks and write the time. Look at the example.

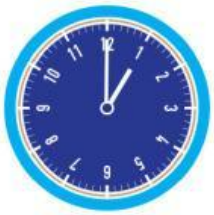 It's one o'clock.	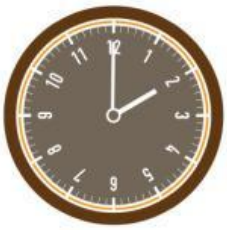 It's _____ o'clock.	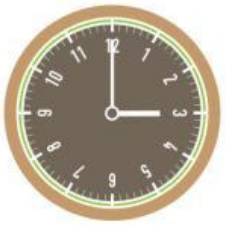 It's _____ o'clock.
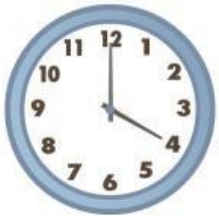 It's _____ o'clock.	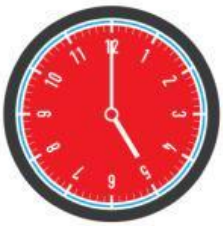 It's _____ o'clock.	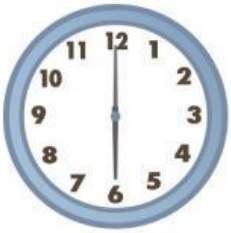 It's _____ o'clock.
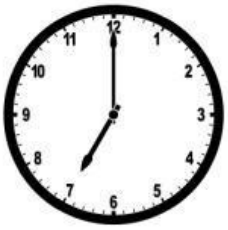 It's _____ o'clock.	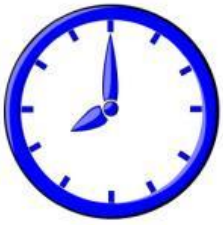 It's _____ o'clock.	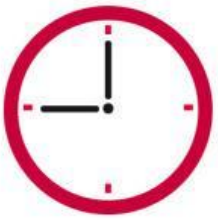 It's _____ o'clock.
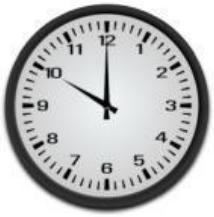 It's _____ o'clock.	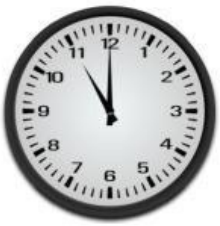 It's _____ o'clock.	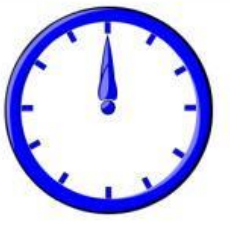 It's _____ o'clock.

LIVEWORKSHEETS