Worksheets: Fractions

1.

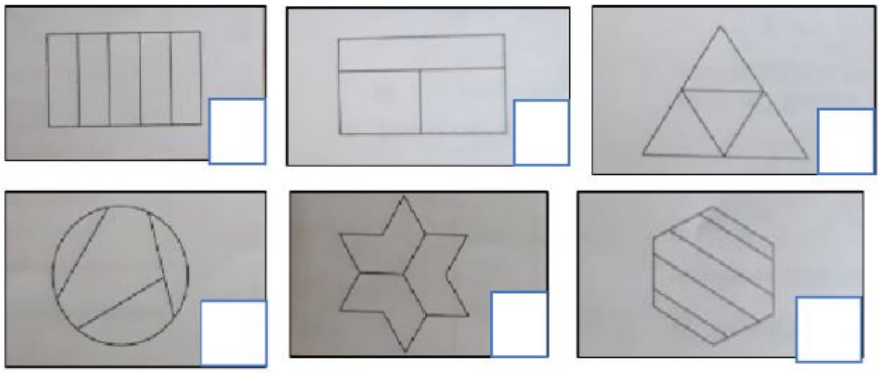

Put a Tick (Yes/No) in the box if the figure is cut into equal parts

2.

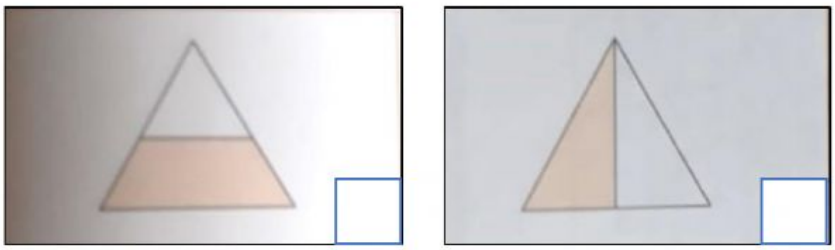

Put a Tick (Yes/No) in the box if one half of the triangle is shaded.

3.

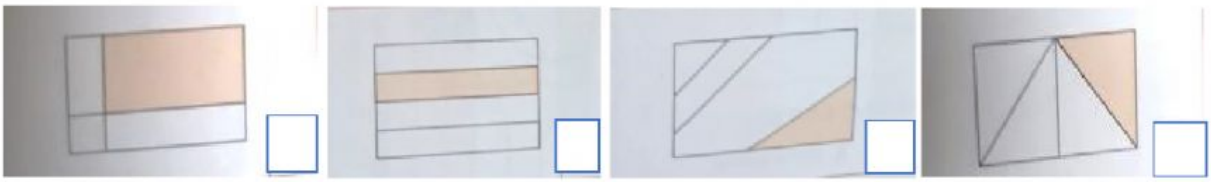

Put a Tick (Yes/No) in the box if one quarter of the rectangle is shaded.

4.

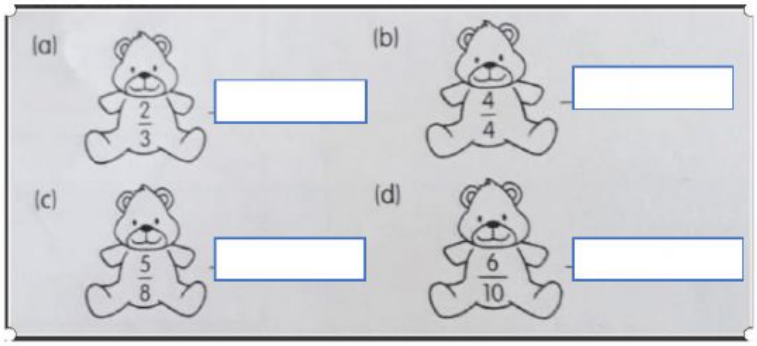

Write these fractions in **words**

5. Write these fractions in **numerals.**

a. Three quarters = ____ c. Two eighths= ____

b. Four fifths = ____ d. Five tenth ____

6. What fraction of each figure is shaded?

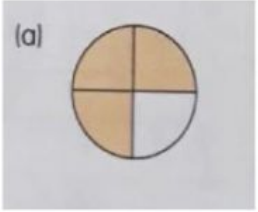

____

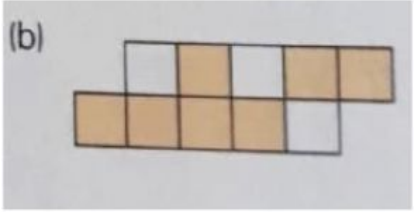

____

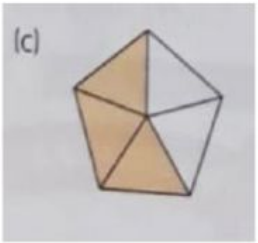

____

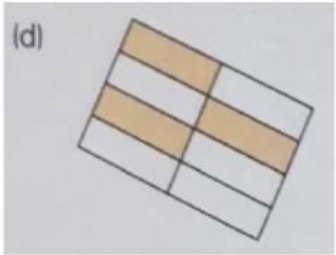

____

7.

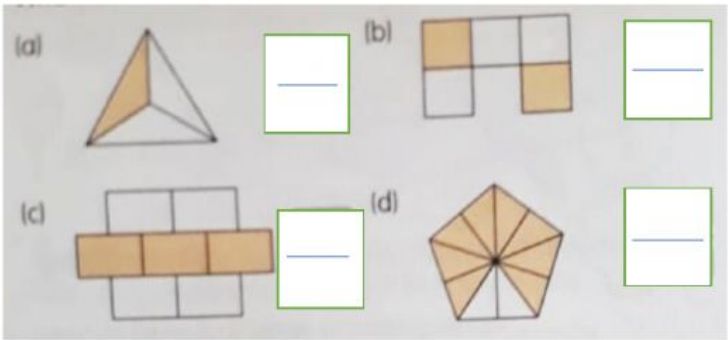

What fraction of each figure in **not** colored?

LIVEWORKSHEETS