Comparing Capacity – Is it MORE or LESS?

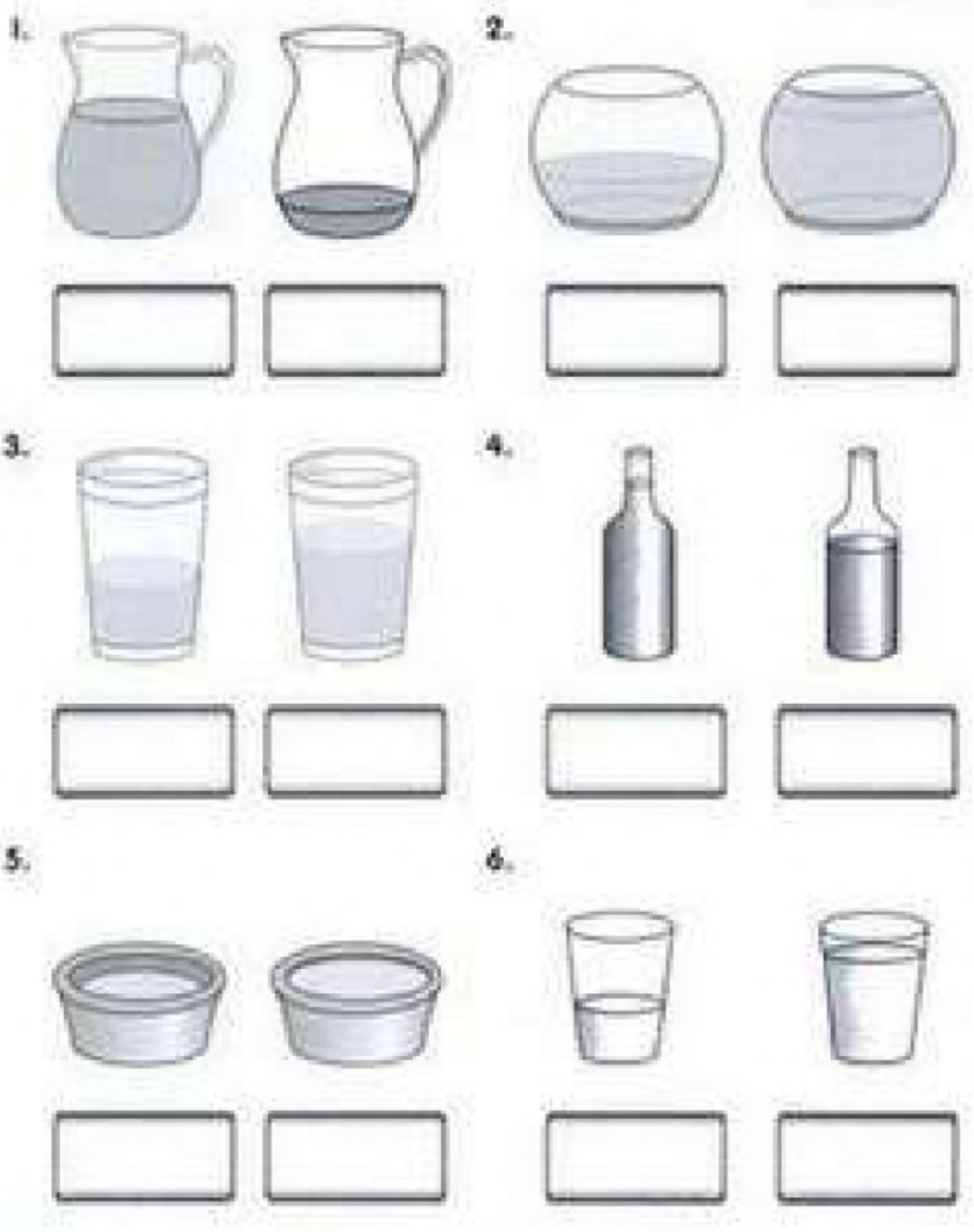

Compare the capacity of each object. In the boxes below, write if it holds "**more**" or "**less**" for each pair.

LIVEWORKSHEETS