Rest

Part 5 (1)

Sign	Value	Note
	4	
	2	
	1	

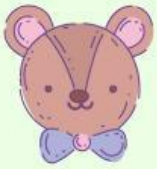

Choose the correct rest that has the same value as the note given!

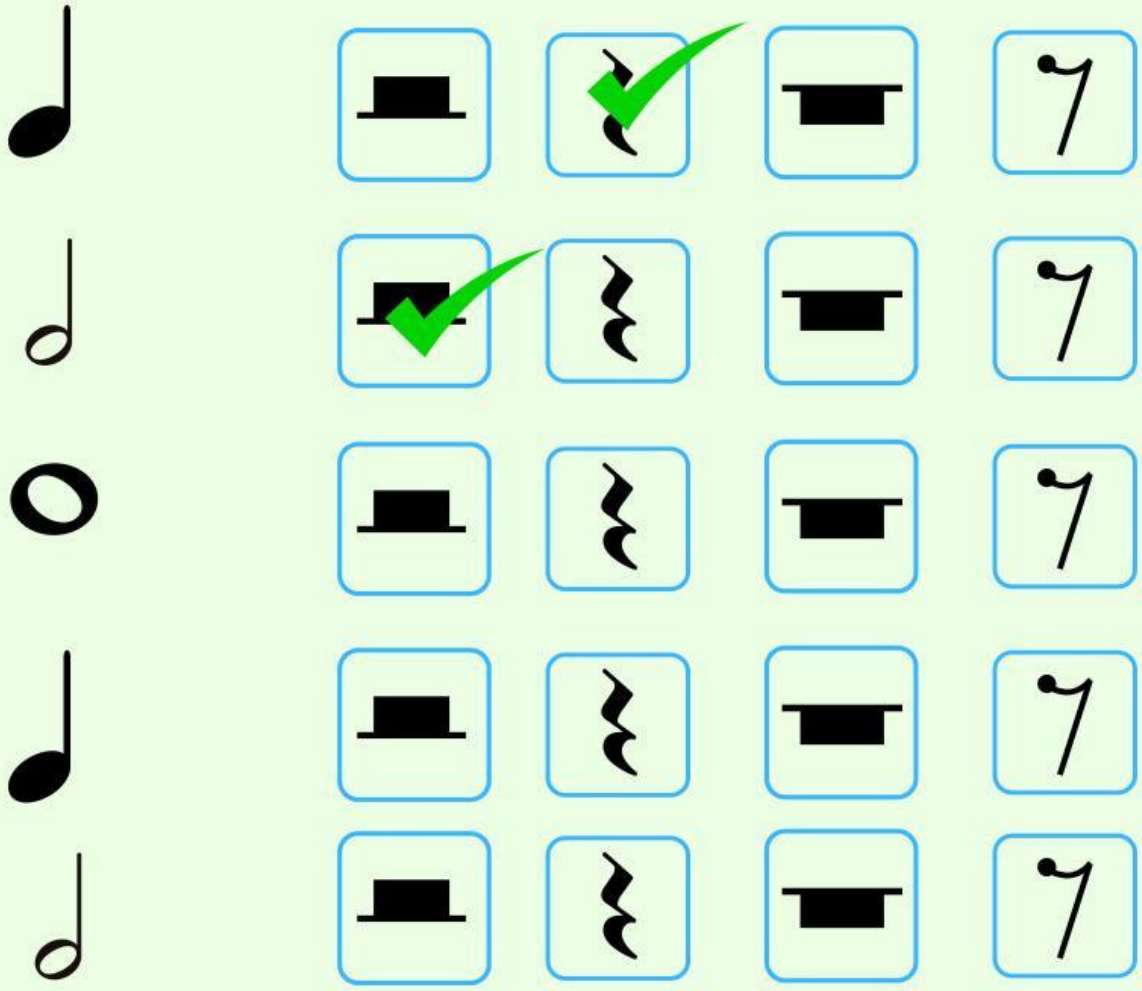

LIVEWORKSHEETS

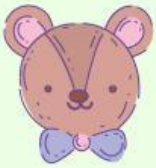

Rest

Part 5 (2)

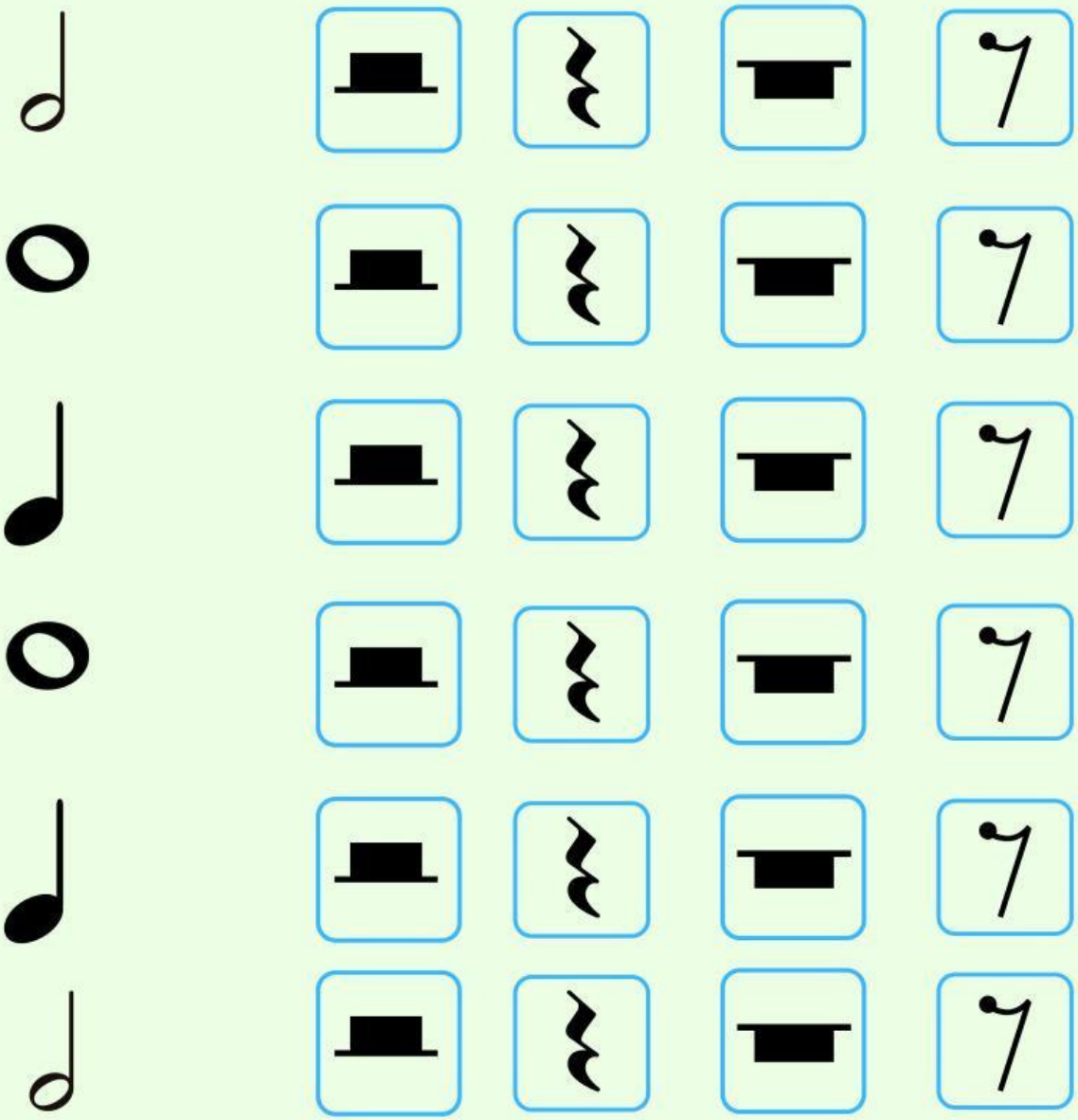

LIVEWORKSHEETS