Name: _____

Arrange the numbers in order from smallest to largest.
Drag to move.

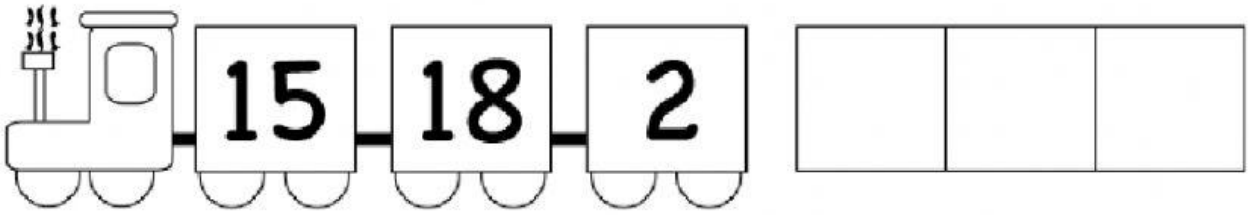

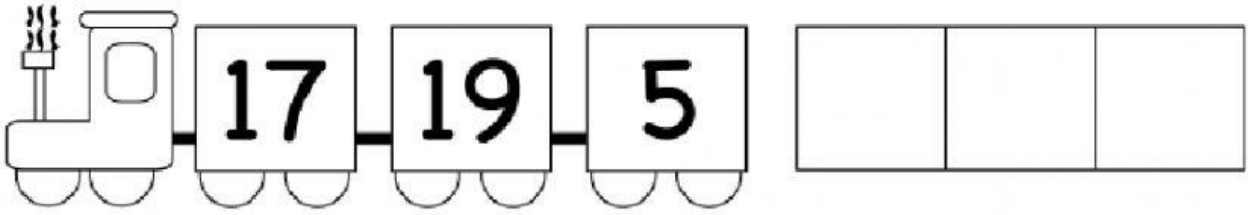

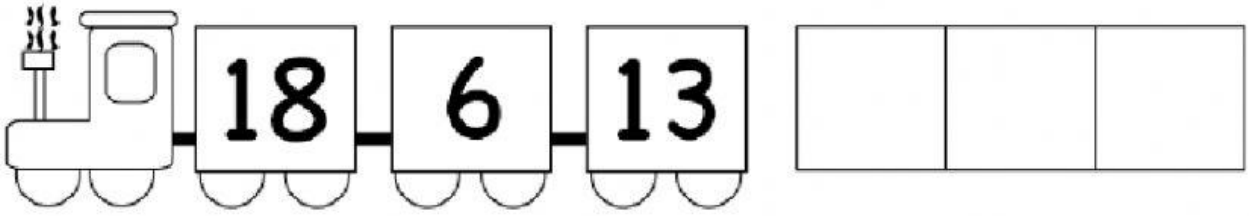

Arrange the numbers in order from largest to smallest.

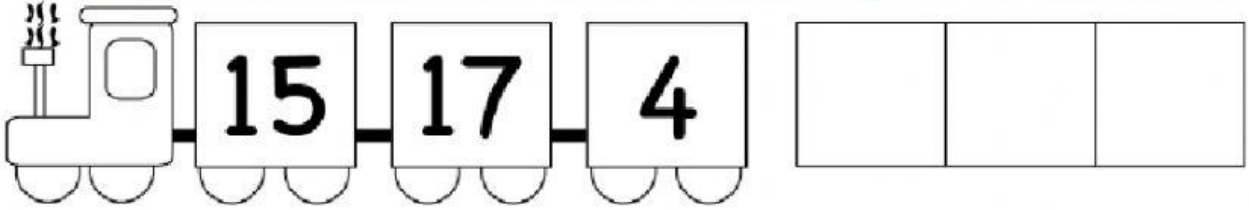

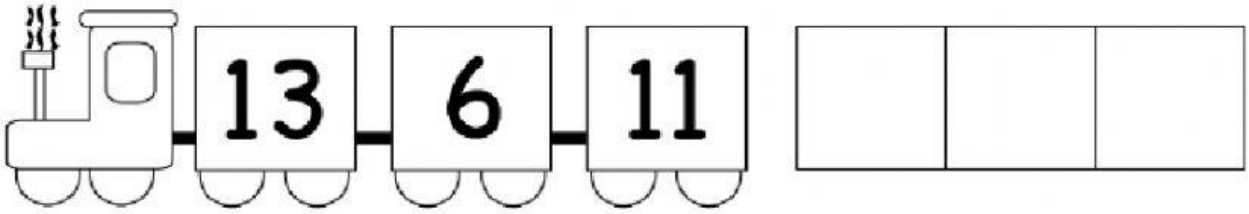

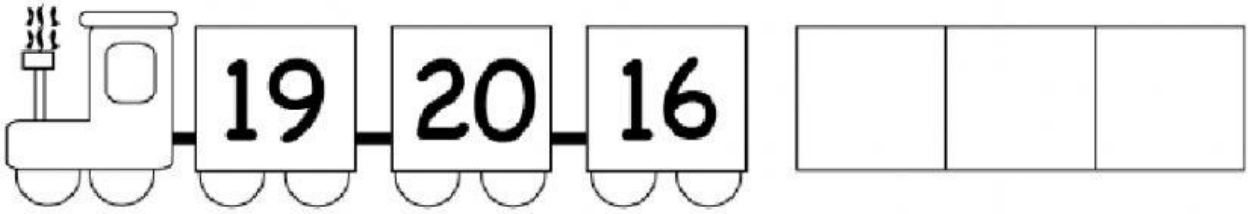

LIVEWORKSHEETS

Arrange the numbers in order from largest to smallest.
Drag to move.

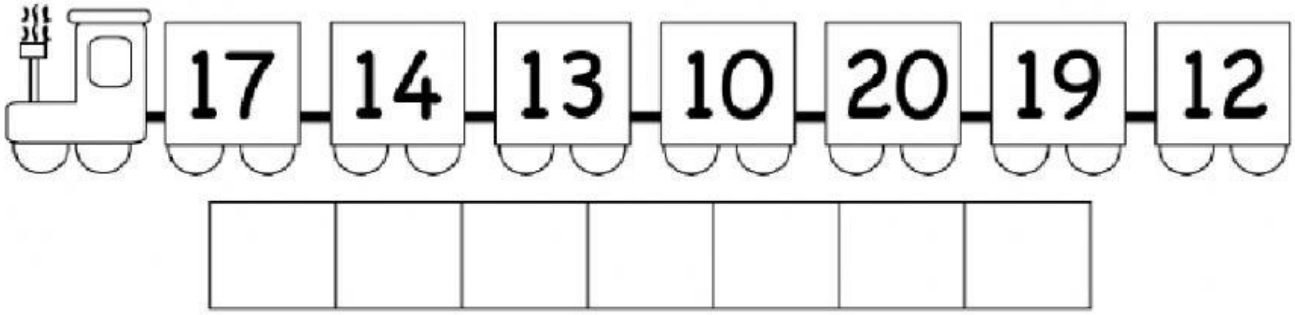

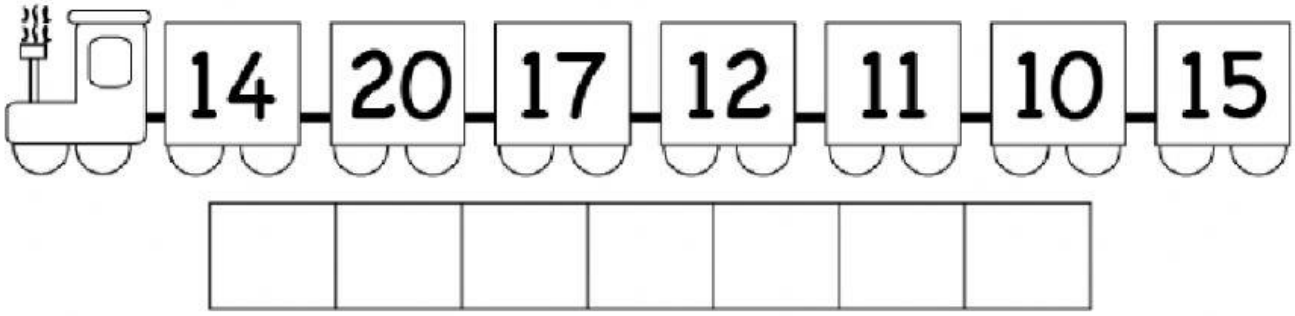

Arrange the numbers in order from smallest to largest.

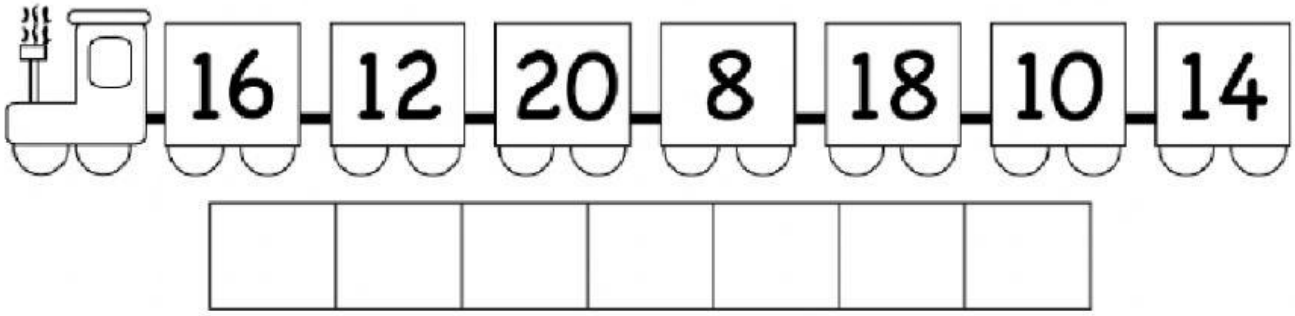

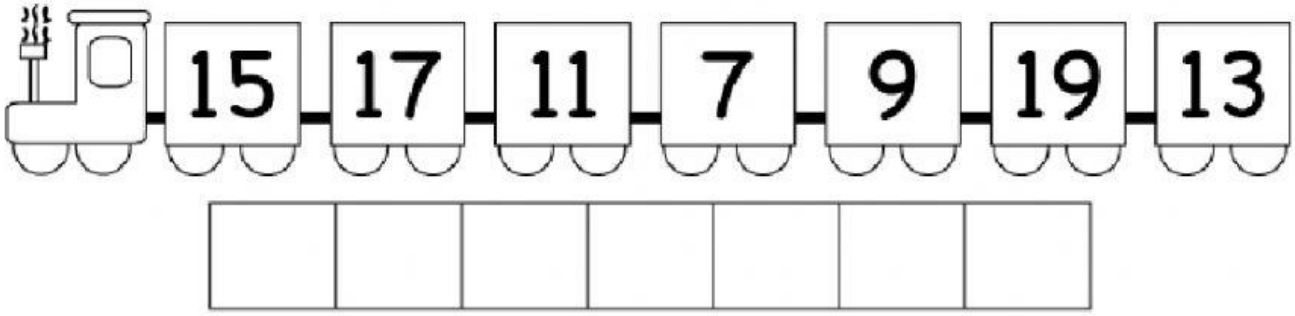

LIVEWORKSHEETS