Pictographs:

Use the pictograph to answer the questions.

Fruit	Number of Children who chose it
Pear	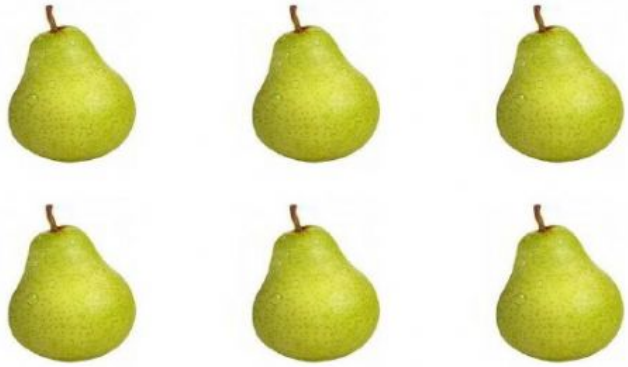
Watermelon	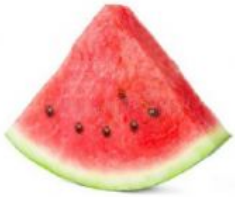
Orange	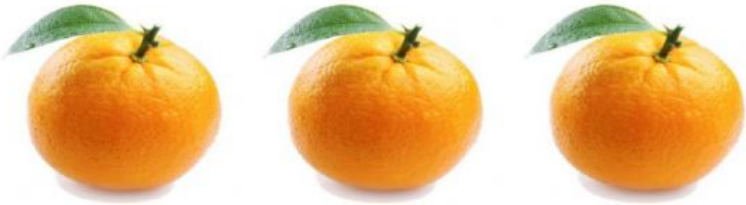
Apple	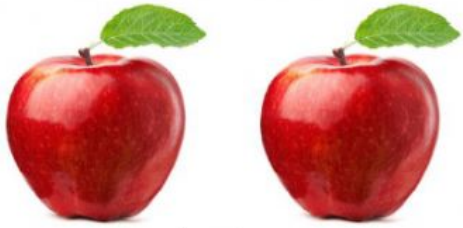
Banana	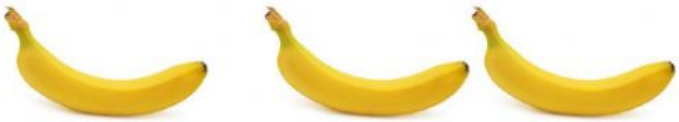

LIVEWORKSHEETS

How many children choose watermelon and banana? _____.

How many children choose pear and apple? _____.

How many children choose orange and pear? _____.

How many children choose watermelon , orange and apple? _____.

How many less pear are there than banana? _____.

Which two fruits are there in equal numbers? _____.

Which fruit is least in quantity? _____.

LIVEWORKSHEETS