LEARNING CENTER
"CREATIVE KIDS"
MATH CLASS

Contar
Count

Completar
Complete

Count and complete the triple entry table accordingly.

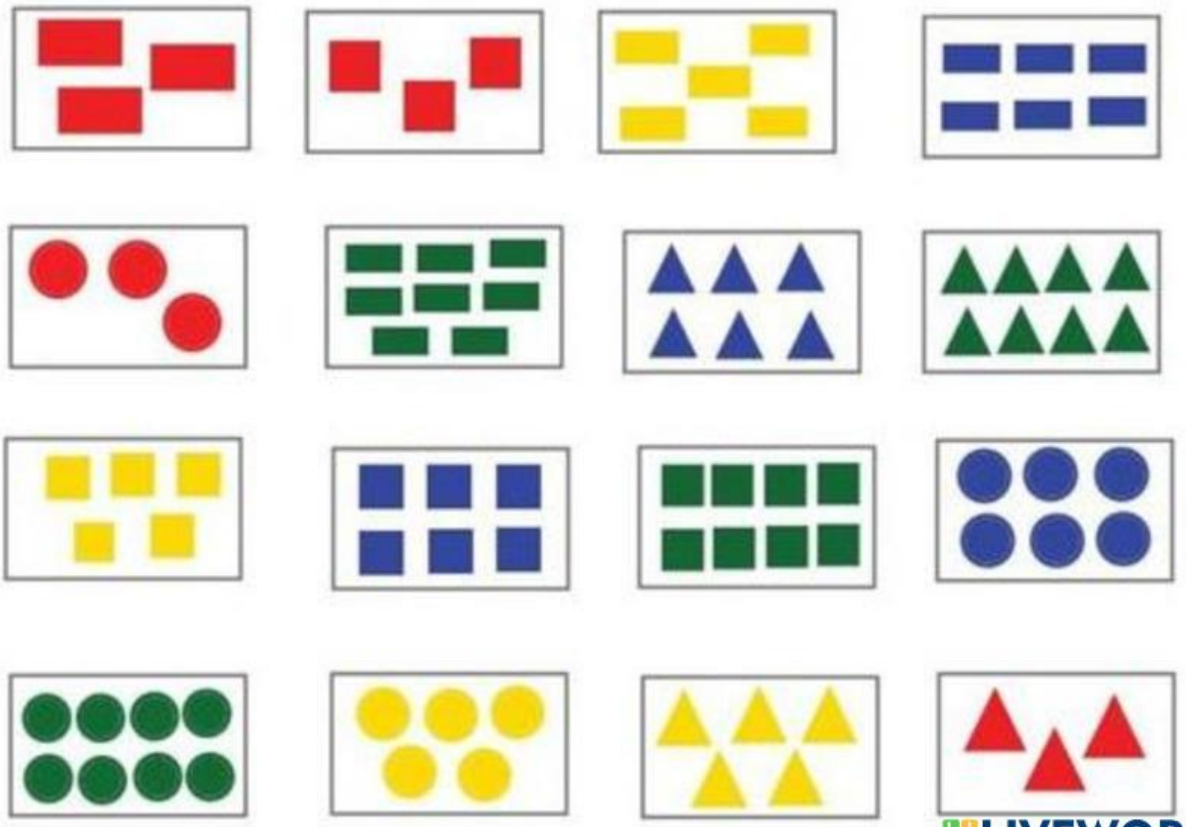

	3	5	6	8

LIVEWORKSHEETS