Solving Math Problems

Easy Problem Page 2

3 Complete the table.

10 less	Number	10 more
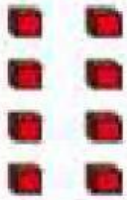	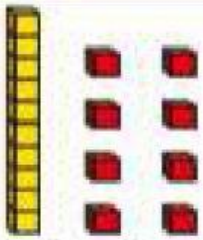	
	eighteen	

4 Mo makes this number.

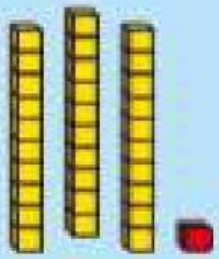

Annie makes this number.

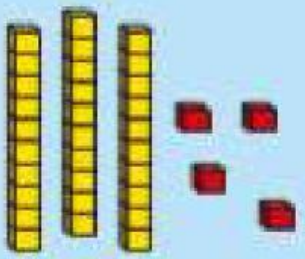

What is the total of their numbers?

LIVEWORKSHEETS