Multiplication Using Arrays

Write two multiplication sentences for each array.
The first one has been done for you.

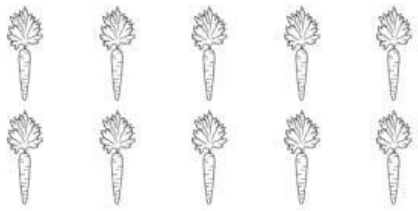	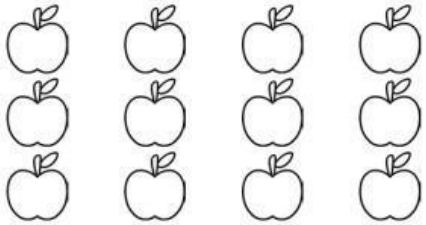	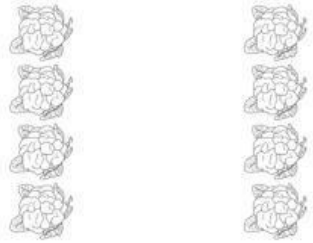
2 x 5 = 10 5 x 2 = 10		
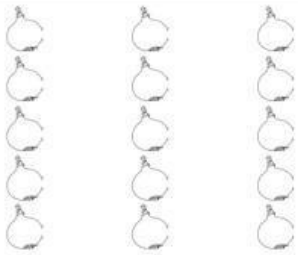	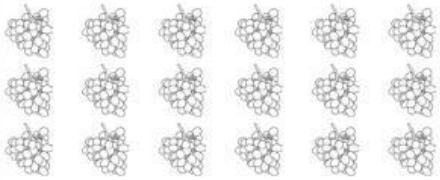	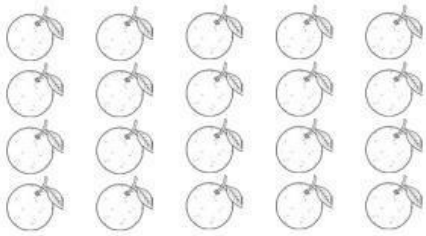
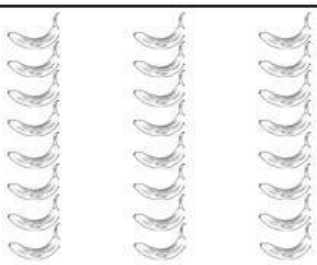	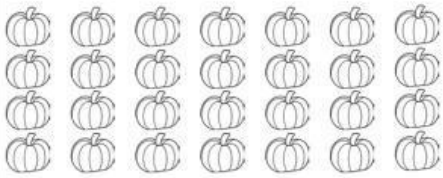	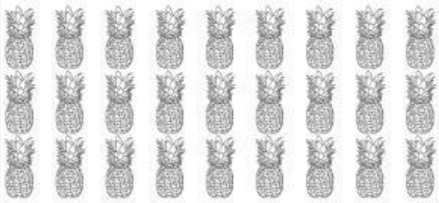

Can you think of a different calculation and draw your own array?

twinkl

visit twinkl.com.au

twinkl Quality Standard Approved

LIVEWORKSHEETS