1ST GRADE – MATHS
MULTIPLICATION READINESS

INTERACTIVE WORKSHEET 03

I. Write the repeated addition for each of the following problems and find the total number of flowers.

1. 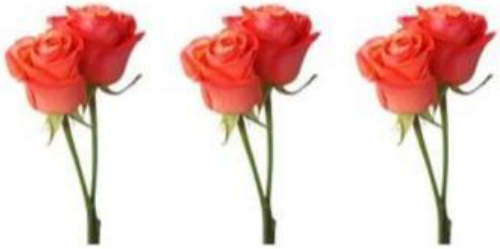

☐ + ☐ + ☐ = ☐.

2. 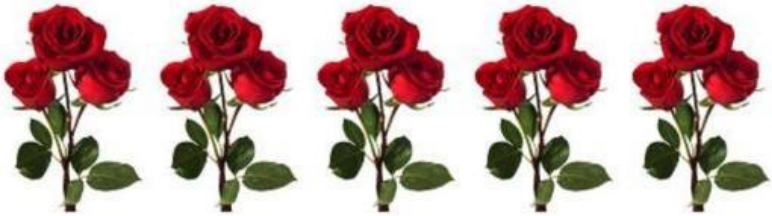

☐ + ☐ + ☐ + ☐ + ☐ = ☐

3. 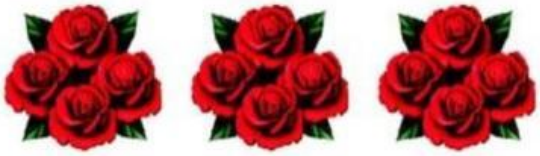

☐ + ☐ + ☐ = ☐.

4. 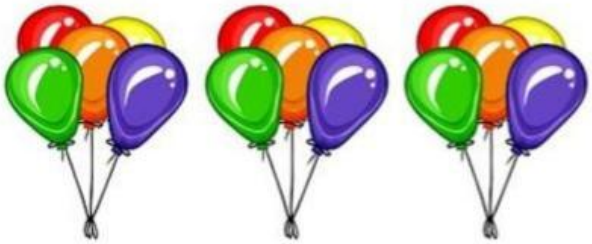

☐ + ☐ + ☐ = ☐

GALAXY ESCHOOL
LIVEWORKSHEETS