# What is the Area?

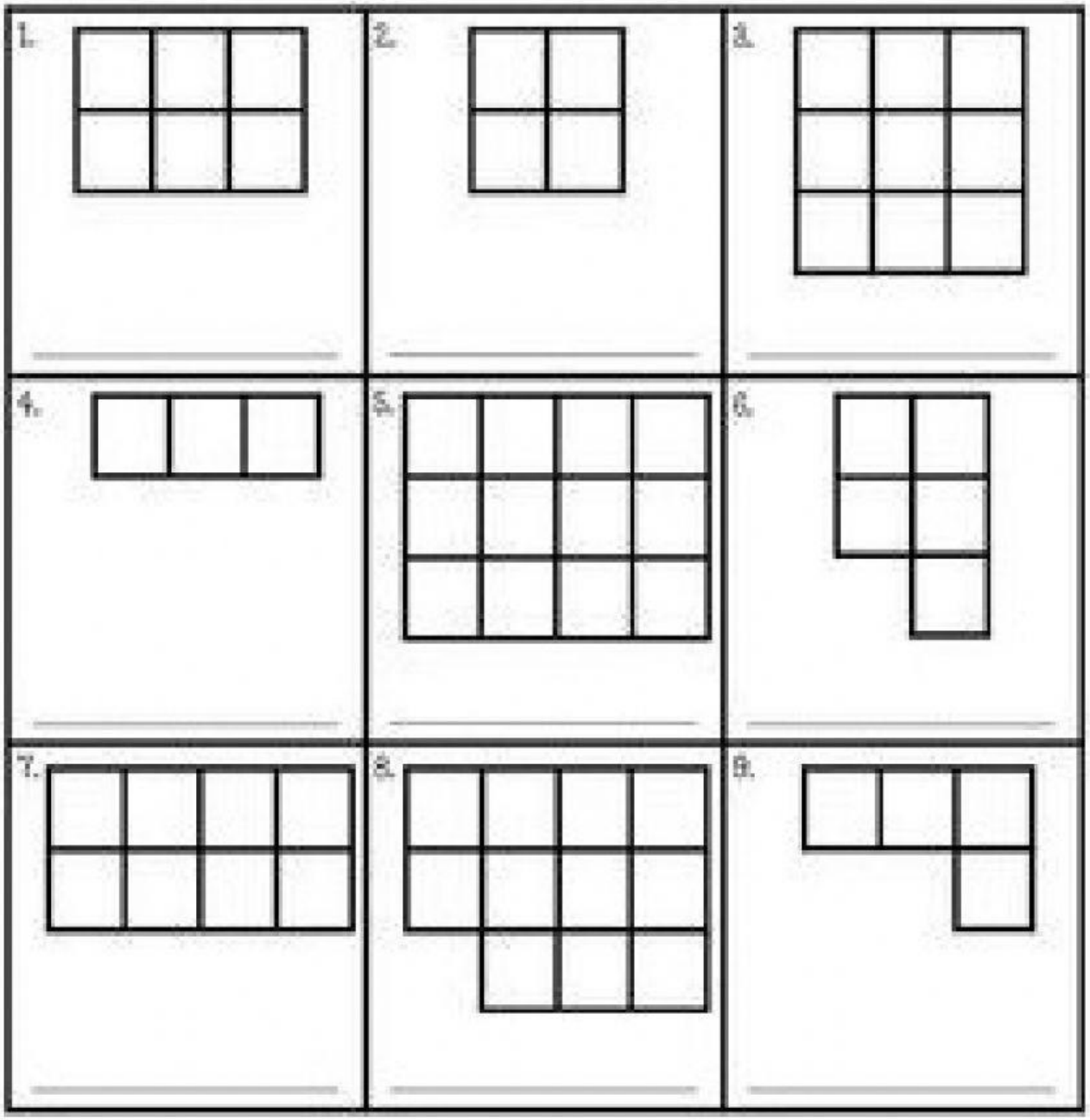

**Count the squares in each shape below and write down how many squares cover the area.**

*Example: 4 squares*

LIVEWORKSHEETS