Cluster 5 Task 3

Part 1

a)

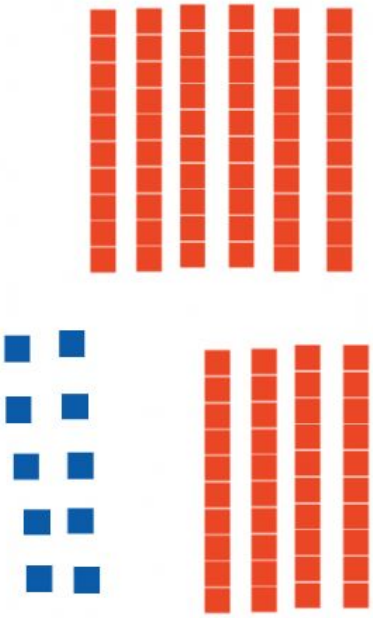

Say the number 52

Represent the number

52

b)

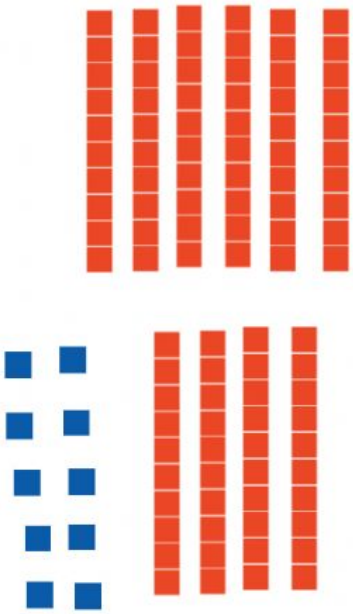

Say the number 65

Represent the number

65

LIVEWORKSHEETS

Part 2

a)

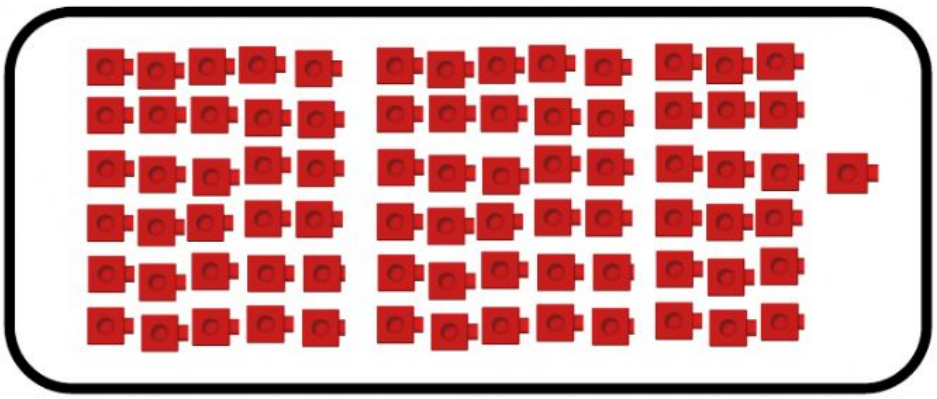

How many cubes are there?

Write the number: _____

Say the number: _____

b)

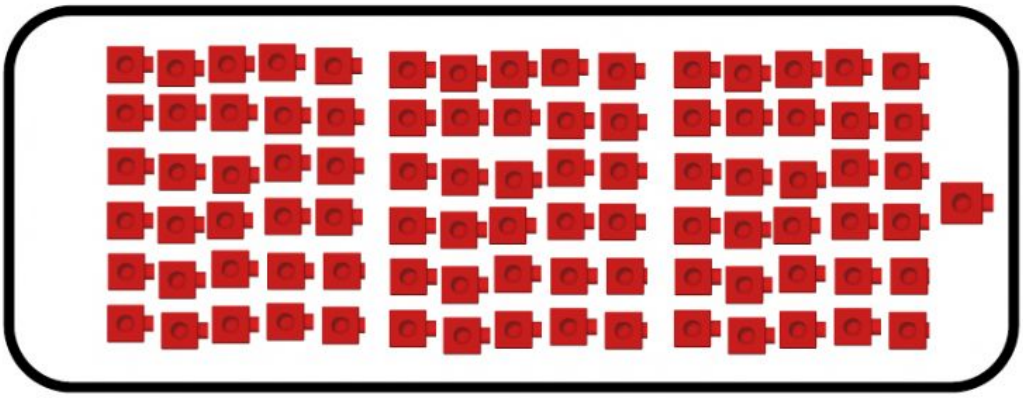

How many cubes are there?

Write the number: _____

Say the number: _____

LIVEWORKSHEETS