Name:_____ Date:_____

Erosion Virtual Lab

1. What type of erosion is occurring?_____

2. Draw what you see before erosion.

3. What did the waves do to the land? _____

_____

4. What part of the land eroded first, what land form can this create? _____

_____

5. Draw what you see after erosion.

LIVEWORKSHEETS

6. What type of erosion is occurring?_____

7. Draw what you see before erosion.

8. What pieces of land were eroded by the wind most? _____

_____

9. What part of the land did not erode easily? _____

_____

10. Draw what you see after erosion.

LIVEWORKSHEETS

11. What type of erosion is occurring?_____

12. Draw what you see before erosion.

13. Where is the sand deposited after the river erodes it? _____

_____

14. Did the river stay the same shape? _____

_____

15. Draw what you see after erosion.

LIVEWORKSHEETS

21.. What type of erosion is occurring?_____

22. Draw what you see before erosion.

23. What did the spray bottle represent? _____

_____

24. How does the mountain look after the rain? _____

_____

25. Draw what you see after erosion.

LIVEWORKSHEETS

26. What type of erosion is occurring?_____

27. Draw what you see before erosion.

28. What do the toothpicks represent? _____

_____

29. How did the trees change what happened when it rained on the mountain? _____

_____

30. Draw what you see after erosion.

LIVEWORKSHEETS