GEOMETRY

WATCH THE VIDEOS:

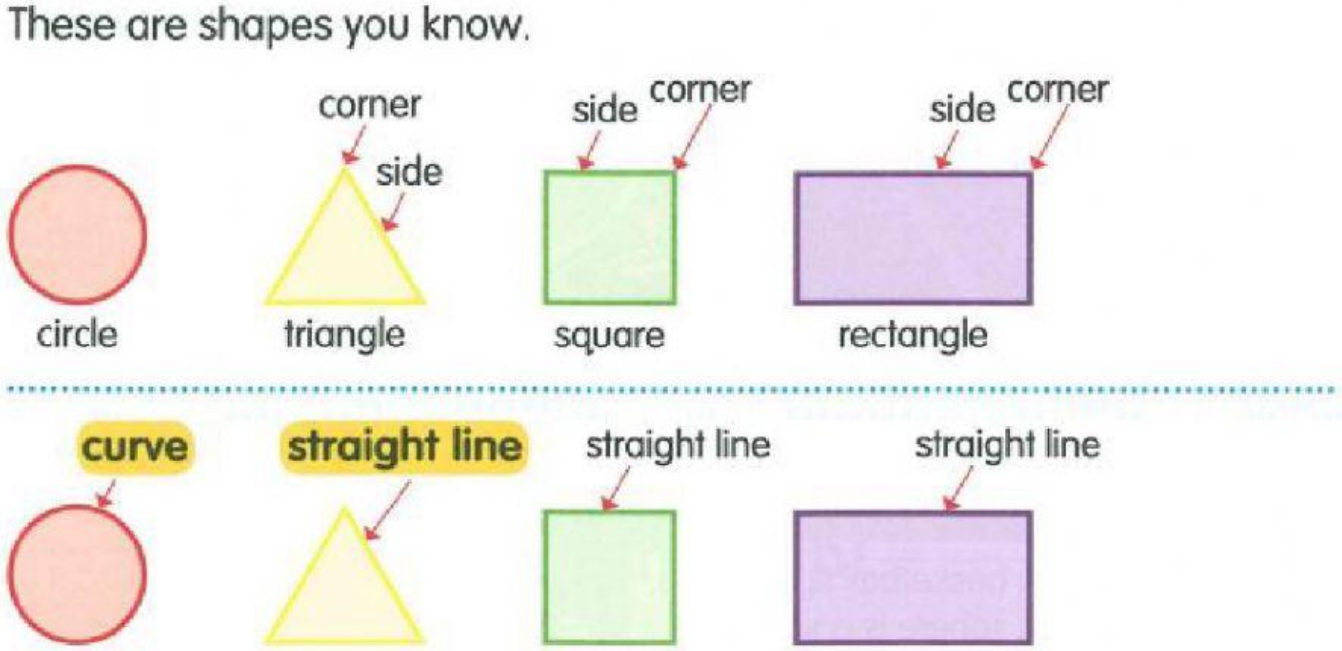

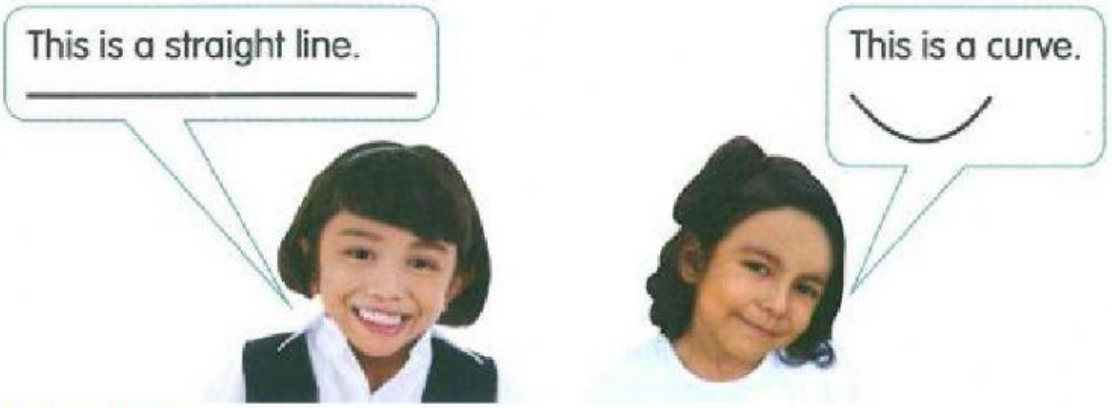

LIVEWORKSHEETS

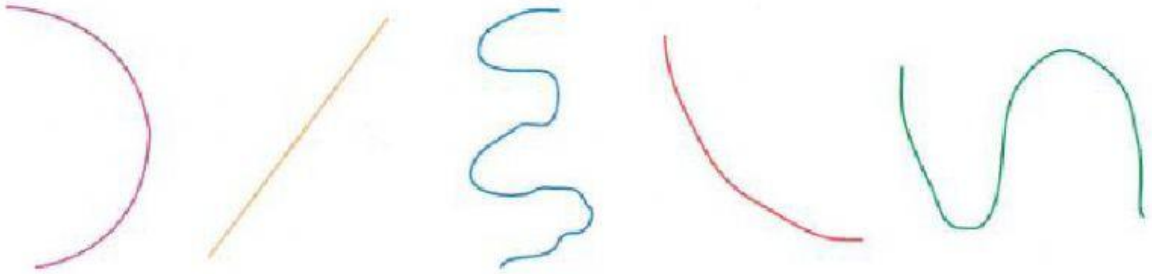

Which of the following lines are STRAIGHT lines?

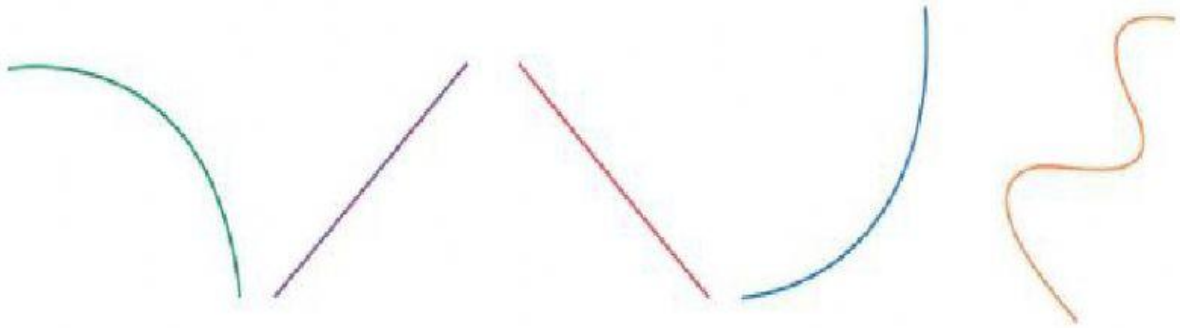

Which of the following lines are CURVE lines?

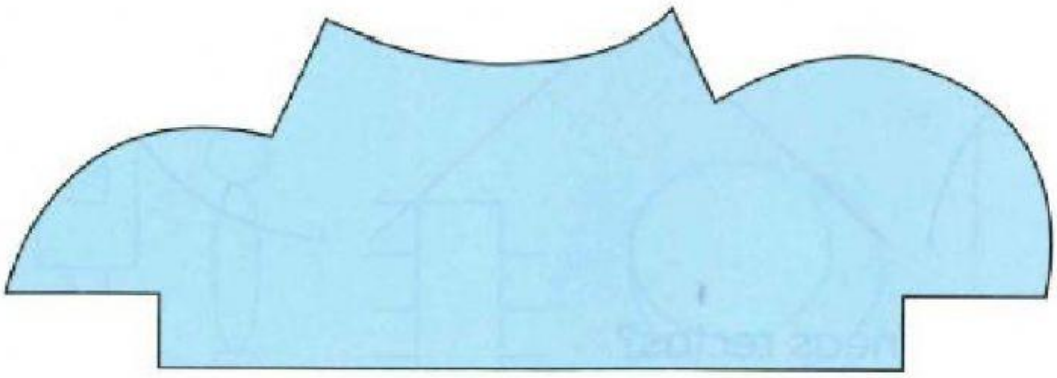

How many straight and curve lines are there in the figure?

There are _____ STRAIGHT lines.

There are _____ CURVE lines.

LIVEWORKSHEETS