Data collection: Write the correct number.

Student Survey - Fruits Eaten

Fruit	Number of Students
mangoes	
apples	
bananas	
oranges	

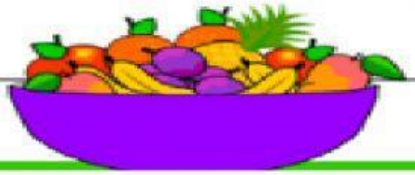

1. How many mangoes 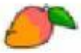 were eaten? _____
2. How many apples 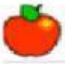 were eaten? _____
3. How many bananas 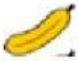 were eaten? _____
4. How many oranges 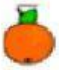 were eaten. _____
5. Which fruit was eaten more?

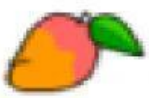 or 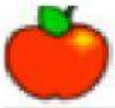

LIVEWORKSHEETS