Write a fraction to represent the whole.
The first one has been done for you as an example.

What fraction would you use to represent the whole for:

1.	$\frac{1}{2}$	$\frac{2}{2}$
2.	$\frac{1}{3}$	_____
3.	$\frac{1}{4}$	_____
4.	$\frac{1}{5}$	_____
5.	$\frac{1}{6}$	_____
6.	$\frac{1}{7}$	_____
7.	$\frac{1}{8}$	_____
8.	$\frac{1}{10}$	_____

LIVEWORKSHEETS