Place and Compare

Place each number in its correct position on the number line. Then answer each question.

1.

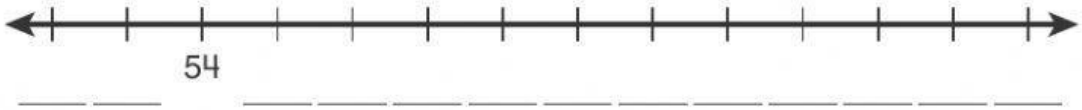

59 63 56 60 52

Which numbers are less than 59? _____

2.

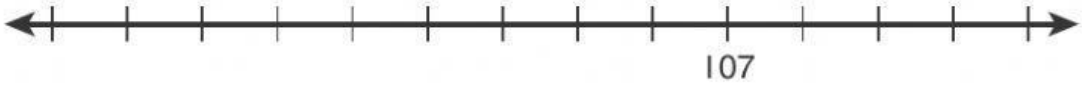

109 103 98 105 100

Which numbers are greater than 100? _____

3.

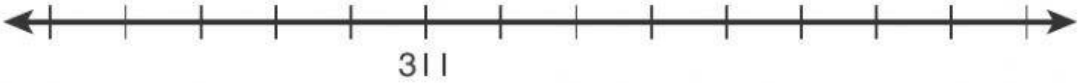

306 313 317 309 315

Which number is equal to 300 + 10 + 5? _____

4.

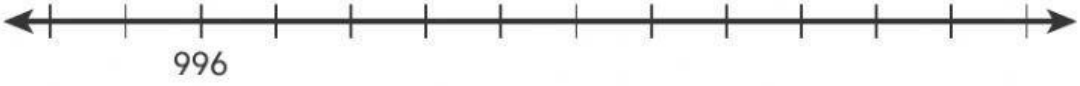

998 1,005 1,000 994 1,002

Which number is less than 1,000 and greater than 994? _____