Worksheet 4

Rounding Numbers

1 Match each number to its value rounded to the nearest ten.

(a) 81 • • 340 • • 883

(b) 196 • • 200 • • 336

(c) 344 • • 80 • • 524

(d) 518 • • 880 • • 202

(e) 875 • • 520 • • 77