Name: _____ Date: _____

Math: Estimation

Remember: estimation is a guess.

Directions: Click the correct answer for the pictures below.

1.

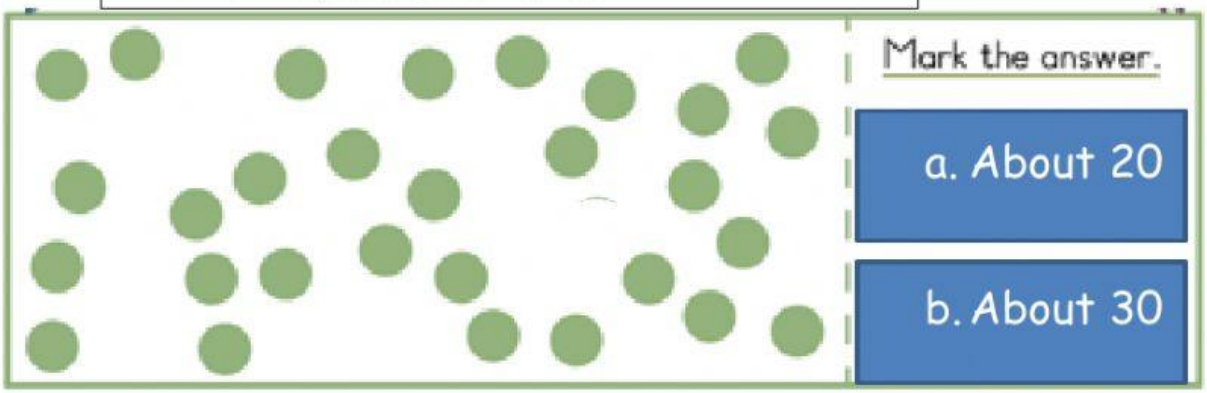

How many dots are there? Estimate.

3.

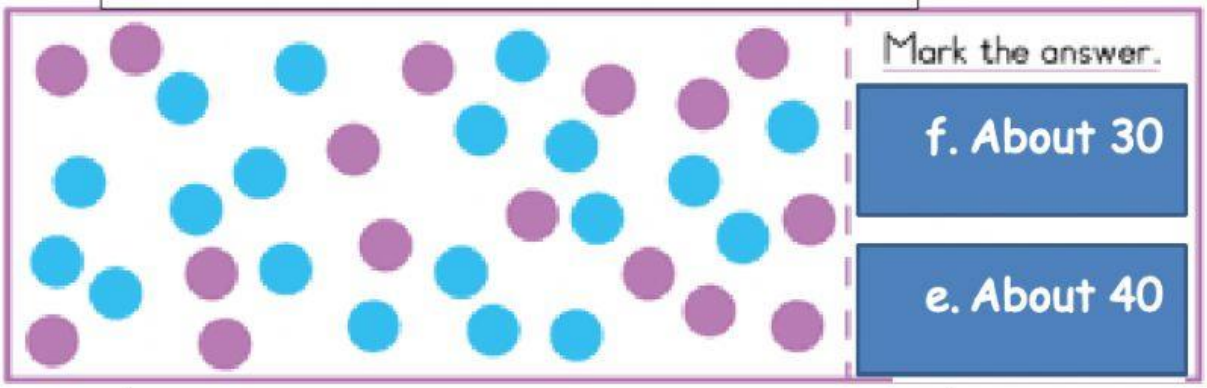

How many dots are there? Estimate.

2.

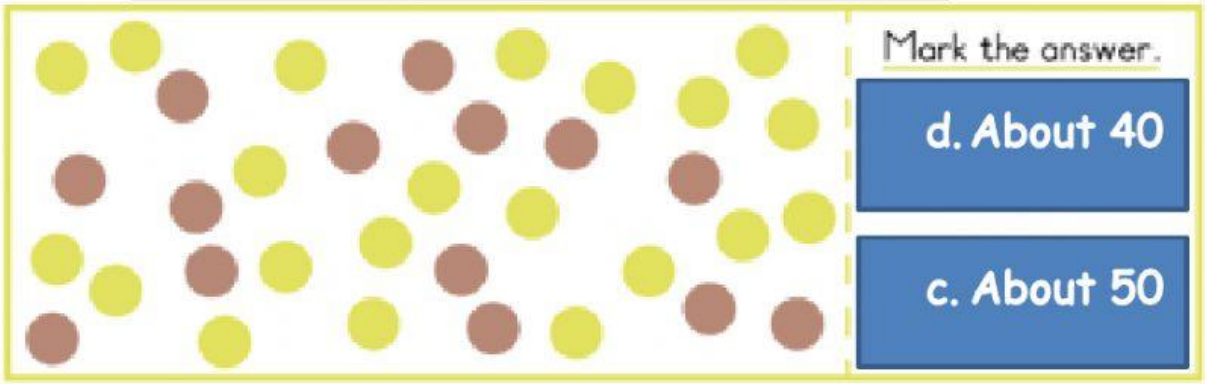

How many dots are there? Estimate.