Data Handling

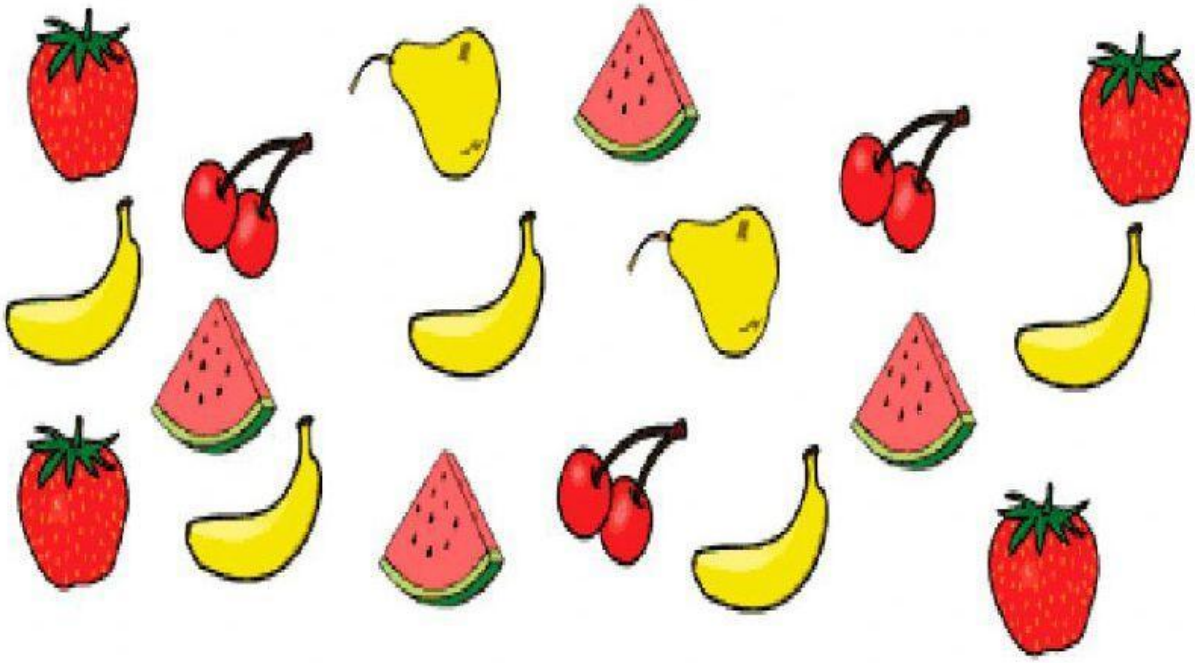

Count the given fruits and find how many of each kind?

1) Complete the data table

strawberry	cherries	banana	pear	watermelon

Choose the name of fruit that is most in number

Choose the name of fruit that is least in number