Name	Date .....

Equal Parts 1.

Tick the seven shapes that have been split into equal parts.

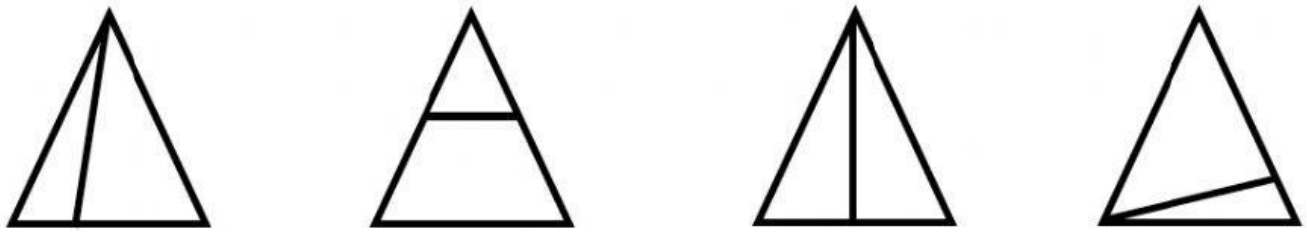

Triangles:

Squares:

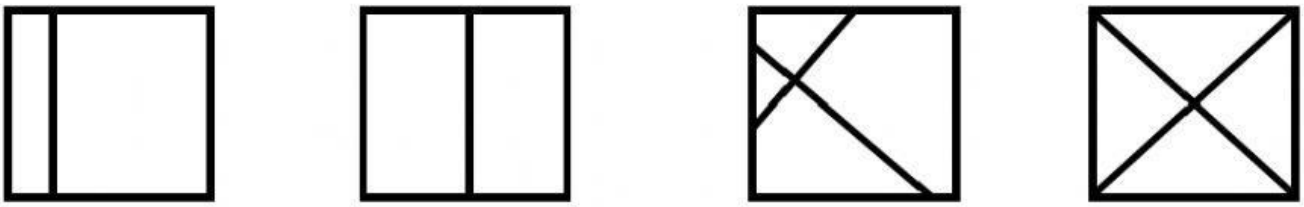

Circles:

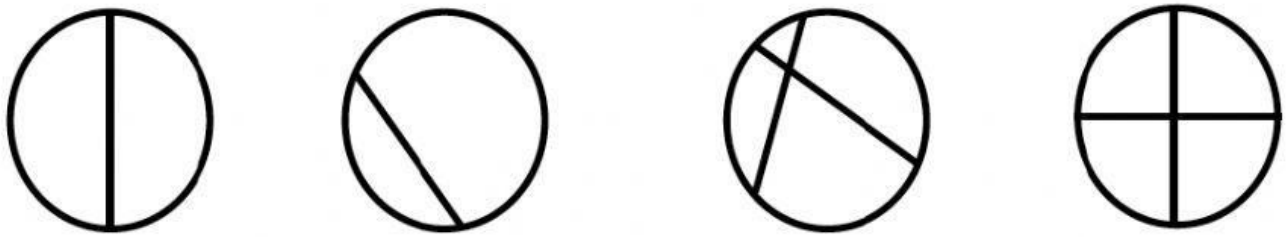

Rectangles:

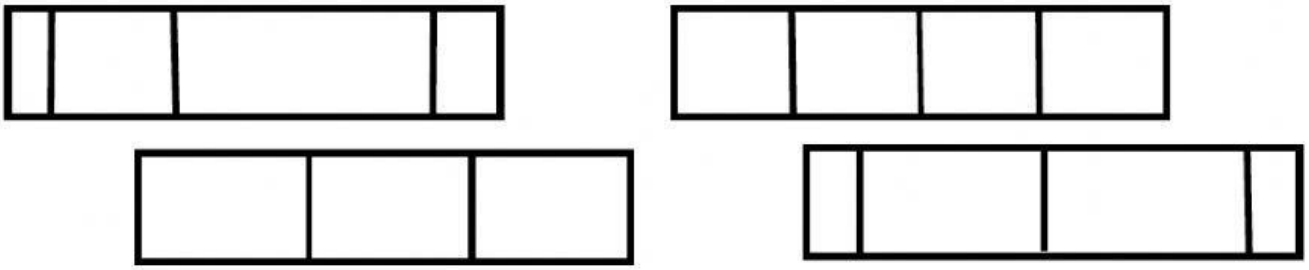