Suspension and Colloid

Support LAL

NAME: **CLASS: 5/**

Observe the following mixtures and choose the correct answers:

Mixture	Settle out/ NOT	Suspension	Colloid
Fog 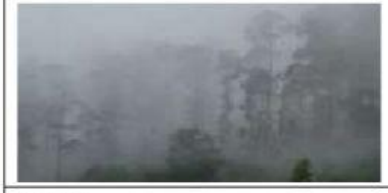			
Milk 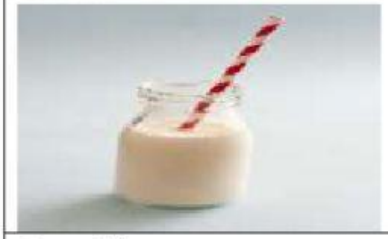			
Sand in water 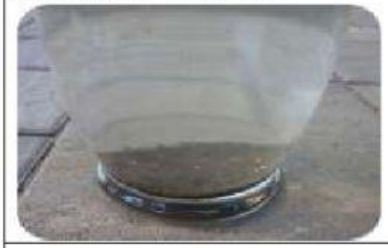			
Mayonnaise 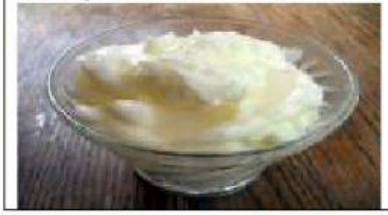			

Mixture	Settle out/ NOT	Suspension	Colloid
Flour water 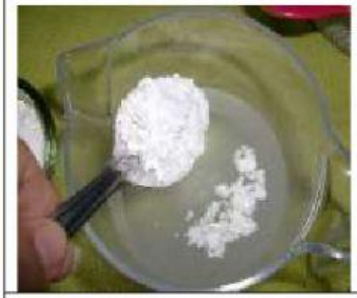			
Butter 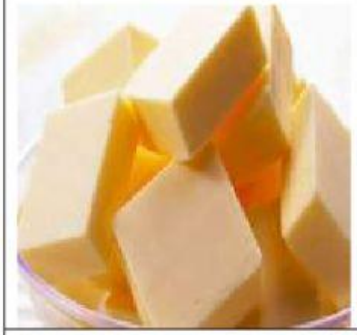			
Chalk in water 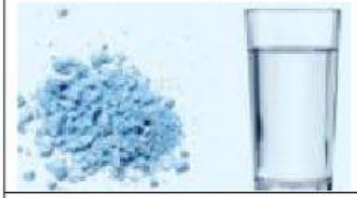			
Paint 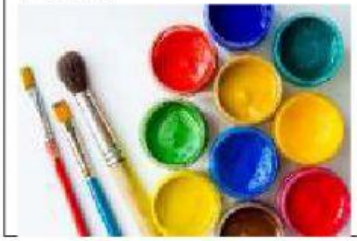			

Mixture	Settle out/ NOT	Suspension	Colloid
Shaving cream 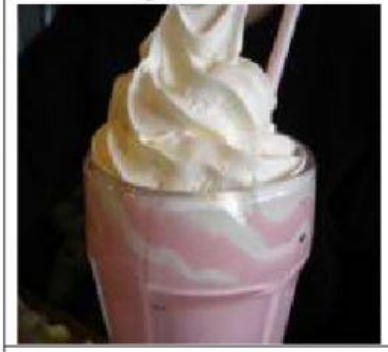			
Peanut butter 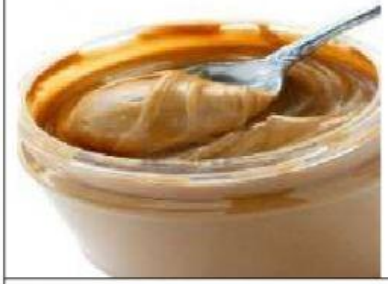			
Cereals 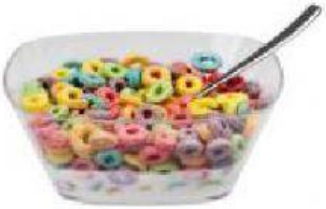			