PRACTICA DE MATEMATICAS

Identifica los elementos de la circunferencia

	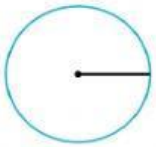
	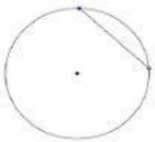
	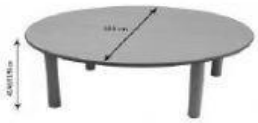
	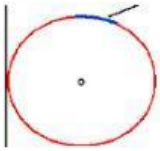
	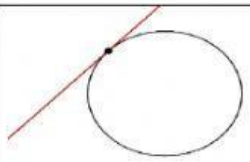
	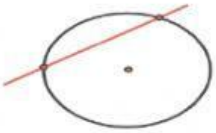
	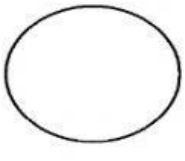