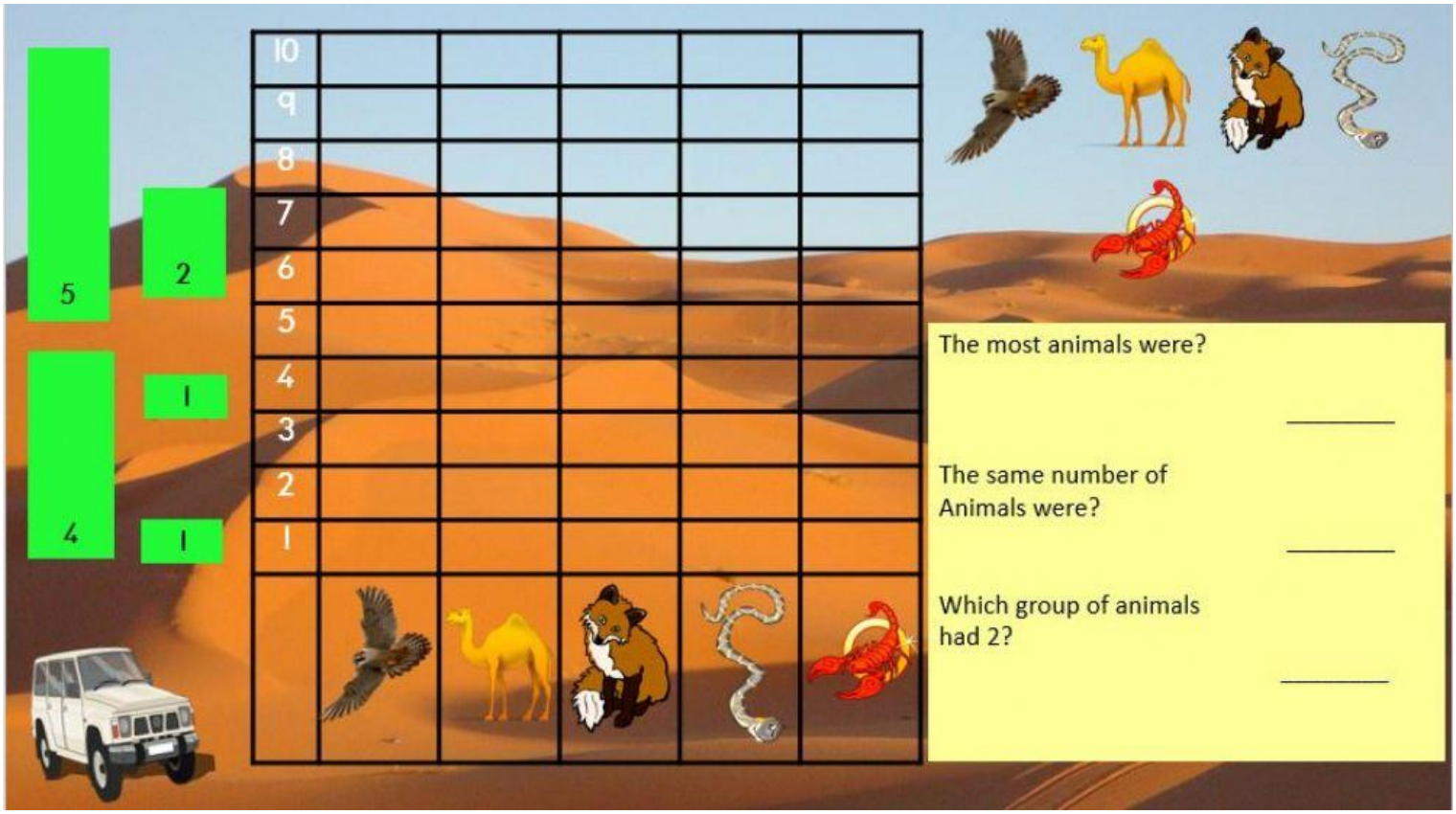
5
2
4
1
1
10
9
8
7
6
5
4
3
2
1
The most animals were?
The same number of Animals were?
Which group of animals had 2?