Year 4 Maths **Term 2 Week 3 Lesson 4**

Click on the live worksheet link to answer the questions.

LO: Tell and write the time to five minutes, including quarter to -the hour.

We will be focusing on to today.

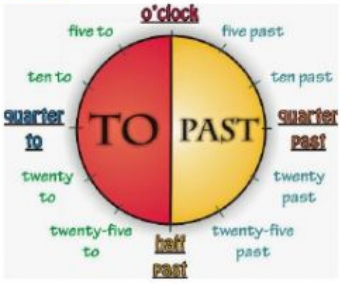

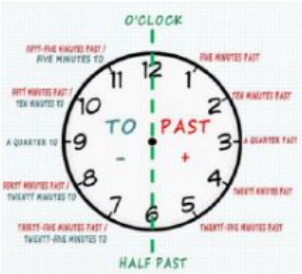

Challenge 1. Match the correct time with each clock.

1. 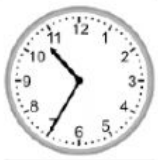		a. Twenty minutes **to** four.
2. 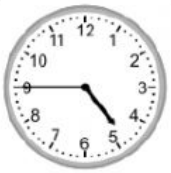		b. Five minutes **to** four.
3. 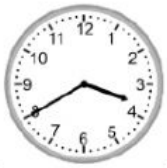		c. Twenty-five minutes **to** eleven.
4 . 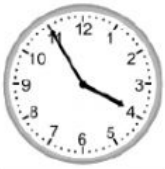		d. Quarter **to** five.

Challenge 2. Write the time in words for each clock. (fucus on the correct word order)

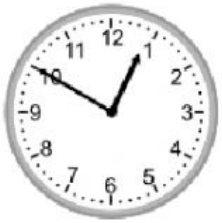

Example.

Ten minutes to one.

1.	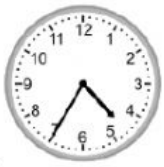	a. _____minutes to _____
2.	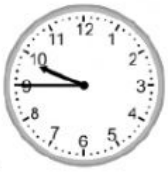	b. _____to _____
3.	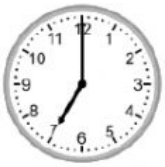	c.
4 .	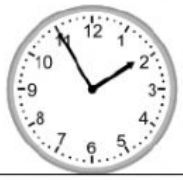	d.